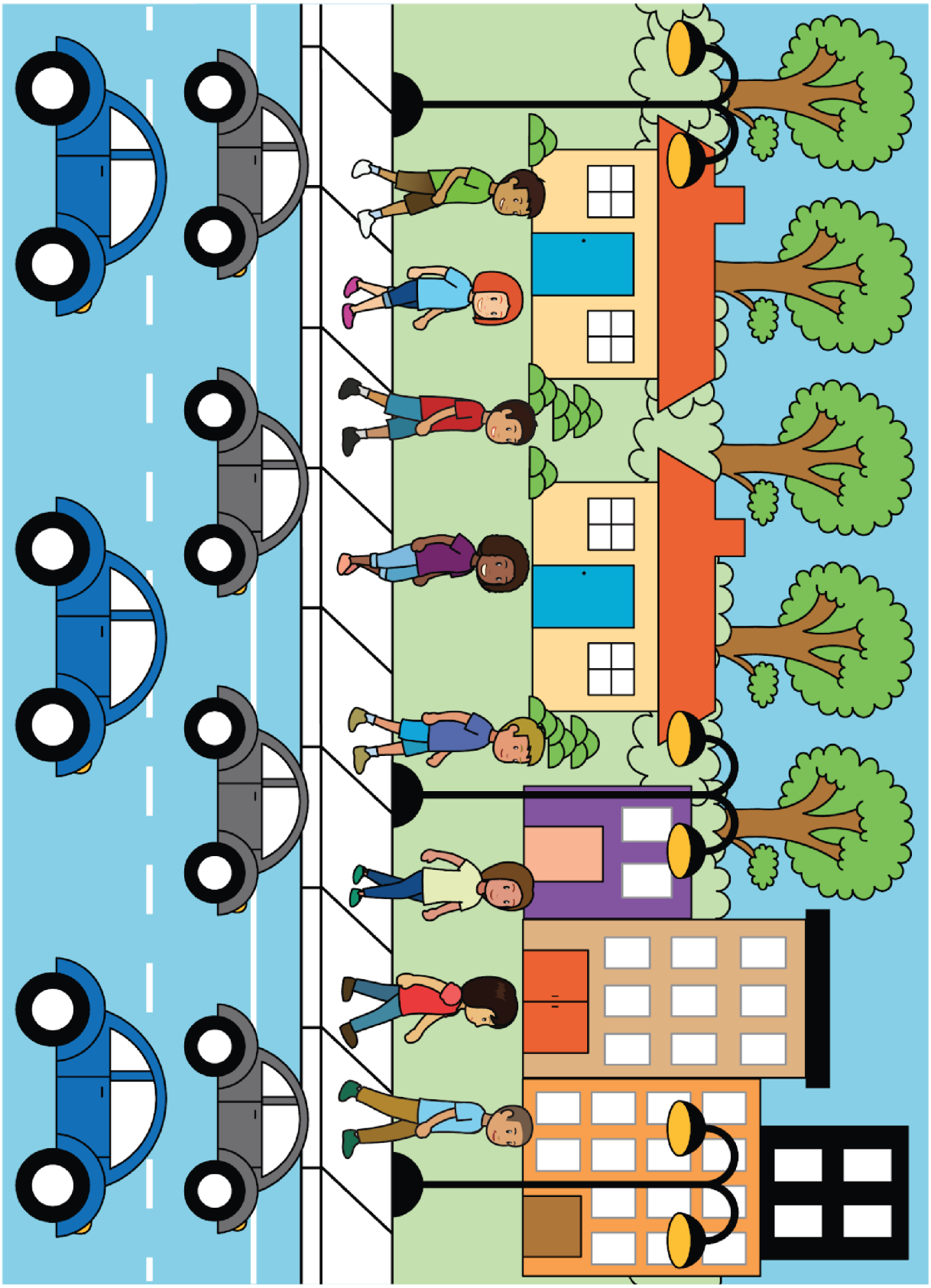

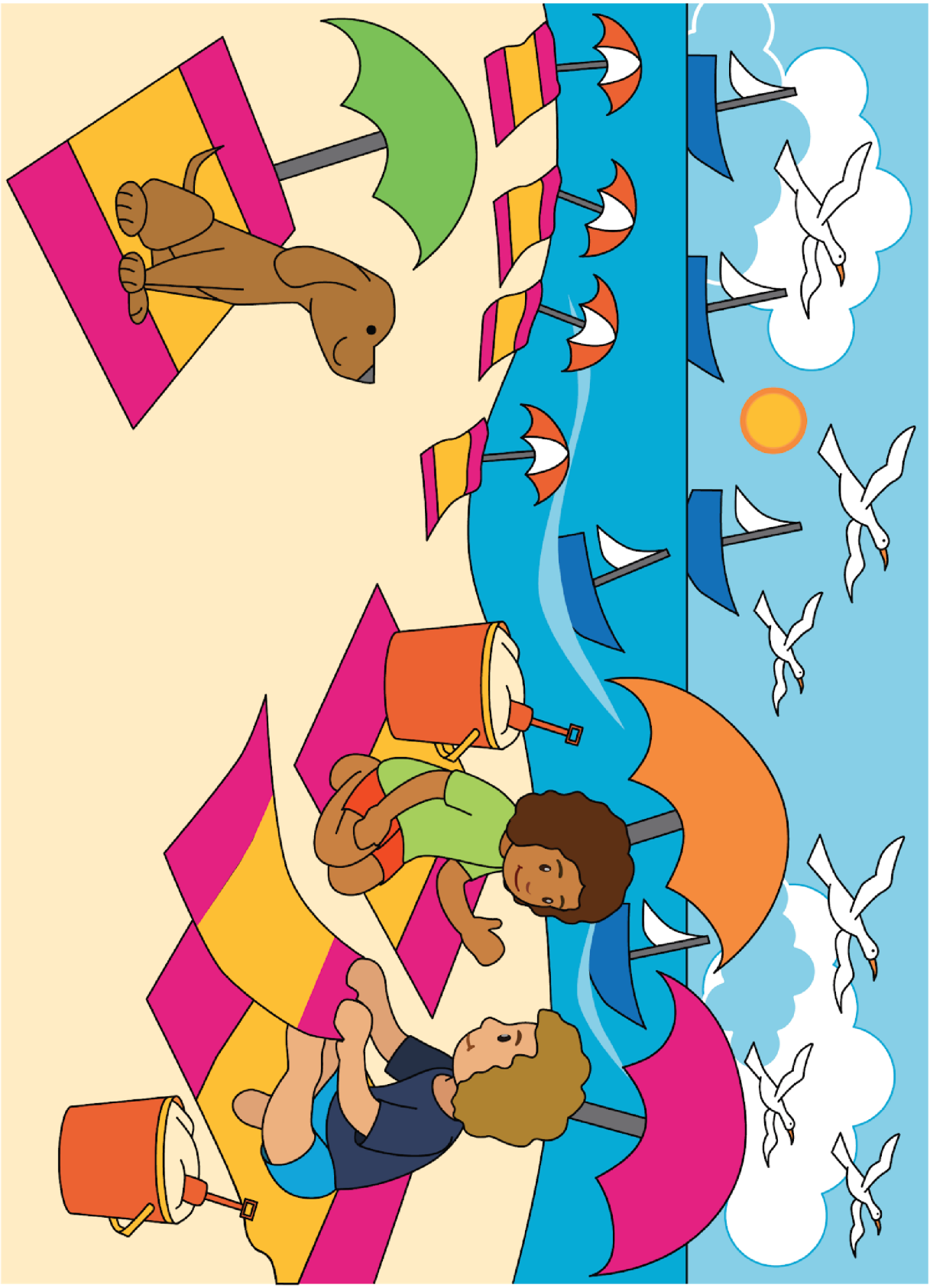

Picture A

CC BY NC 2024 Illustrative Mathematics®

Picture B

CC BY NC 2024 Illustrative Mathematics®

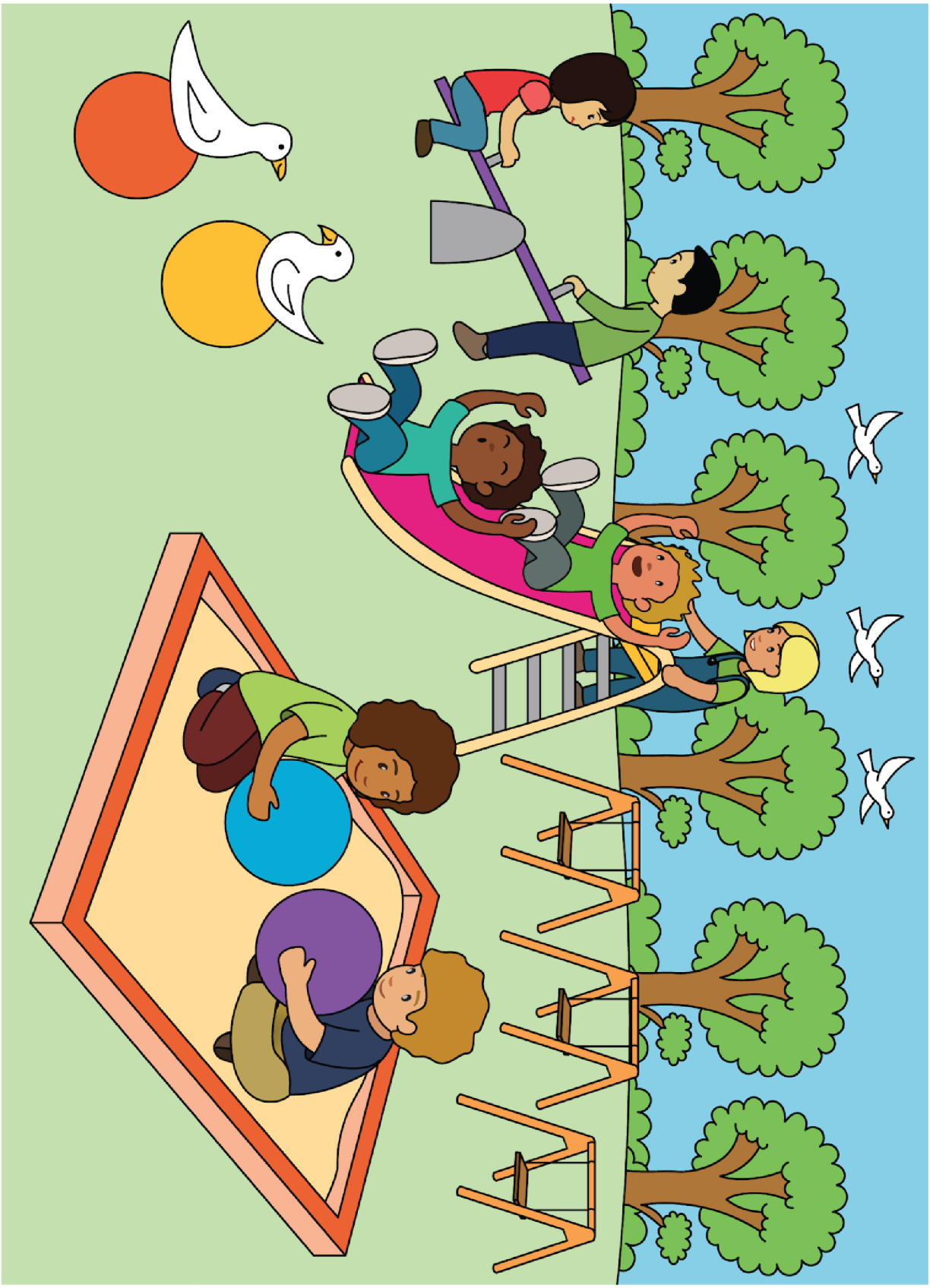

Picture C

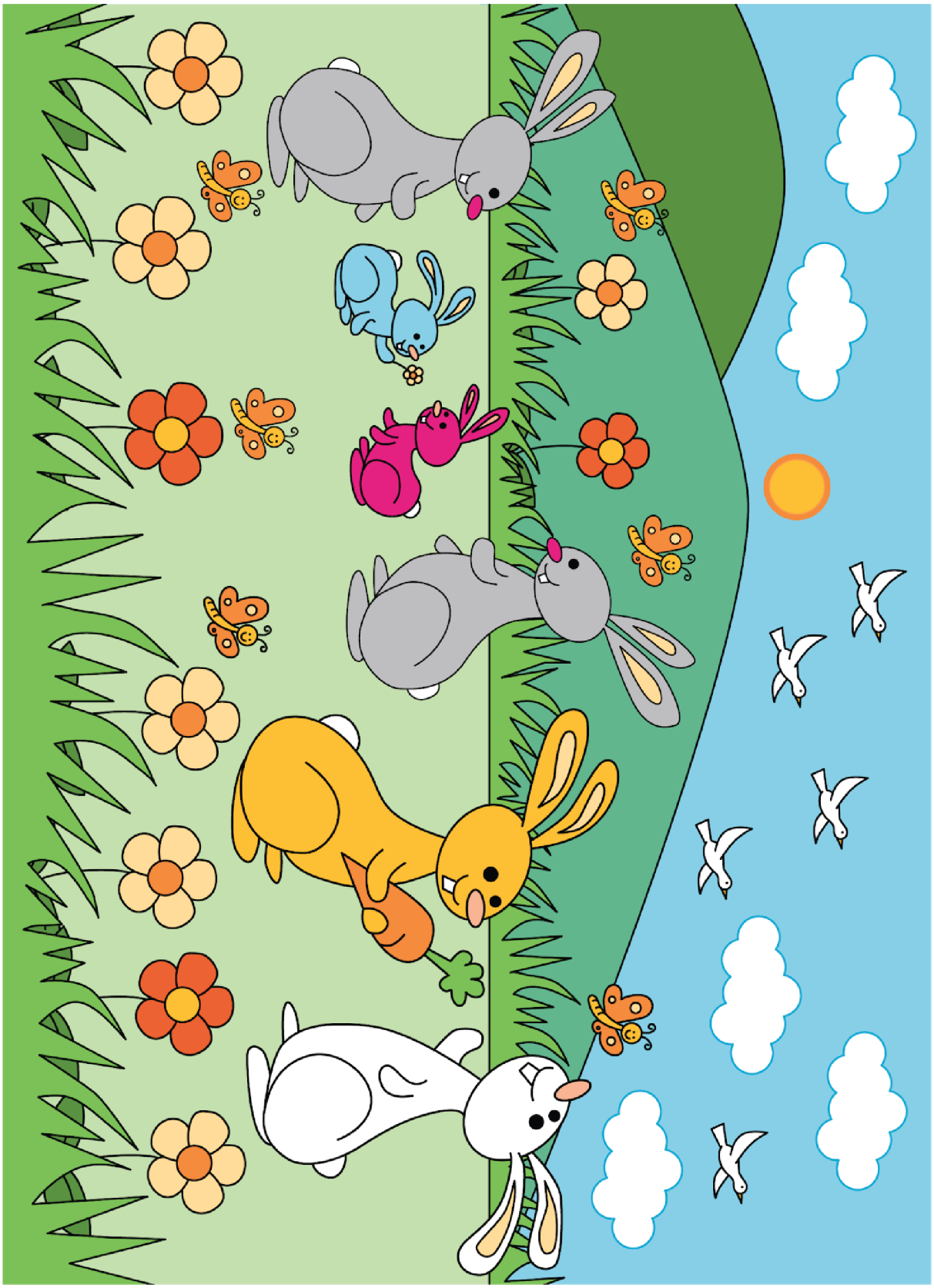

Picture D

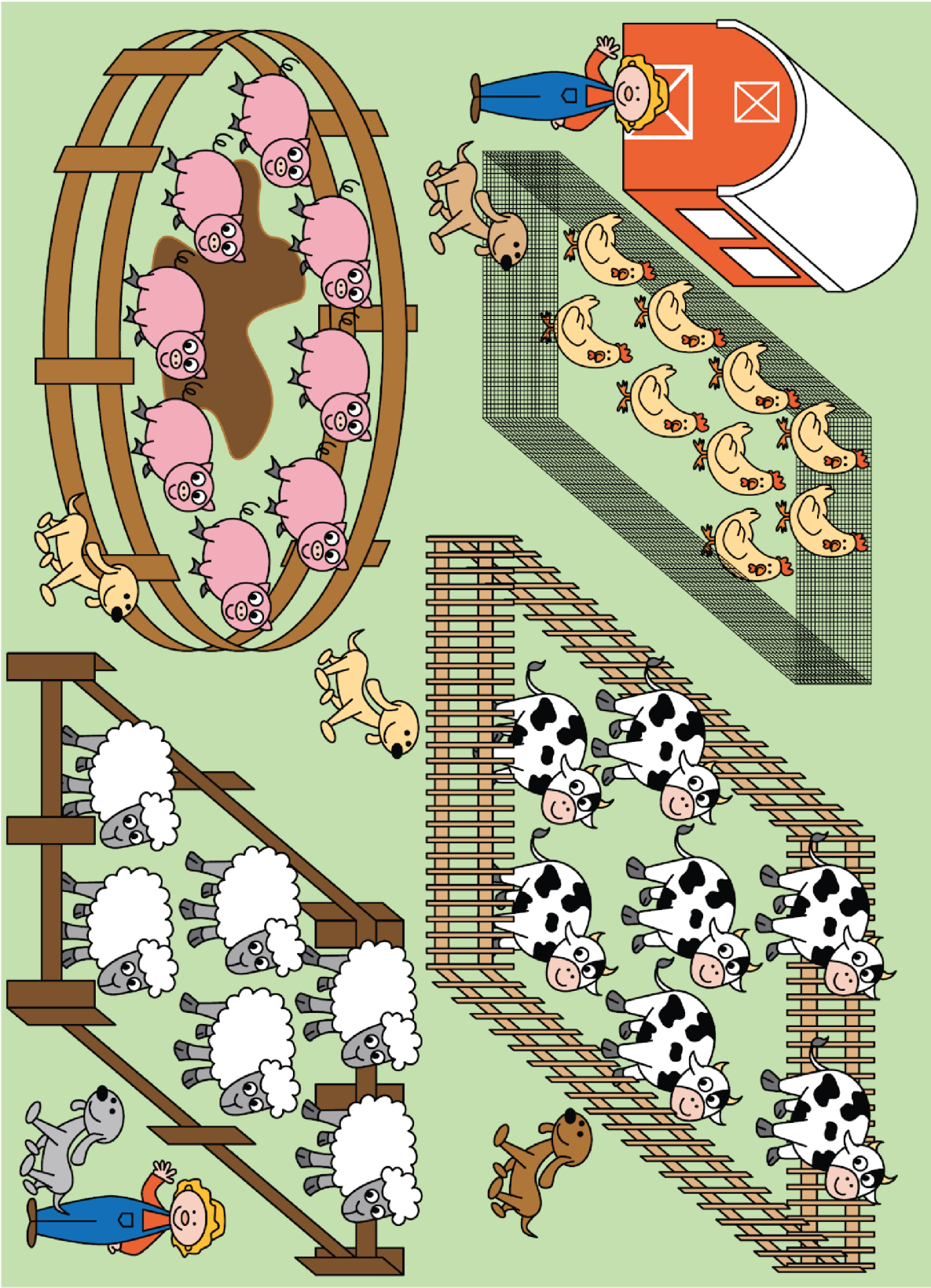

Picture E

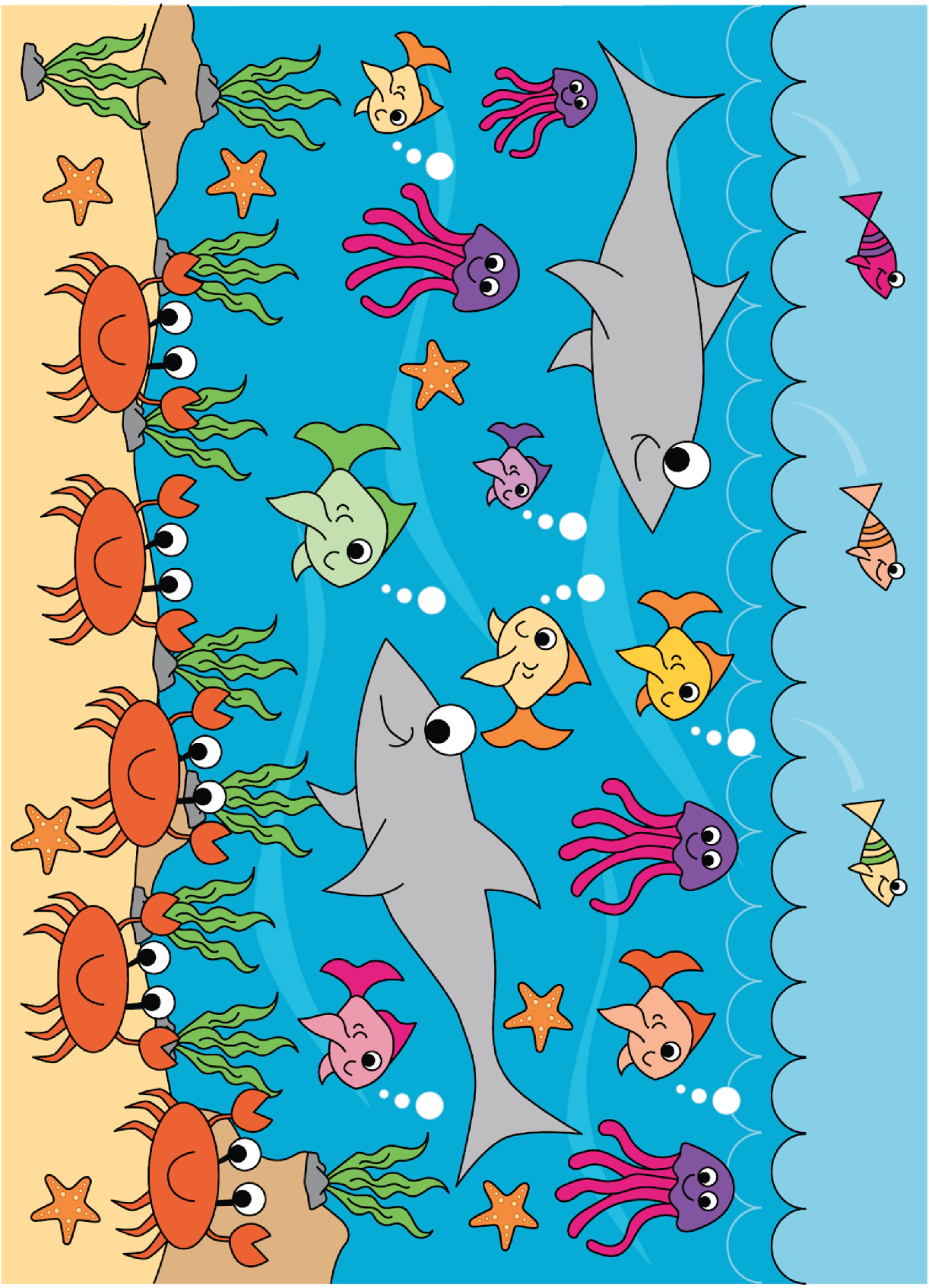

Picture F

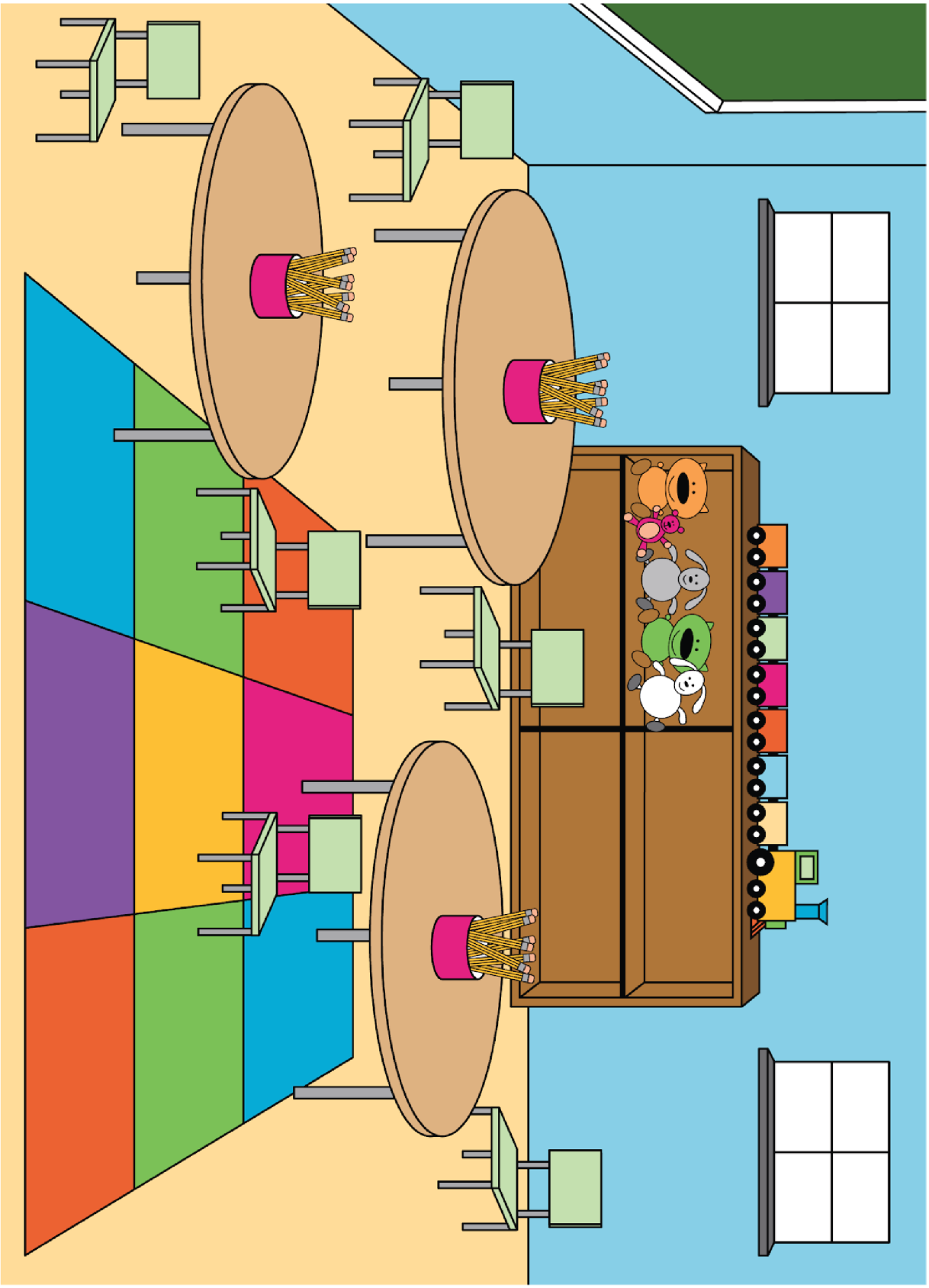

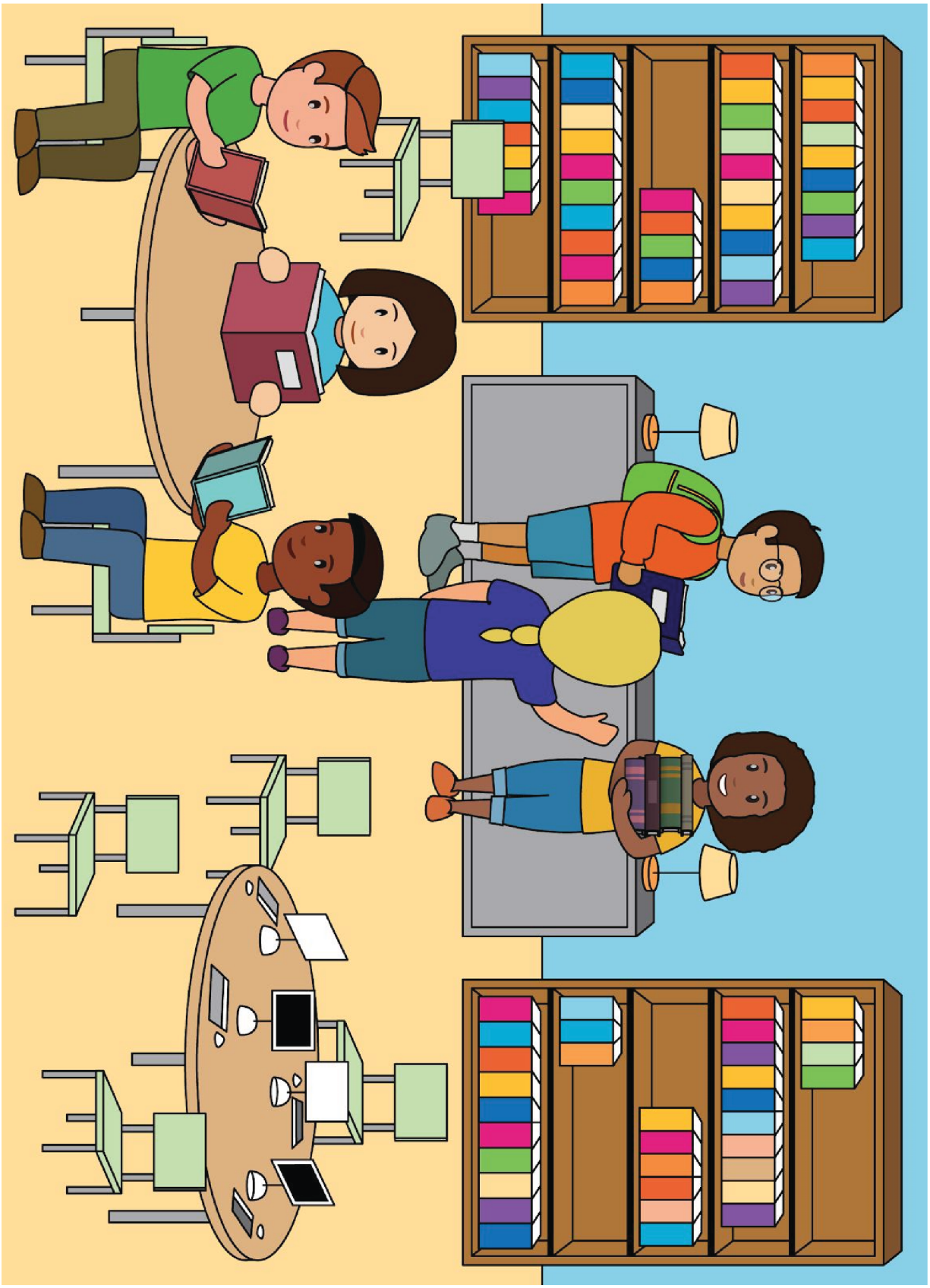

Picture G

CC BY NC 2024 Illustrative Mathematics®

Picture H

Directions:

- Partner A:
  - Choose 1 of the pictures. Write the letter.
  - Make up a story problem about the picture.
    Use addition or subtraction.
- Partner B: Solve the problem. Write a matching equation.
- Take turns.

picture:_____ equation: _____
picture:_____ equation: _____
picture:_____ equation: _____
picture:_____ equation: _____

CC BY NC 2024 Illustrative Mathematics®

Card Sort: Match Stories and Equations
J

$$7 + 2 = \square$$

Card Sort: Match Stories and Equations
K

$$9 = 5 + \square$$

Card Sort: Match Stories and Equations
L

$$4 + 5 = \square$$

Card Sort: Match Stories and Equations
M

$$9 - 6 = \square$$

Card Sort: Match Stories and Equations
N

$$9 - 5 = \square$$

Card Sort: Match Stories and Equations
O

$$9 = \square + \square$$

Card Sort: Match Stories and Equations
P

$$4 + \square = 9$$

Card Sort: Match Stories and Equations
Q

$$6 + \square = 9$$

Card Sort: Match Stories and Equations
R

$$9 - 4 = \square$$

Card Sort: Match Stories and Equations
S

$$9 - 3 = \square$$

CC BY NC 2024 Illustrative Mathematics®

Card Sort: Match Stories and Equations
T

$$9 = 7 + \square$$

Card Sort: Match Stories and Equations
U

$$3 + \square = 9$$

Card Sort: Match Stories and Equations
V

$$9 - 7 = \square$$

CC BY NC 2024 Illustrative Mathematics®