Unit 2, Lesson 11

# More, Fewer, or the Same

Let's figure out if there are more, fewer, or the same number of images.

Activity 3

# Introduce Bingo—Images

Choose a center.

Bingo

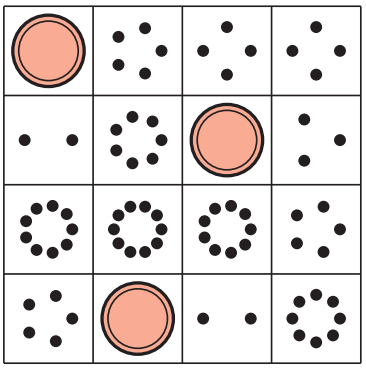

Math Stories

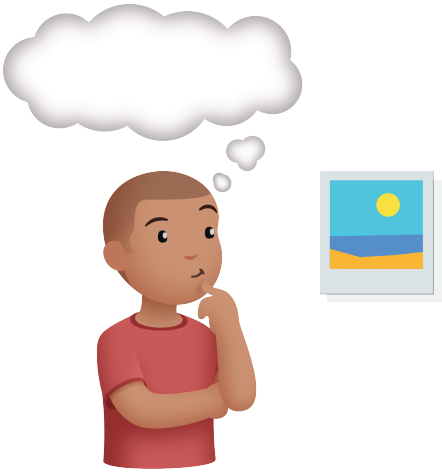

Connecting Cubes

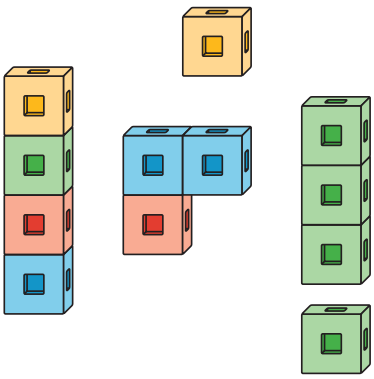

Number Race

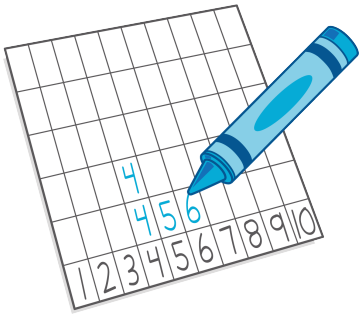