1.

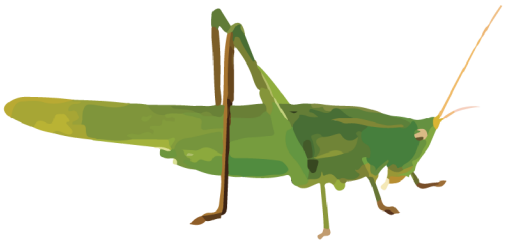

The grasshopper is the same length as a tower of _____ cubes.

_____

2.

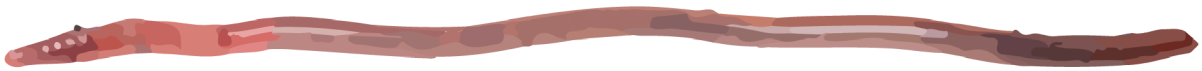

The earthworm is the same length as a tower of _____ cubes.

_____

3.

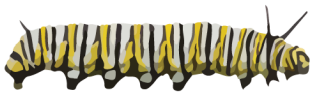

The caterpillar is the same length as a tower of _____ cubes.

_____

CC BY NC 2024 Illustrative Mathematics®

4.

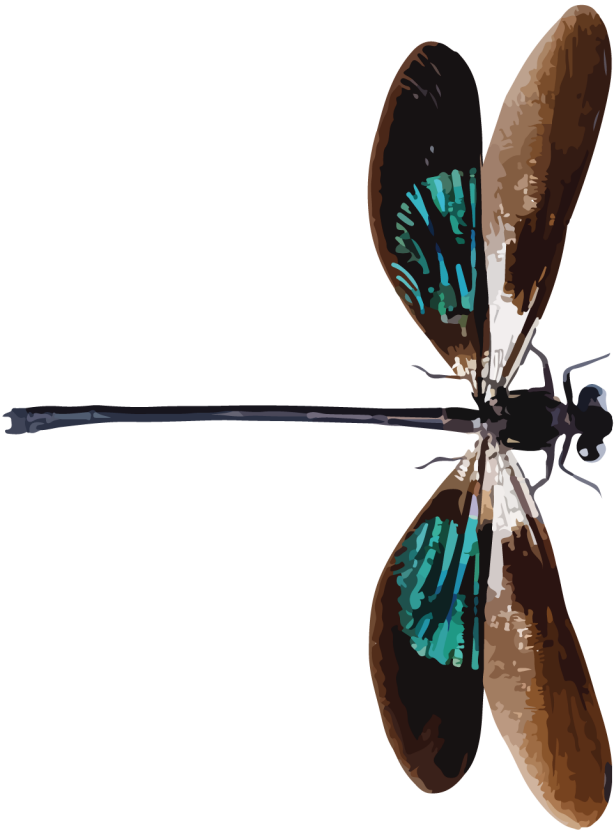

The dragonfly is the same length as a tower of _____ cubes.

_____

5.

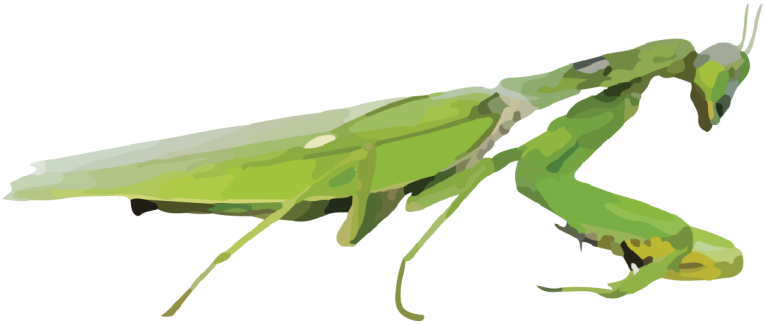

The praying mantis is the same length as a tower of _____ cubes.

_____

CC BY NC 2024 Illustrative Mathematics®

1.

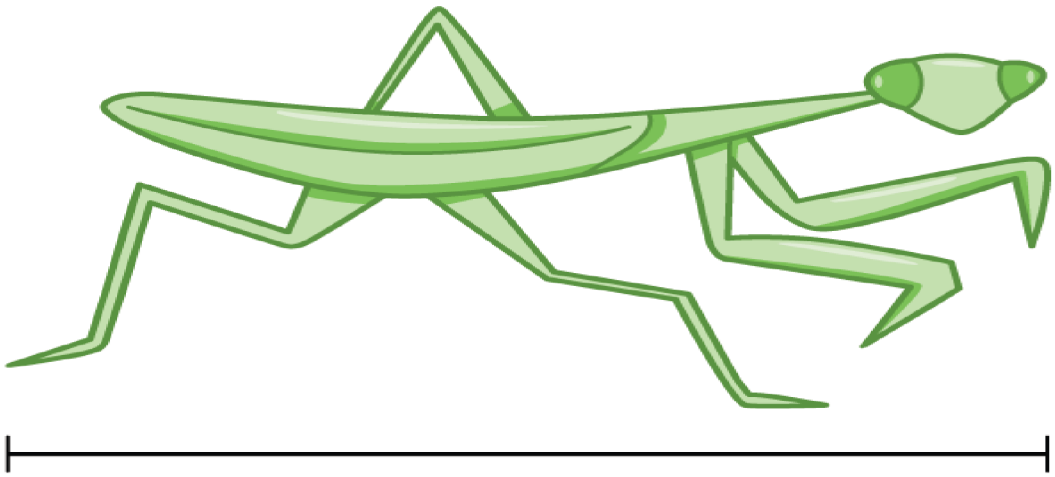

The praying mantis is _____ cubes long.

2.

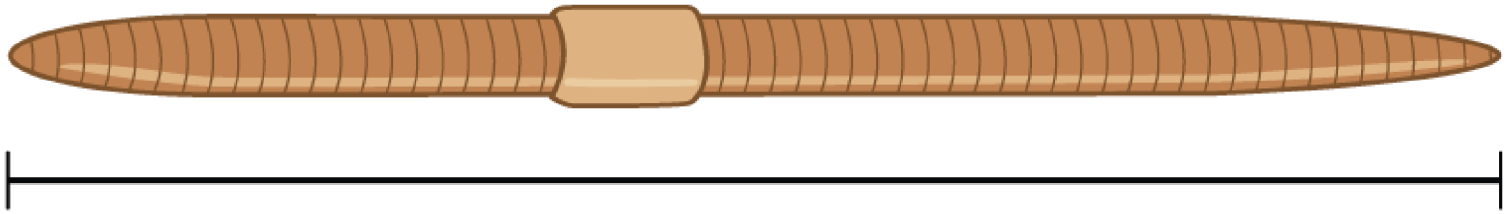

The earthworm is _____ cubes long.

CC BY NC 2024 Illustrative Mathematics®

3.

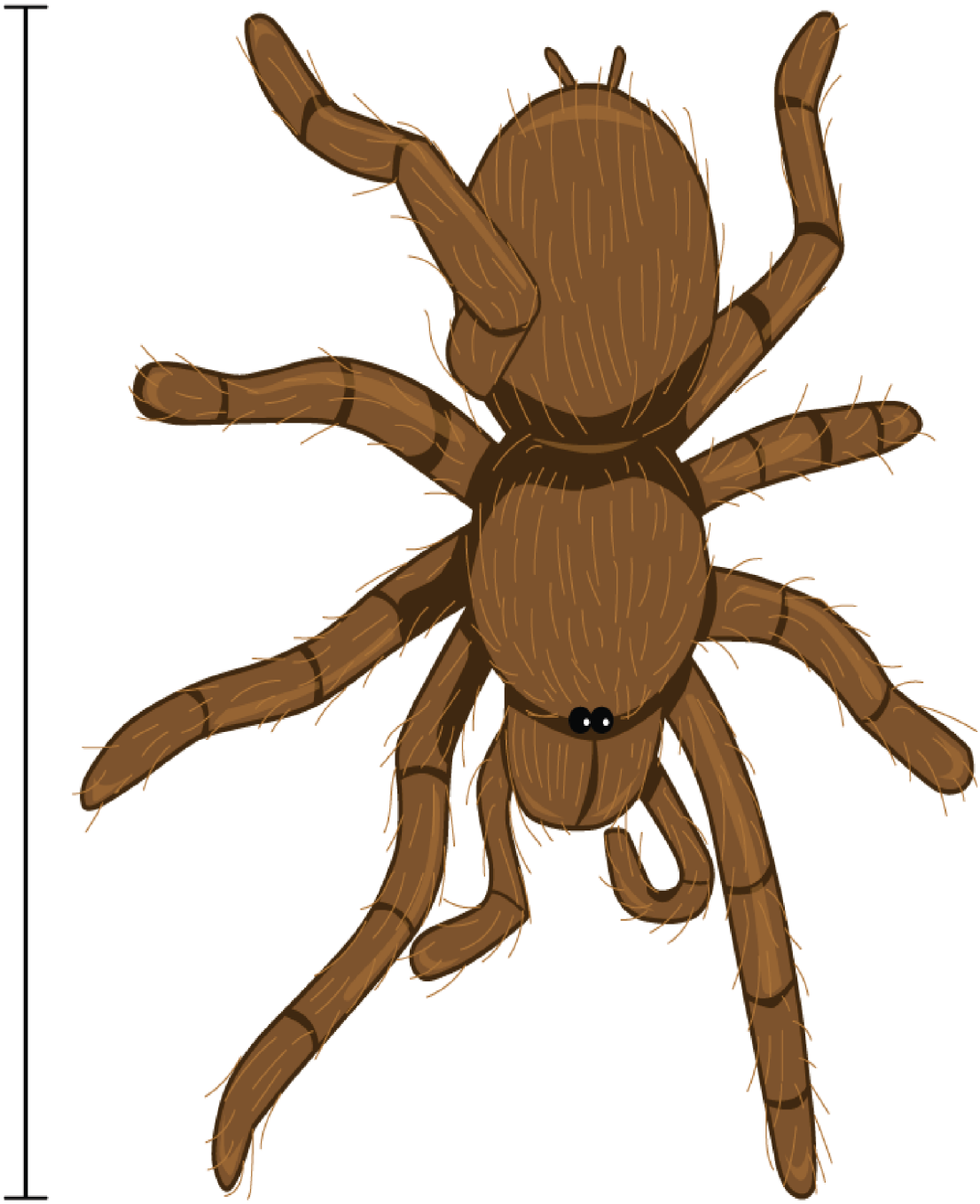

The tarantula is _____ cubes long.

4.

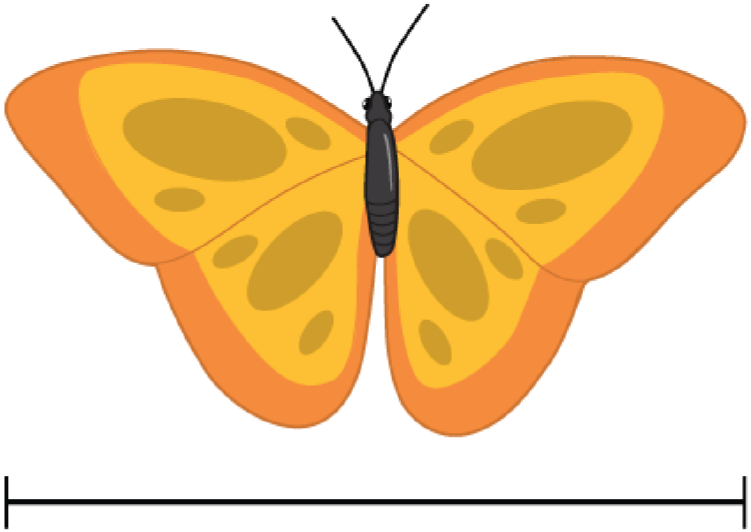

The butterfly is _____ cubes long.

5.

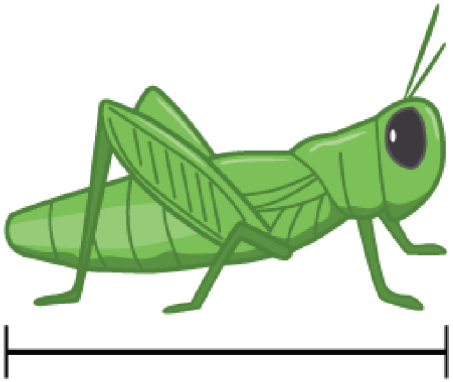

The grasshopper is _____ cubes long.

6.

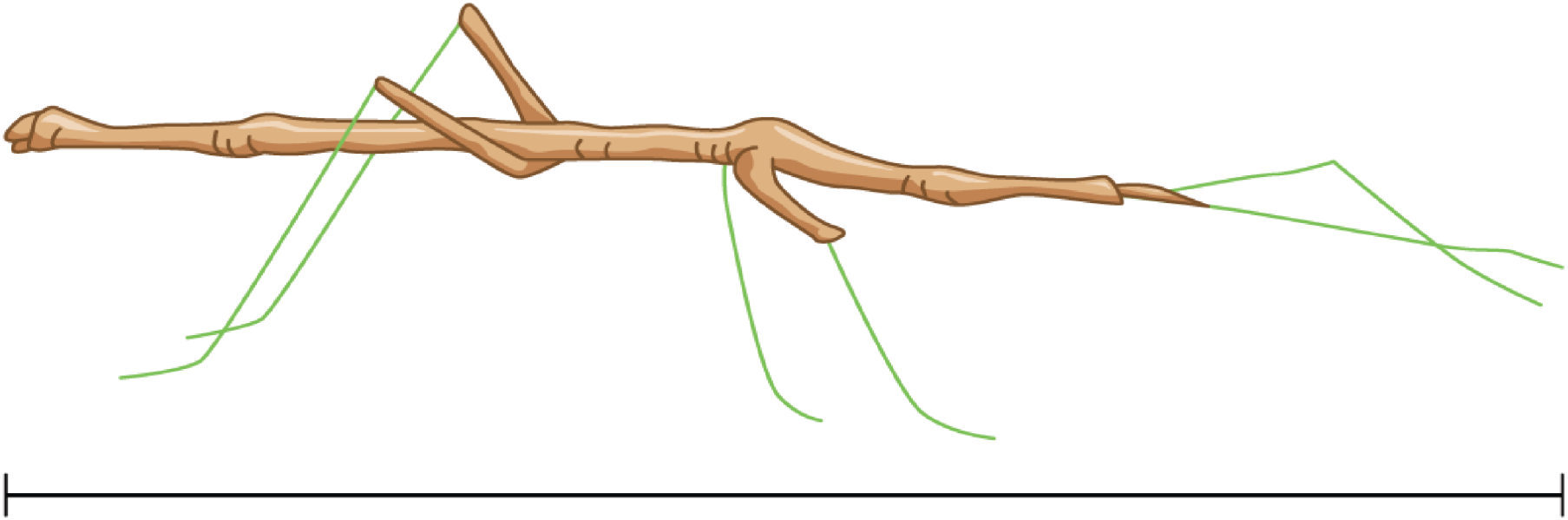

The stick bug is _____ cubes long.

CC BY NC 2024 Illustrative Mathematics®