Unit 5, Lesson 10

Tens and Tens, Ones and Ones

Let’s add 2-digit numbers.

Warm-up

How Many Do You See: Tens and Ones

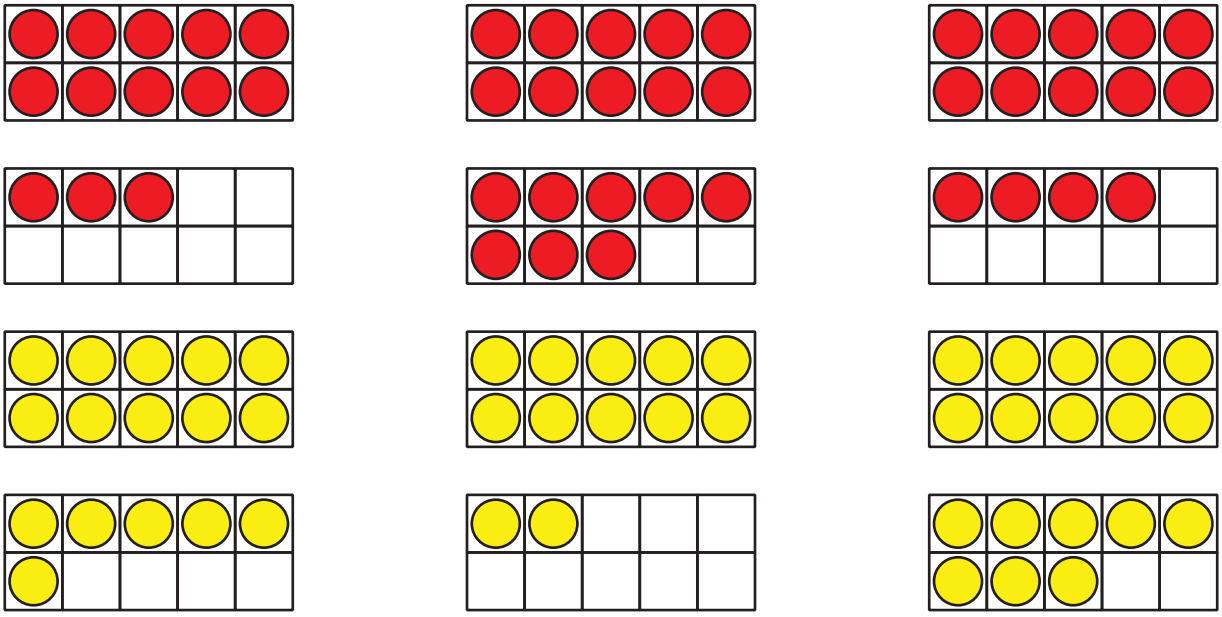

How many do you see?
How do you see them?

Activity 1

Priya‘s Work

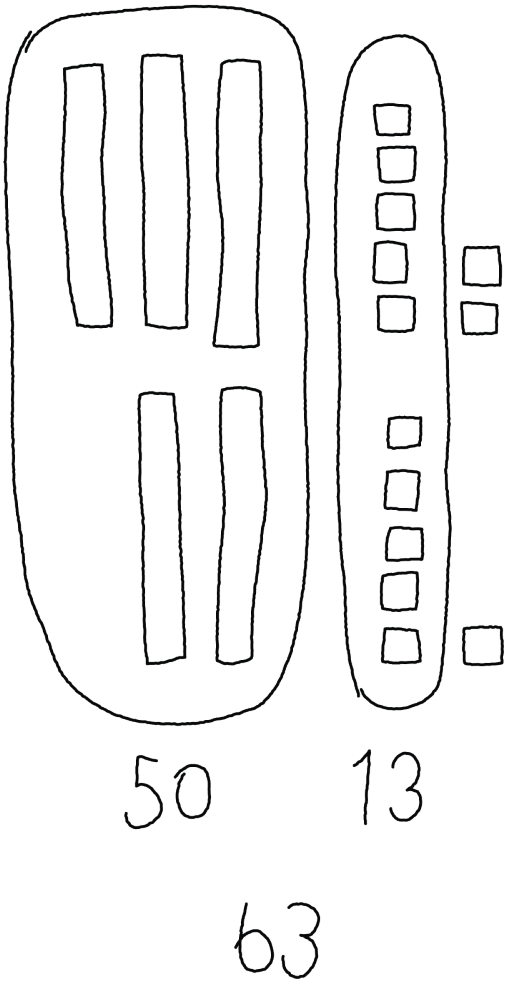

Find the value of $37 + 26$.

Priya's work

How did Priya find the value?

Activity 2

Finish the Work

1. Each expression shows a first step to find the number that makes each equation true.
   Finish the work to find the number that makes each equation true.
   Show your thinking using drawings, numbers, or words.

   a.

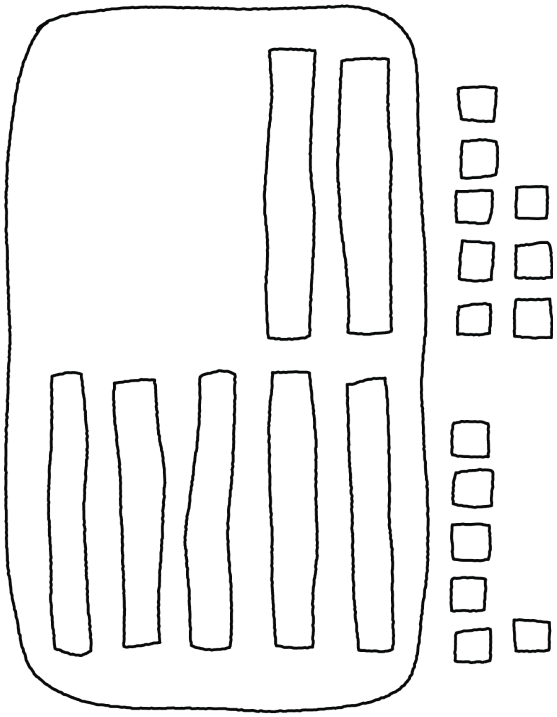

$28 + 56 = \square$

   First step: $20 + 50$

b.

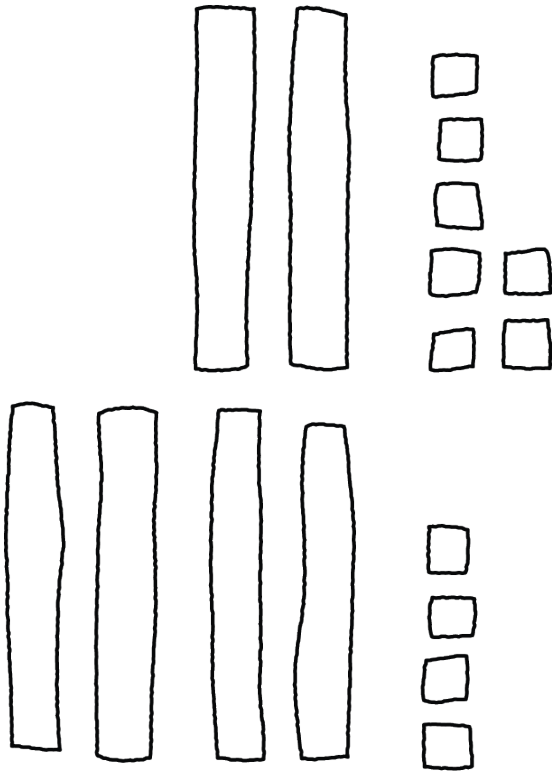

$27 + 44 = \square$

First step: $7 + 4$

2. Find the value of each sum.
   Show your thinking using drawings, numbers, or words.

   a. $34 + 57$

   b. $18 + 55$