Unit 8, Lesson 6

All Kinds of Attributes

Let’s use what we know about attributes of figures to create drawings.

 CC BY NC 2024
Illustrative Mathematics®

Warm-up

How Many Do You See: Dot after Dot

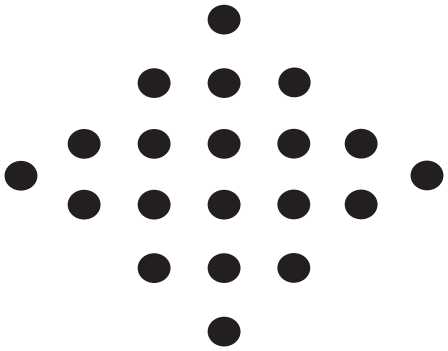

How many do you see? How do you see them?

 CC BY NC 2024
Illustrative Mathematics®

Activity 1

You're Gonna Draw It: It's Symmetric

1.

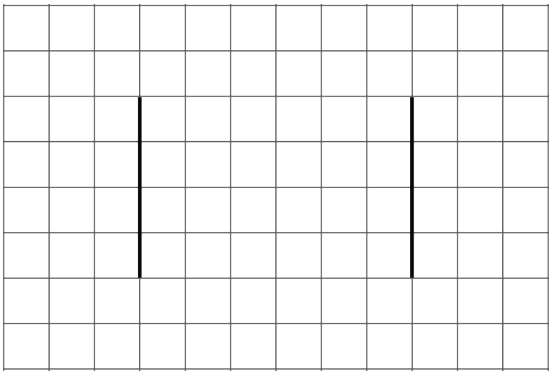

Here is a pair of parallel segments that have the same length.

Draw 1 or more segments to create a figure with only 1 line of symmetry.

2. Here are some other pairs of parallel segments. Draw more segments to make:
   a.

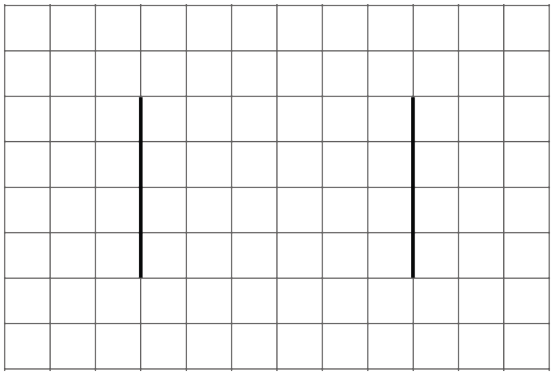

a figure with 2 lines of symmetry

b.

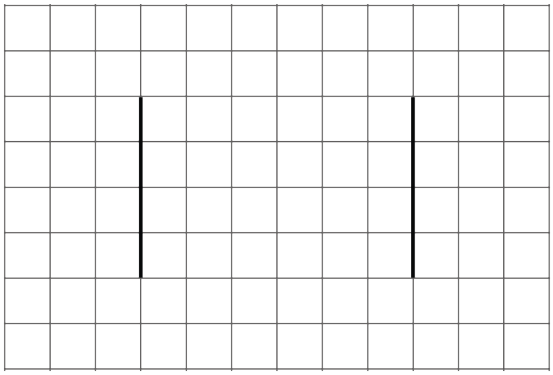

a figure with 0 lines of symmetry

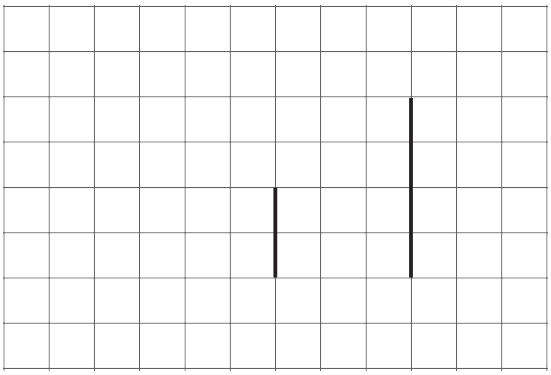

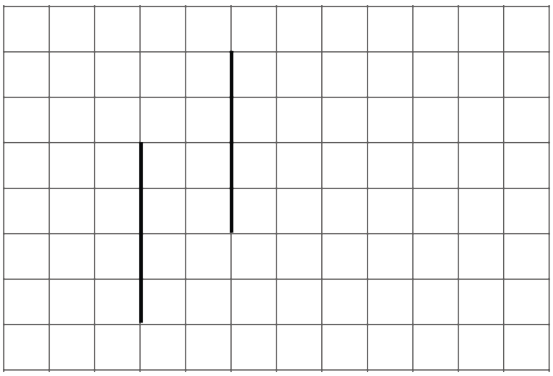

If you have time: Here are some other pairs of parallel lines. Draw more segments to create a figure with only 1 line of symmetry.

Activity 2

Hidden Shapes

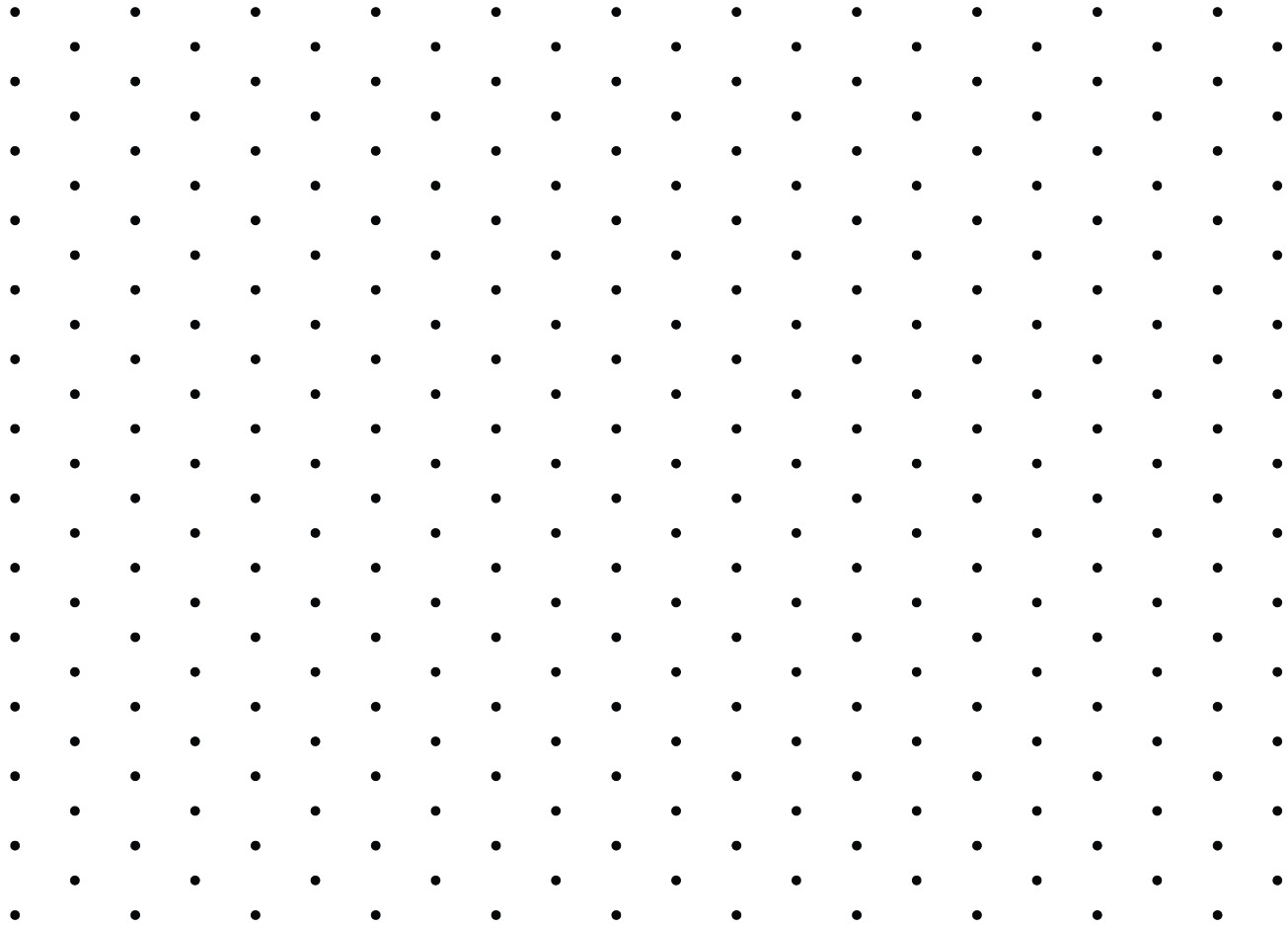

Here is a field of dots.

Can you connect the dots to create each of the following shapes? If so, draw the shapes. If not, explain your reasoning.

1. a triangle with only 1 line of symmetry
2. a quadrilateral with only 1 line of symmetry
3. a quadrilateral with 2 pairs of parallel sides
4. a quadrilateral with 1 pair of perpendicular sides
5. a rectangle
6. a 6-sided figure with only 1 line of symmetry