Unit 6, Lesson 16

# Identify Quarters

Let's learn about quarters and find the value of different sets of coins.

 CC BY NC 2024
Illustrative Mathematics® 

Activity 1

## How Much Is a Quarter Worth?

Write the names and the values of the coins you know.

| name | front | back | value |
|---|---|---|---|
| | 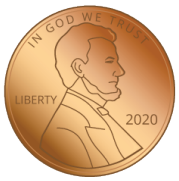  | 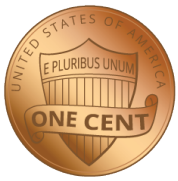  | |
| | 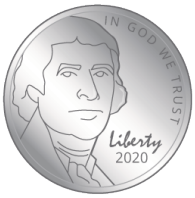  | 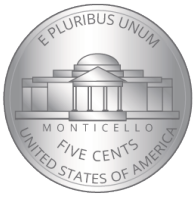  | |
| | 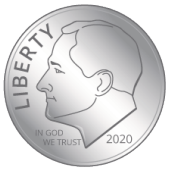  | 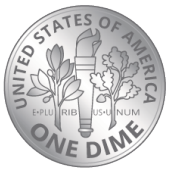  | |
| | 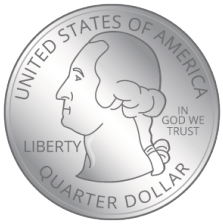  | 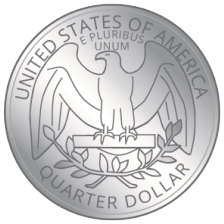  | |

Complete the table so each row shows a value in cents. Represent that value with 2 different groups of coins.

| coins | value in cents | coins with same value |
|---|---|---|
| 1. 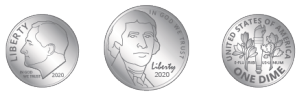 | | 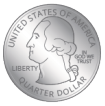 |
| 2. 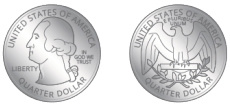 | 50¢ | |
| 3. 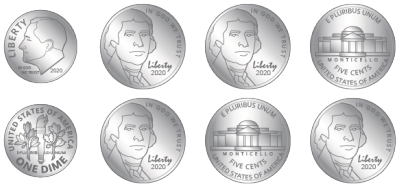 | | |
| 4. 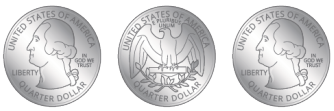 | | |
| 5. 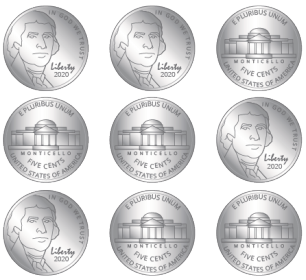 | | |
| 6. | 80¢ | |

Activity 2

## More Coins to Compare

1.

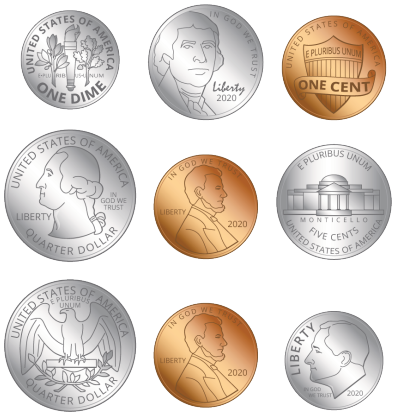

Elena's coins

Elena has:

quarters

dimes

nickels

pennies

How many cents? Show your thinking, using drawings, numbers, or words.

2.

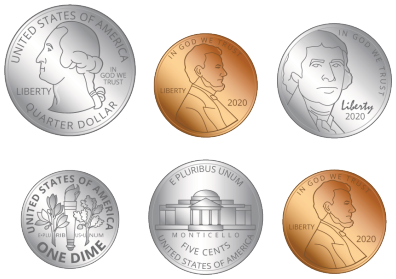

Tyler's coins

Tyler has:

quarters

dimes

nickels

pennies

How many cents? Show your thinking, using drawings, numbers, or words.

3. Make your own set of coins with a value of 97¢.

   I used:

   quarters

   dimes

   nickels

   pennies

4. Make your own set of coins with a value of 66¢. Use the fewest coins possible.

   I used:

   quarters

   dimes

   nickels

   pennies