7	4	1
8	5	2
10	6	3

CC BY NC 2024 Illustrative Mathematics®

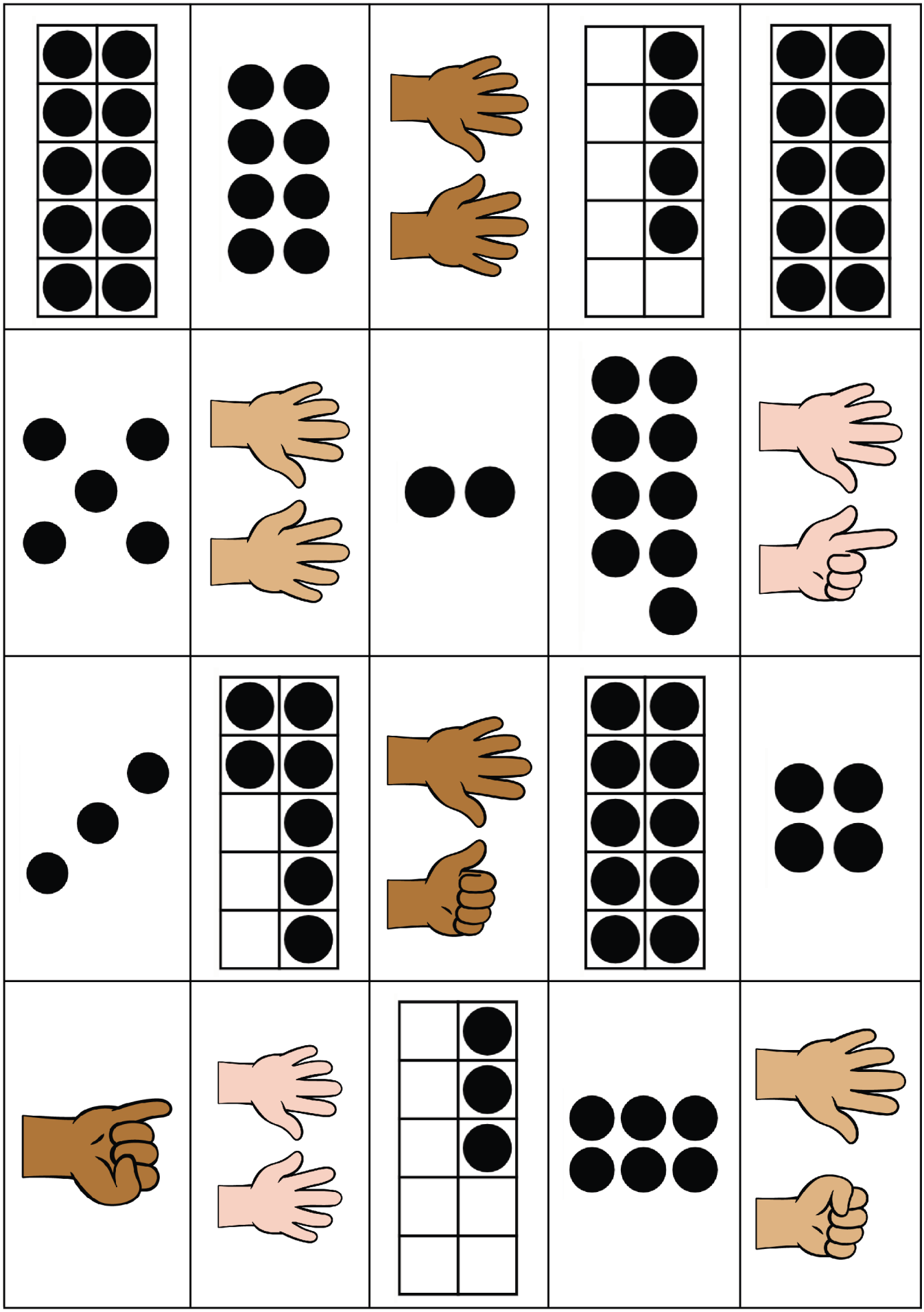

CC BY NC 2024 Illustrative Mathematics®

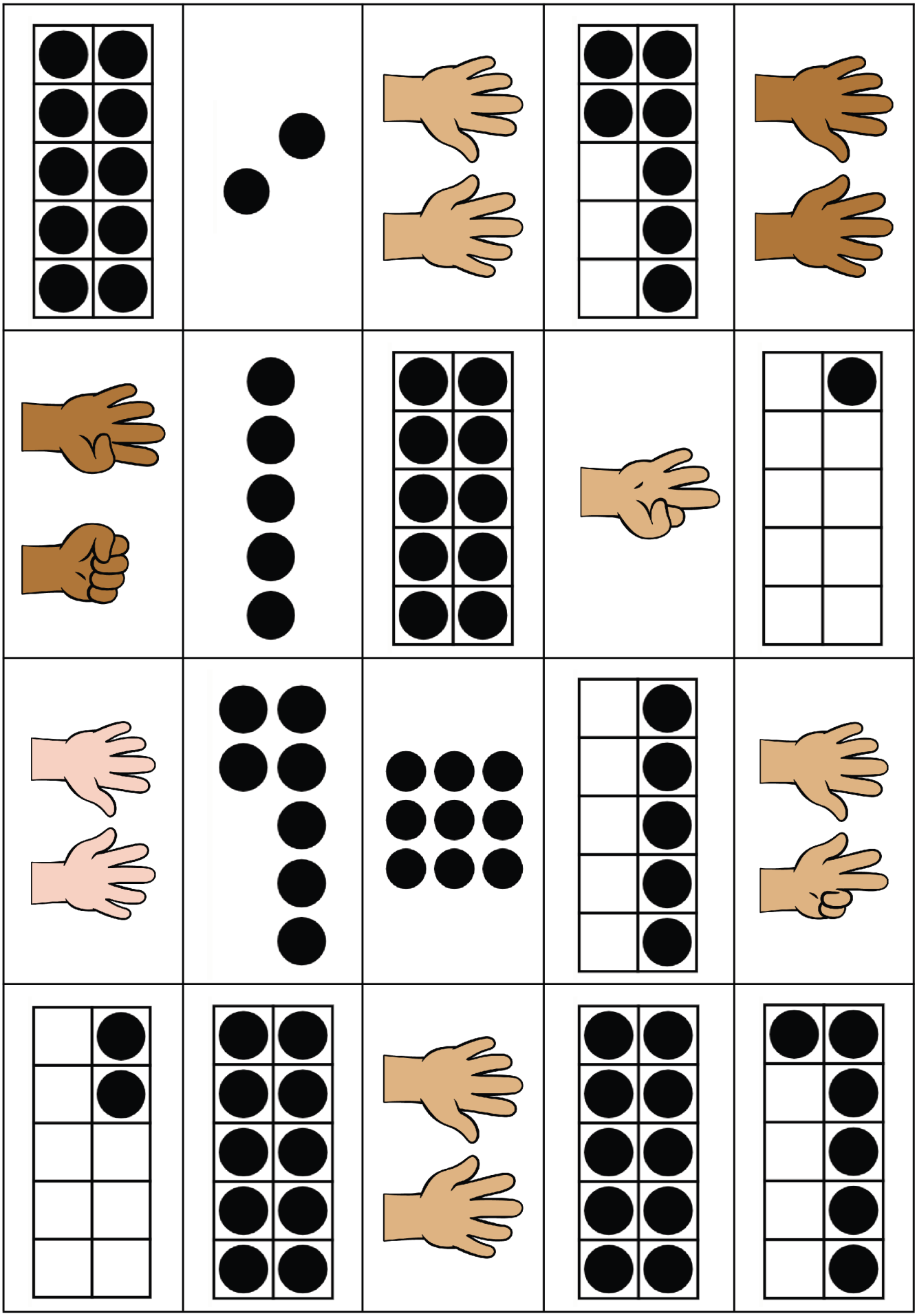

CC BY NC 2024 Illustrative Mathematics®

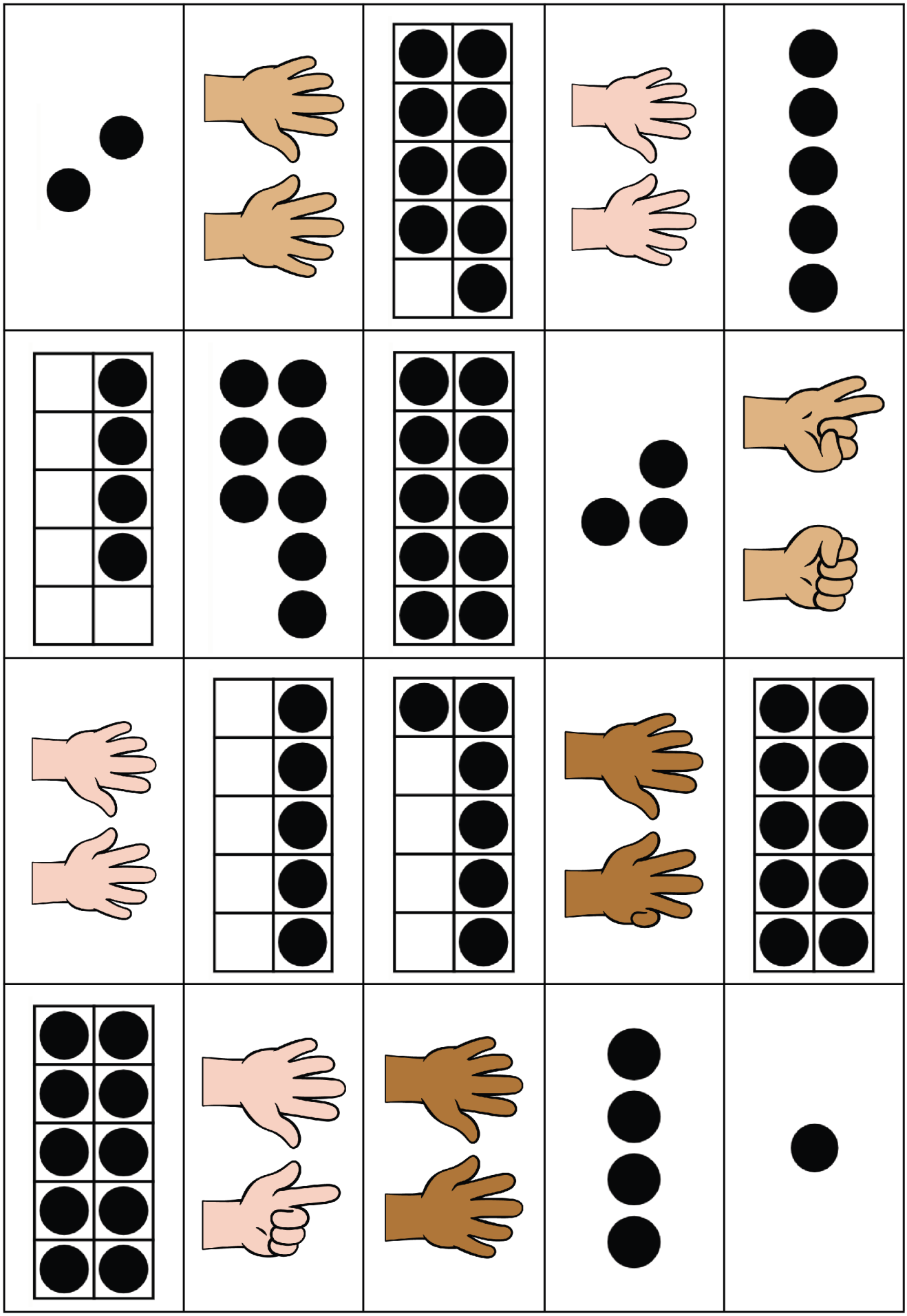

CC BY NC 2024 Illustrative Mathematics®

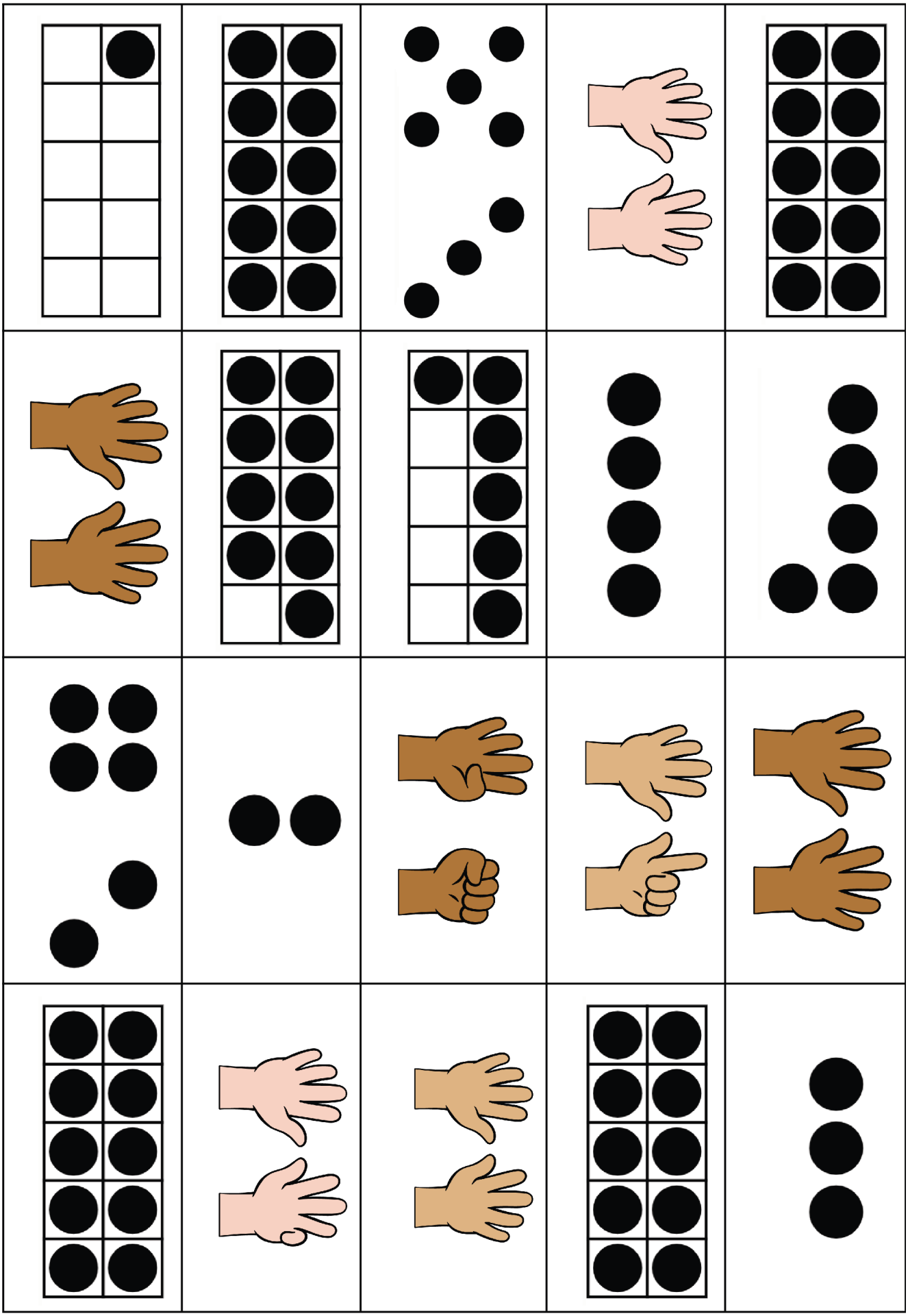

CC BY NC 2024 Illustrative Mathematics®

Escribe una expresión (10 + 4)
10 + ____
10 + ____
10 + ____
10 + ____
10 + ____
10 + ____
10 + ____
10 + ____

CC BY NC 2024 Illustrative Mathematics®