Unit 7, Lesson 4

Attributes of Rectangles, Rhombuses, and Squares

Let's find out what makes rectangles, rhombuses, and squares what they are.

Warm-up

Which Three Go Together: More Attributes

Which 3 go together?

A

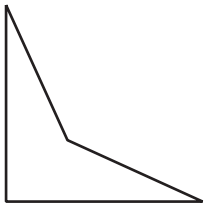

B

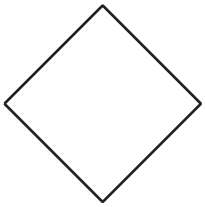

C

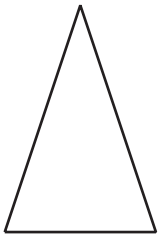

D

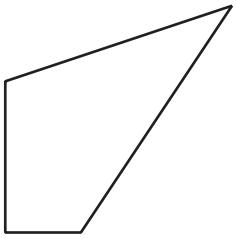

Activity 1

What Makes These Shapes So?

1. These are right triangles.

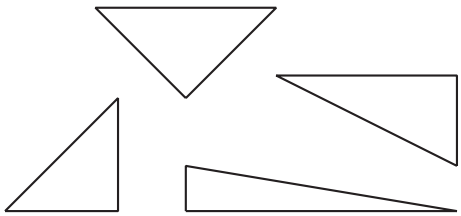

These are not right triangles.

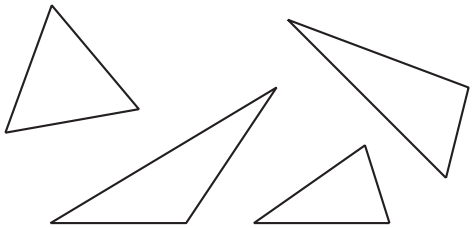

a.

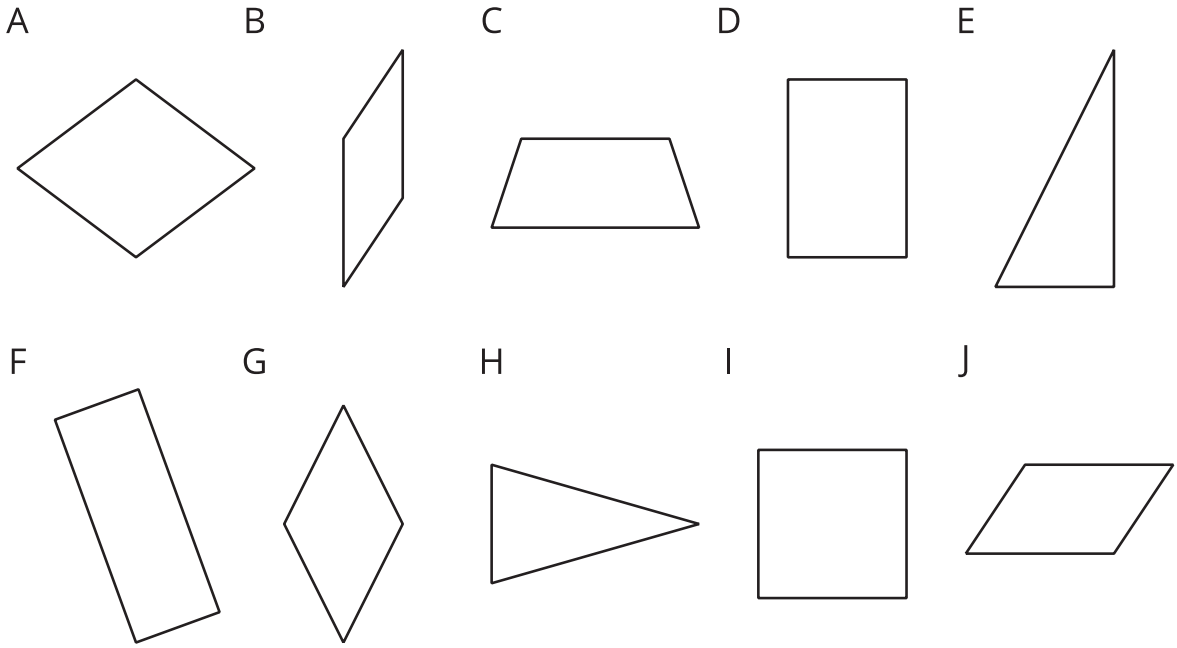

Which of the following are right triangles? Circle them.

b. What makes a shape a right triangle?

2. These are rectangles.

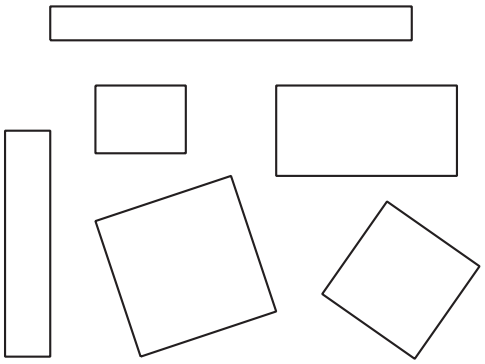

These are not rectangles.

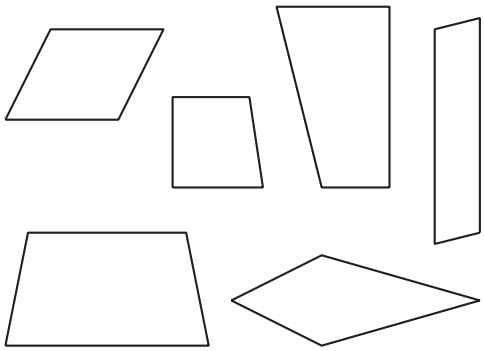

a.

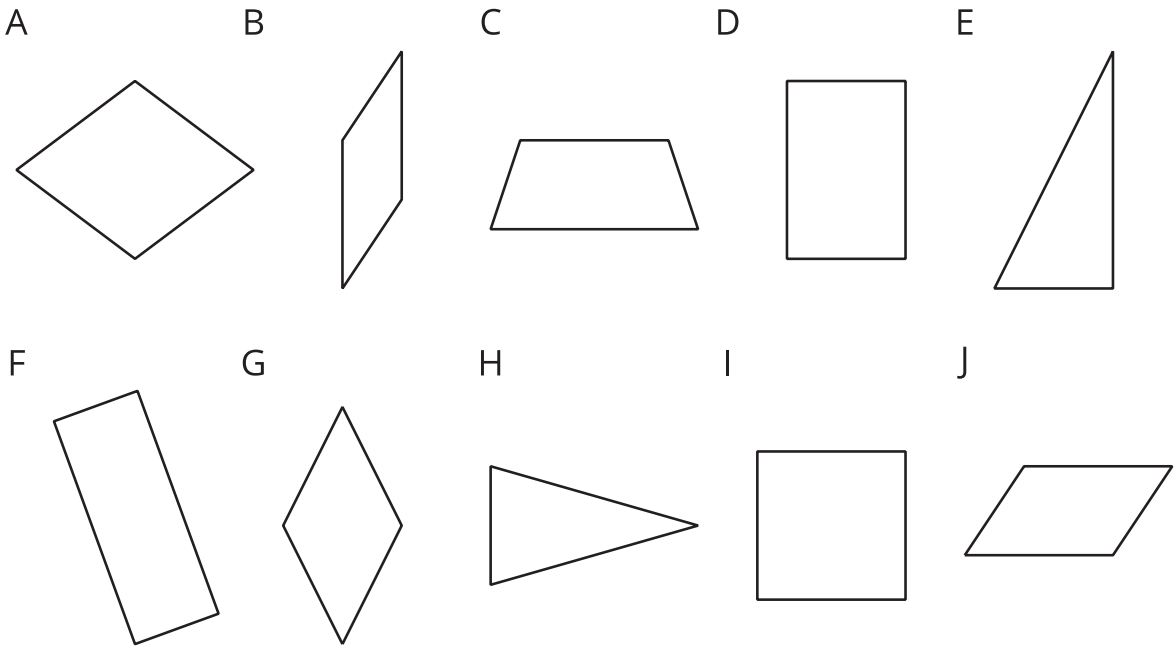

Which of the following are rectangles? Circle them.

b. What makes a shape a rectangle?

3. These are rhombuses.

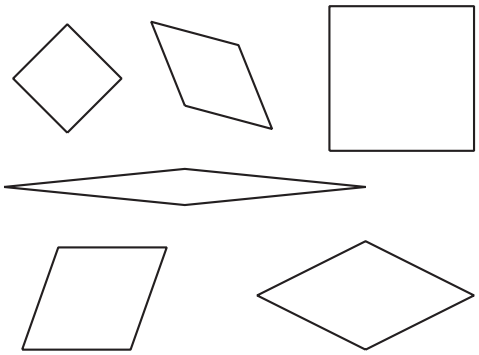

These are not rhombuses.

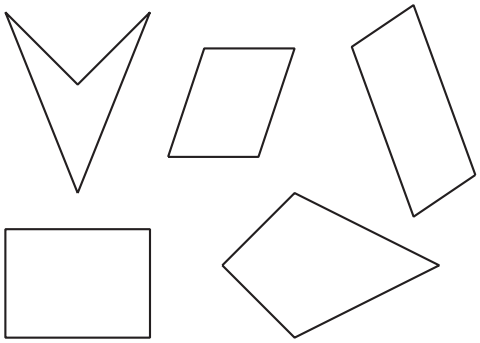

a.

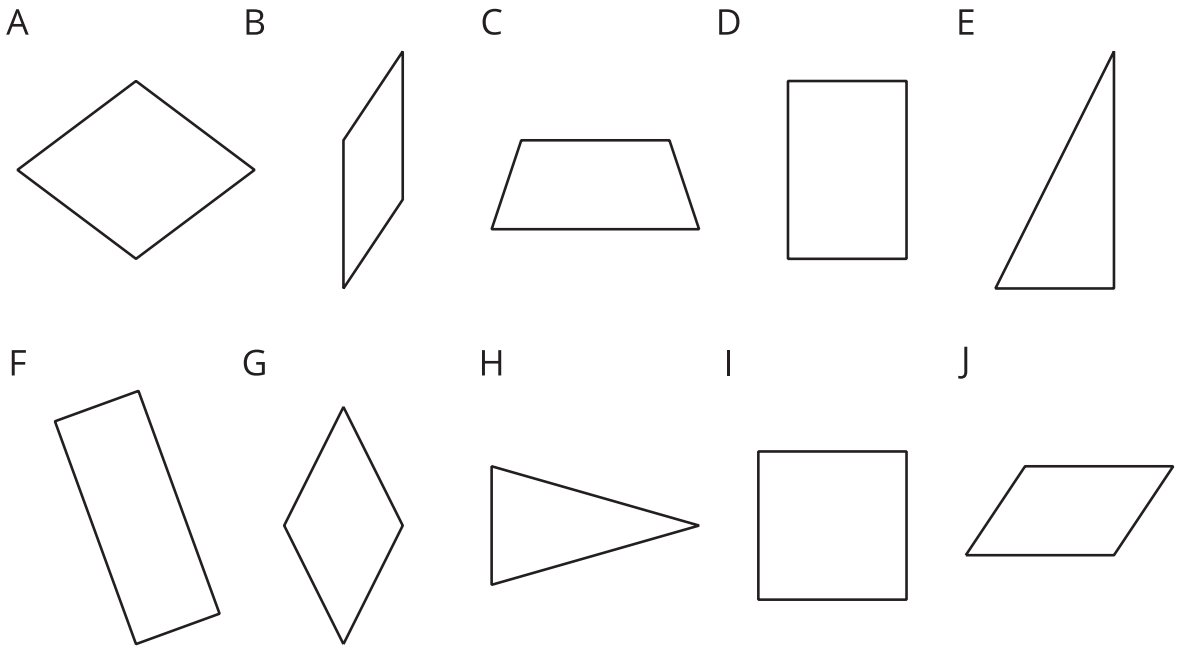

Which of the following are rhombuses? Circle them.

b. What makes a shape a rhombus?

4. These are squares.

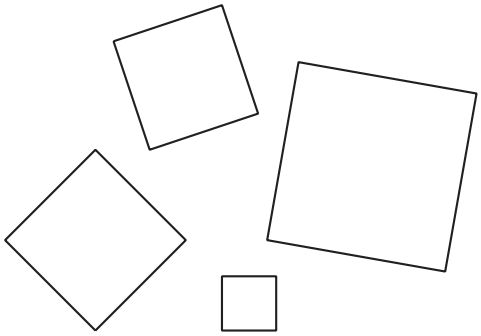

These are not squares.

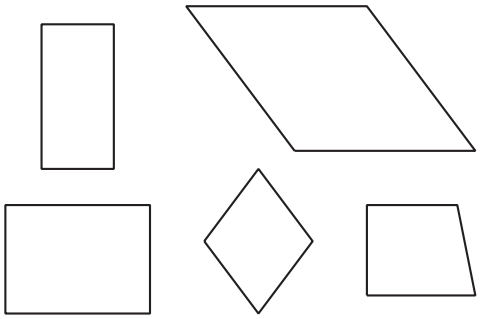

a.

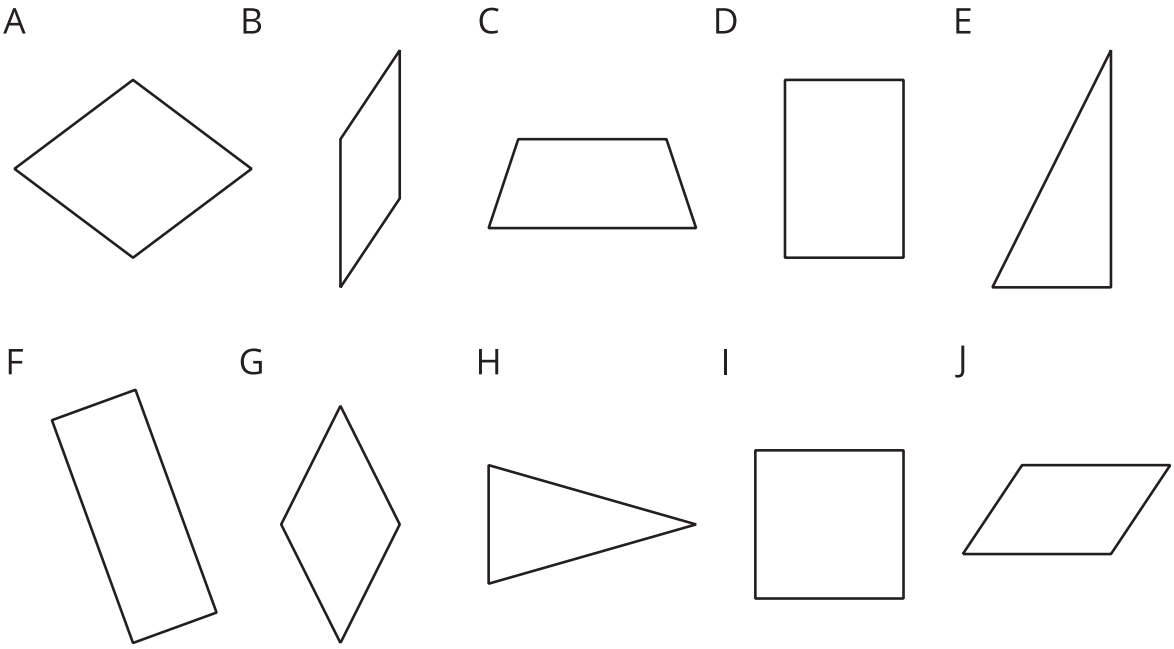

Which of the following are squares? Circle them.

b. What makes a shape a square?