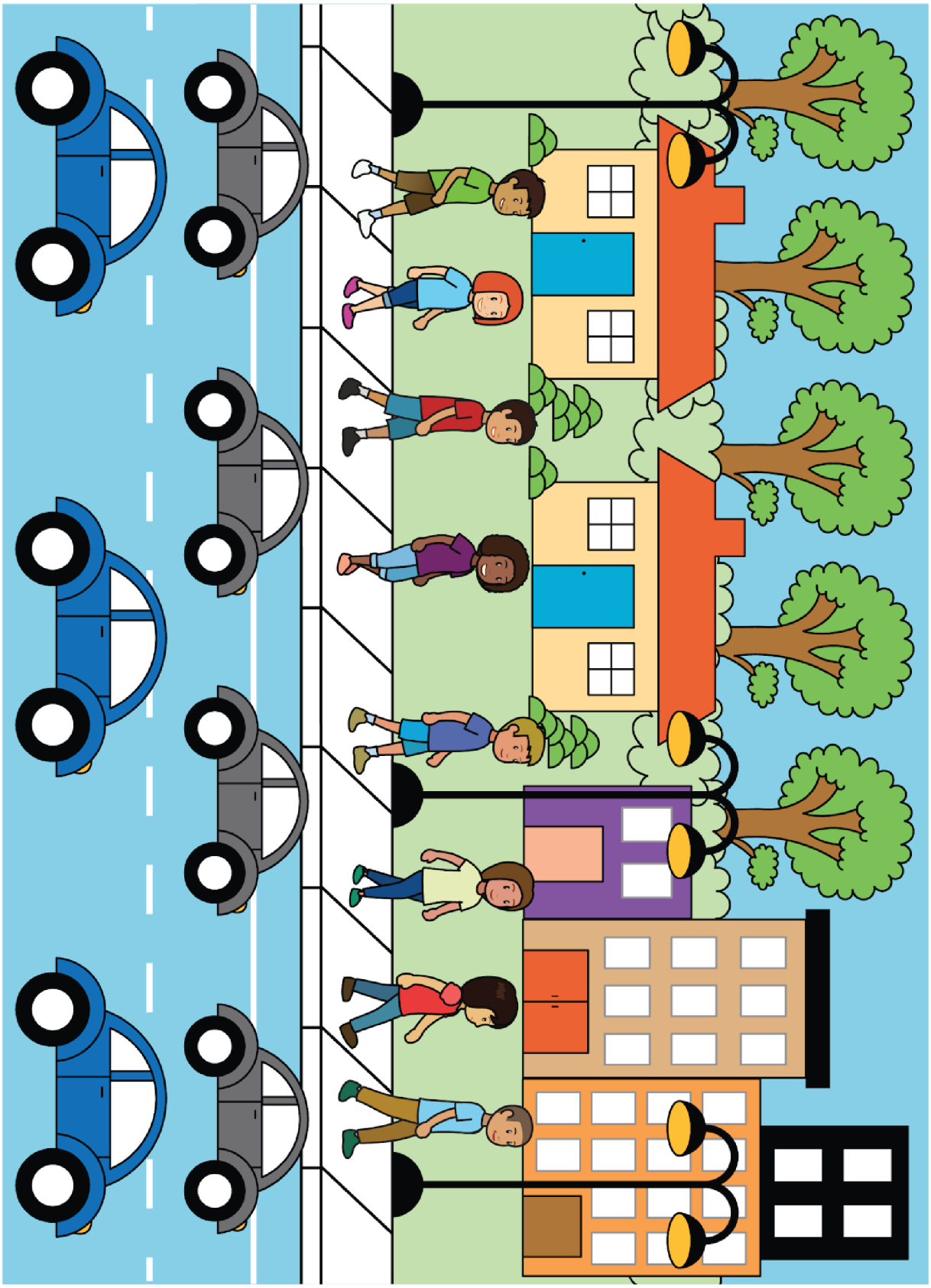

Picture A

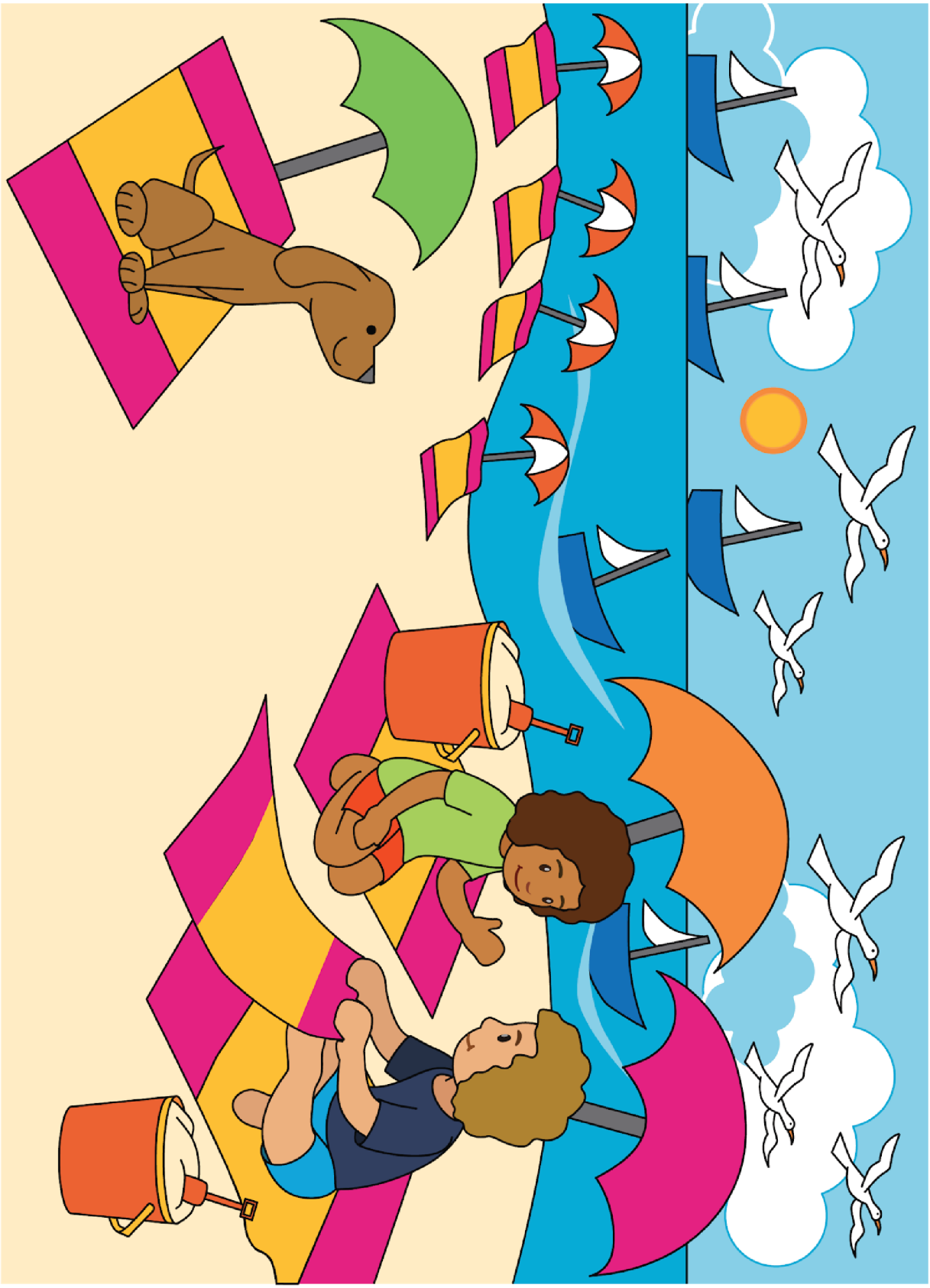

Picture B

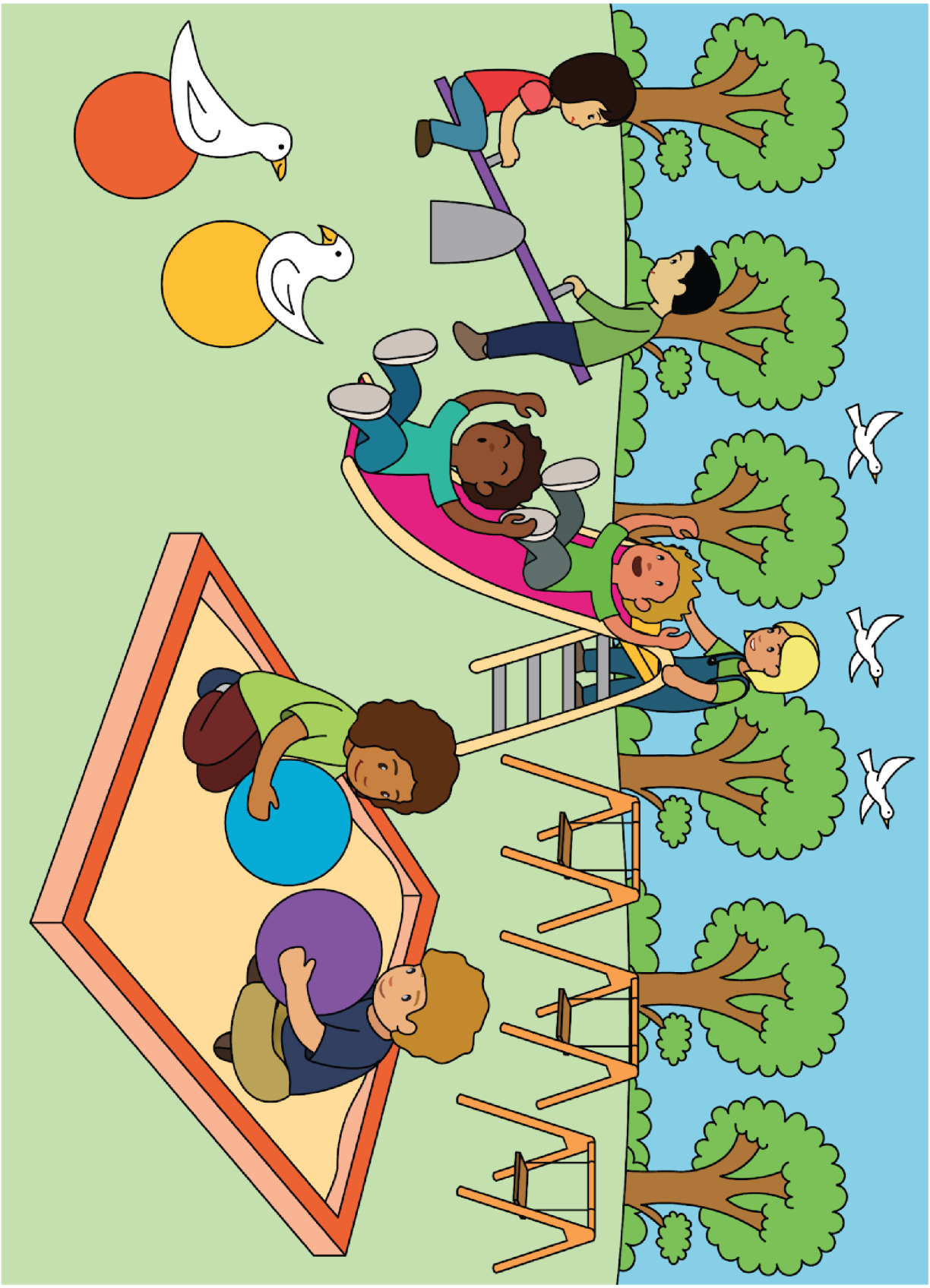

Picture C

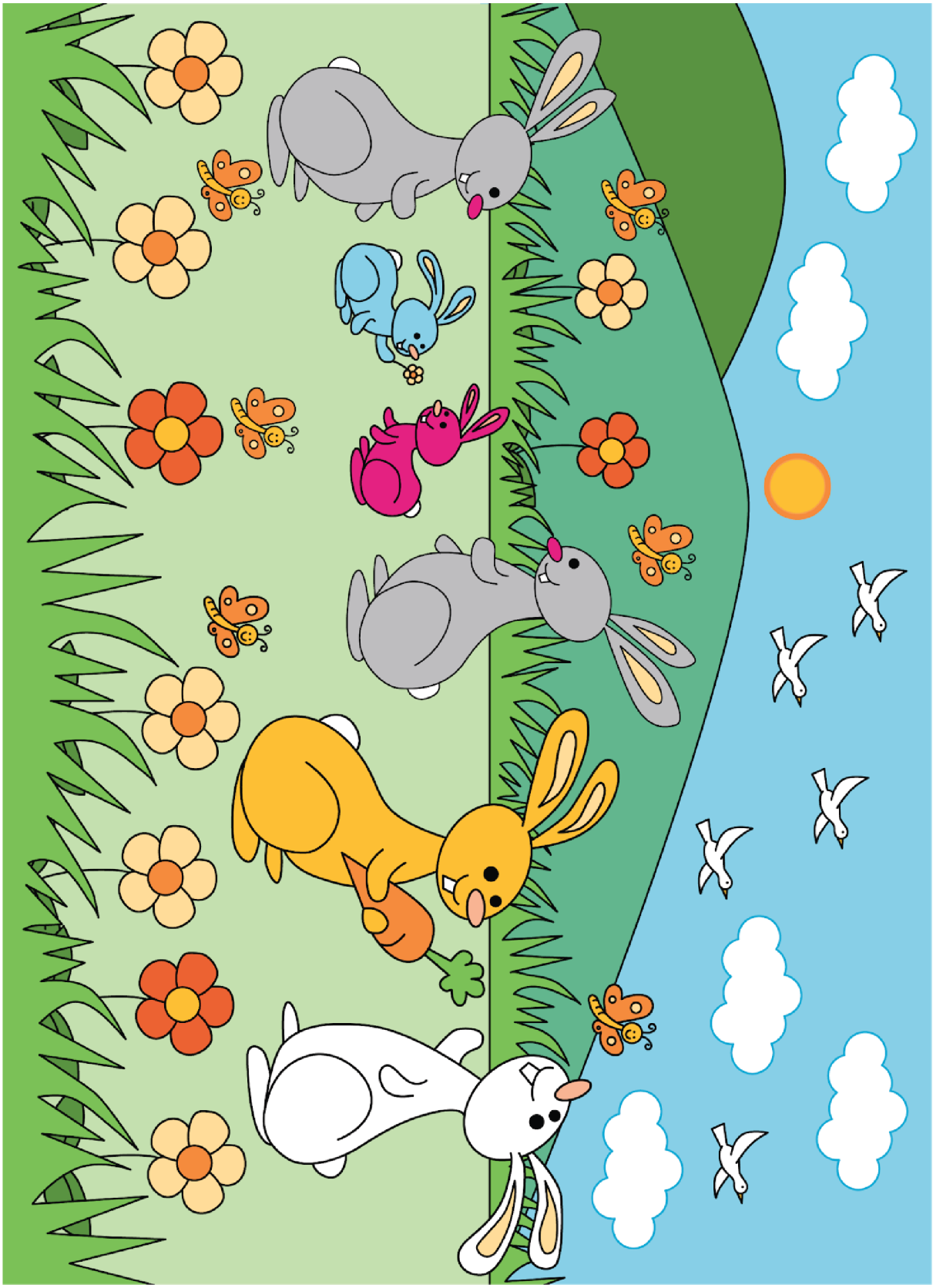

Picture D

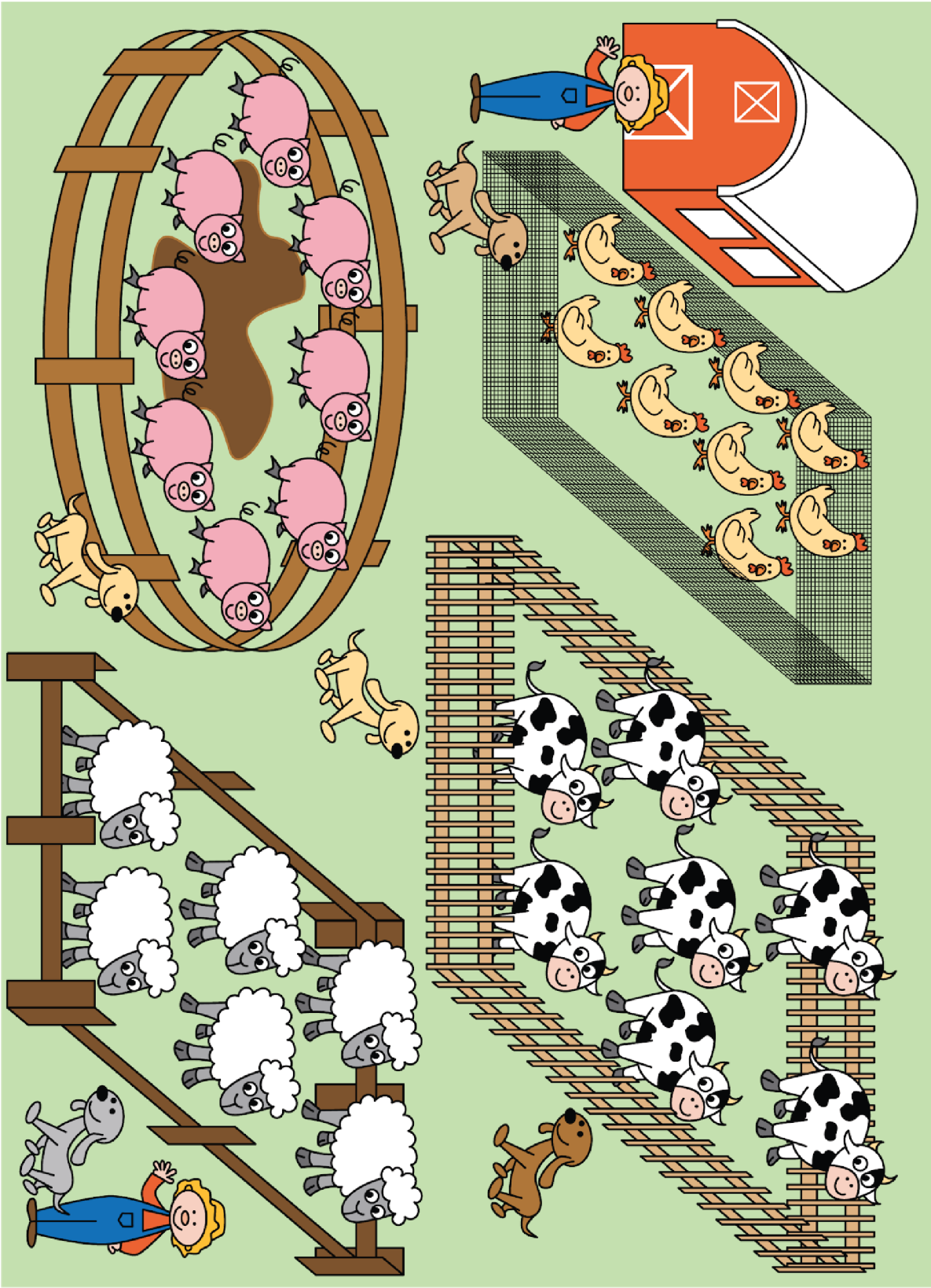

Picture E

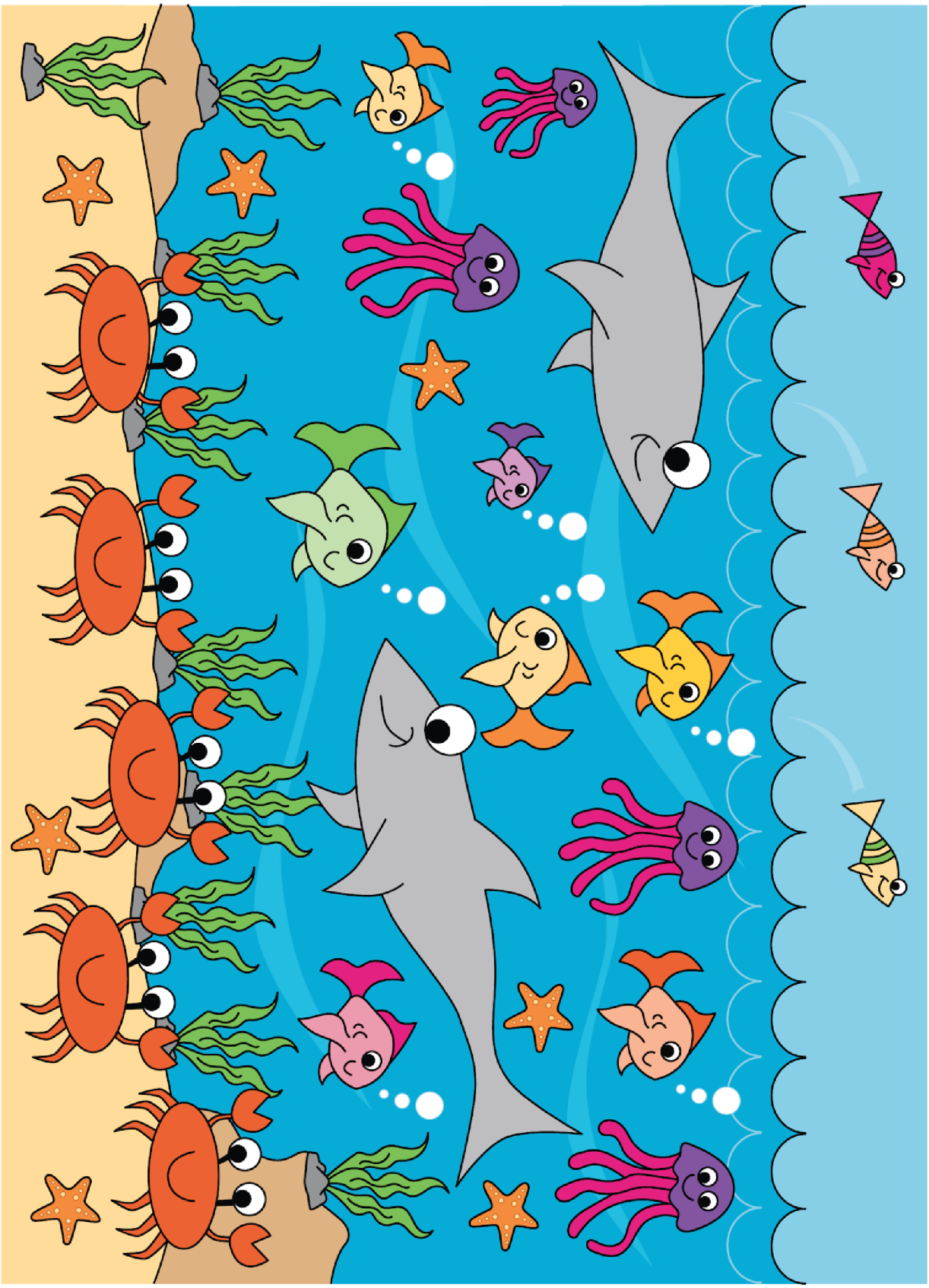

Picture F

CC BY NC 2024 Illustrative Mathematics®

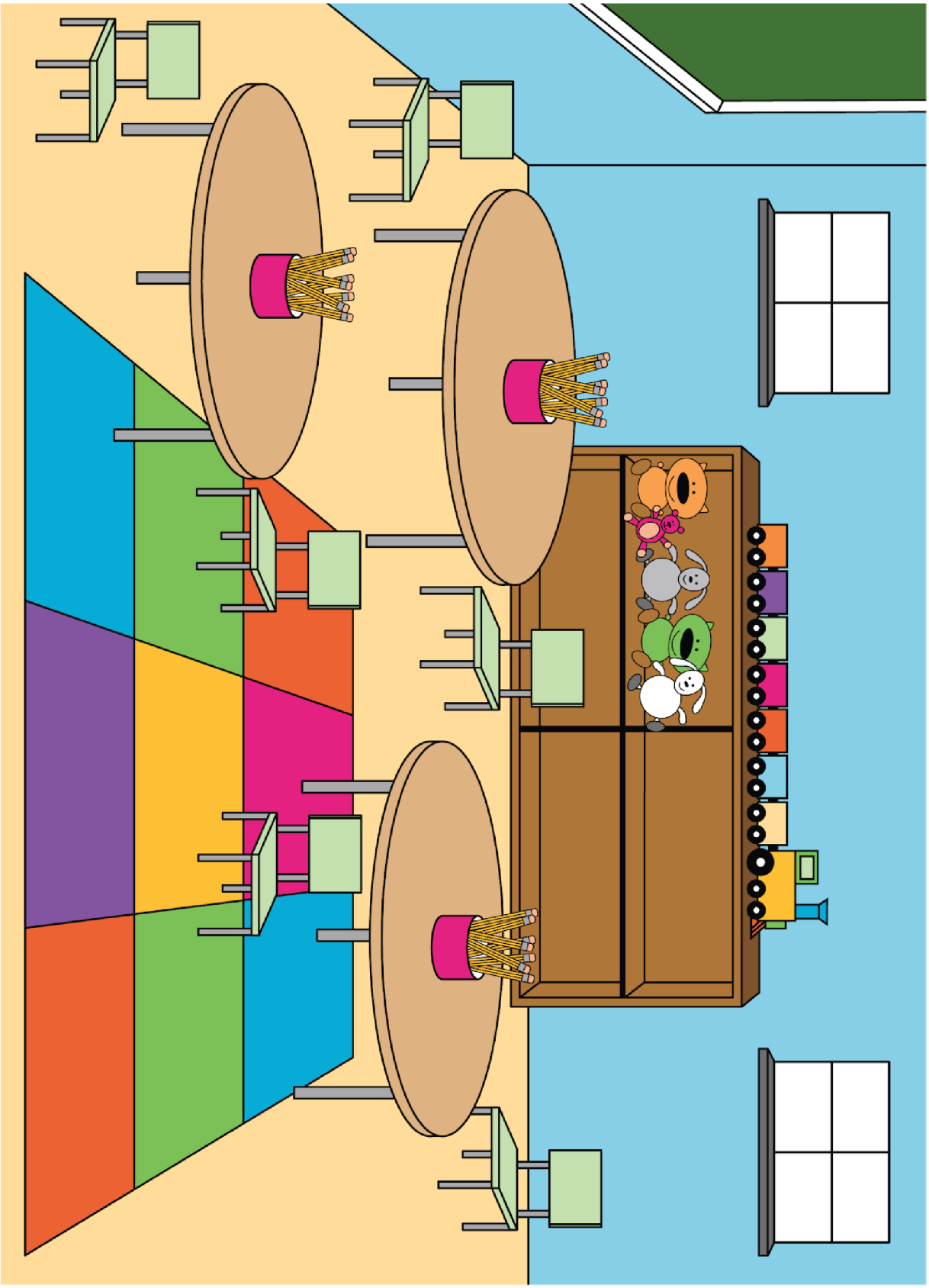

Picture G

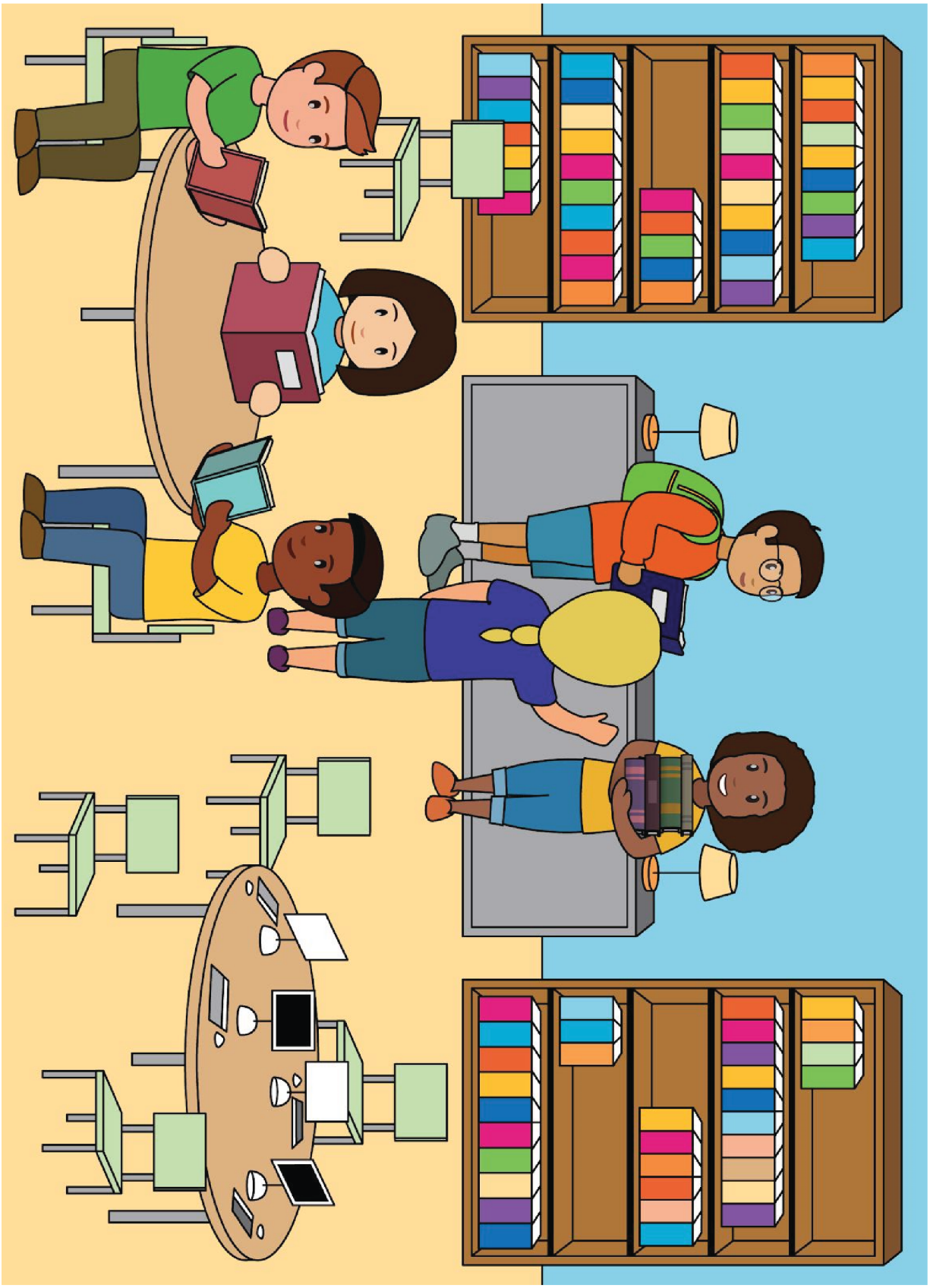

Picture H

Directions:

- Partner A:
  - Choose 1 of the pictures. Write the letter.
  - Make up a story problem about the picture.
    Use addition or subtraction.
- Partner B: Solve the problem. Write a matching equation.
- Take turns.

| |
|---|
| picture:_____<br><br>equation: _____ |
| picture:_____<br><br>equation: _____ |
| picture:_____<br><br>equation: _____ |
| picture:_____<br><br>equation: _____ |

CC BY NC 2024 Illustrative Mathematics®