Grade 2 Unit 6
Lesson 16
CC BY 2021 Illustrative Mathematics®

Unit 6 Lesson 16: Identify Quarters

WU Choral Count: Counting on by 5 (Warm up)

Student Task Statement

1 How Much is a Quarter Worth?

Images for Launch

name	front	back	value
	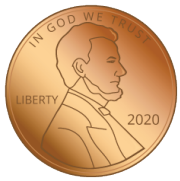 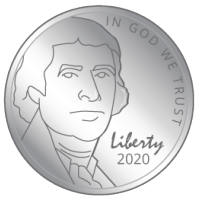 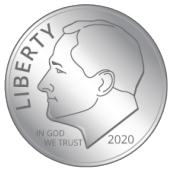 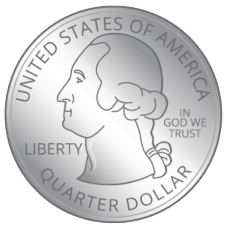	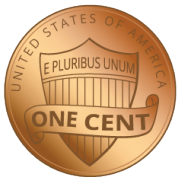 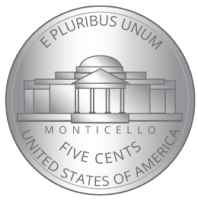 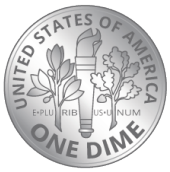 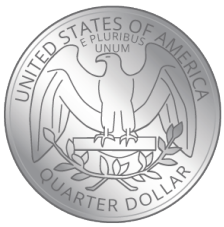	

Student Task Statement

Write the names and values of the coins you know.

name	front	back	value
	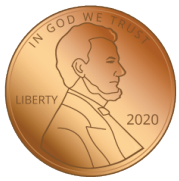	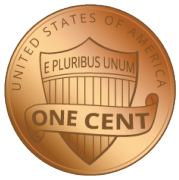	
	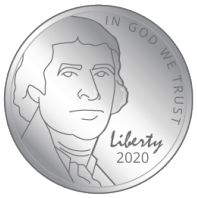	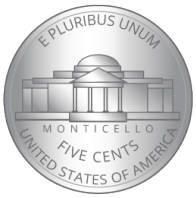	
	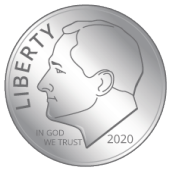	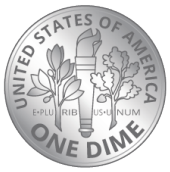	
	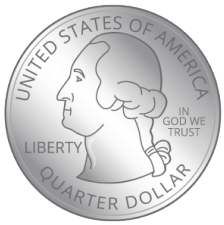	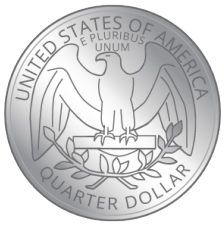	

Complete the table so each row shows a value in cents and two different groups of coins that have that value.

coins	value in cents	coins with same value
1. 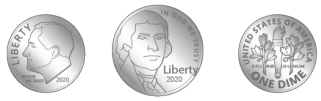		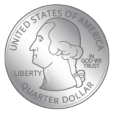
2. 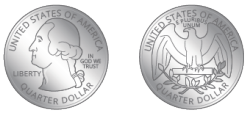	50¢	
3. 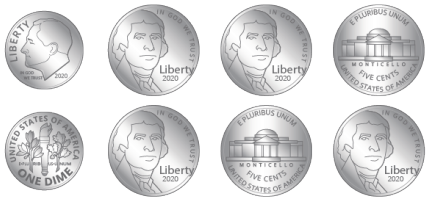		
4. 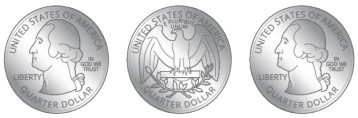		
5. 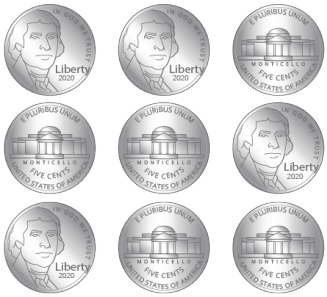		
6.	80¢	

2 More Coins to Compare

Student Task Statement

1.

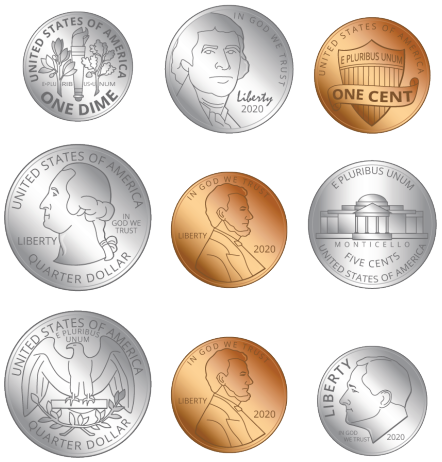

Elena's Coins

Elena has:

quarters

dimes

nickels

pennies

How many cents? Show your thinking.

2.

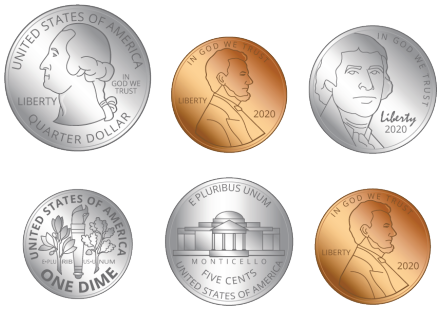

Tyler's Coins

Tyler has:

quarters

dimes

nickels

pennies

How many cents? Show your thinking.

3. Make your own set of coins with a value of 97¢.

   I used:

   quarters

   dimes

   nickels

   pennies

4. Make your own set of coins with a value of 66¢. Use the fewest number of coins possible.

   I used:

quarters

dimes

nickels

pennies