CC BY 2021 Illustrative Mathematics®

Unit 6 Lesson 11: Count Images (Part 1)

WU Choral Count: Count to 90 and Count On (Warm up)

Student Task Statement

1 Find 10 Ones to Count

Student Task Statement

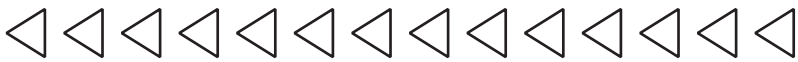

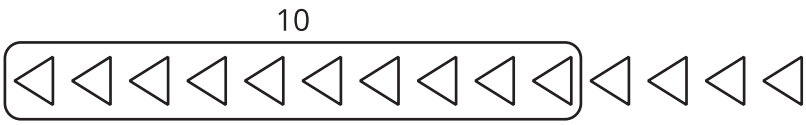

1.

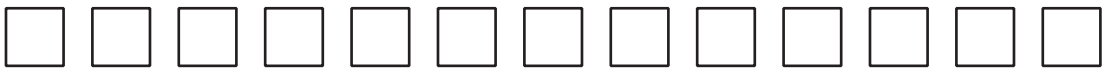

There are _____ squares.

2.

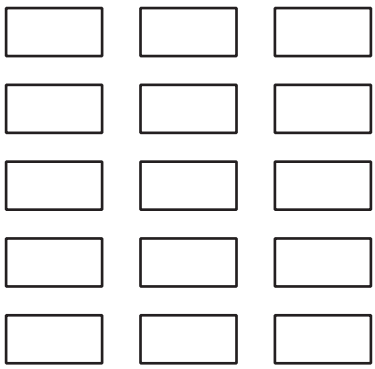

There are _____ rectangles.

3.

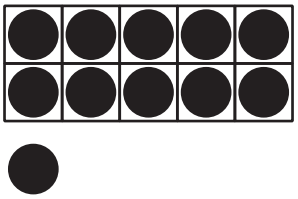

There are _____ dots.

4.

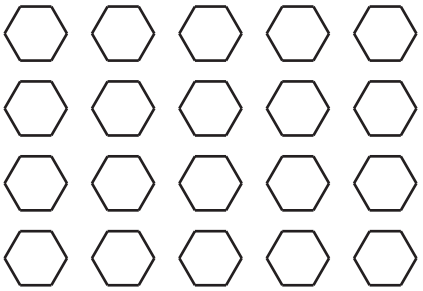

There are _____ hexagons.

5.

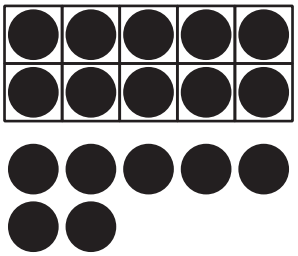

There are _____ dots.

6.

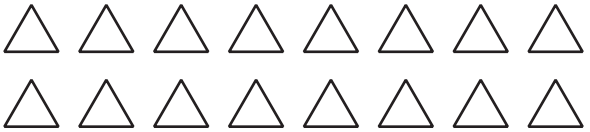

There are _____ triangles.

2 Color to Match Expressions

Student Task Statement

1.

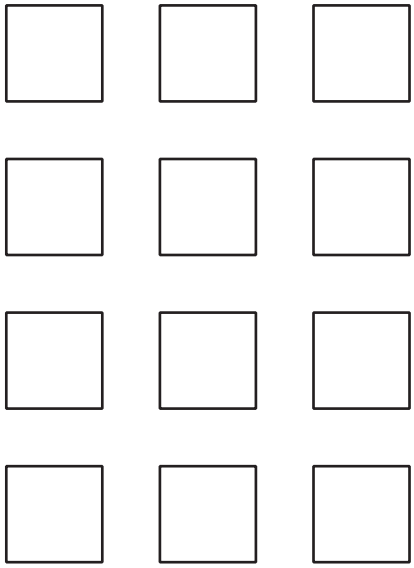

Color the squares to show $10 + 2$.

$10 + 2 =$ _____

2.

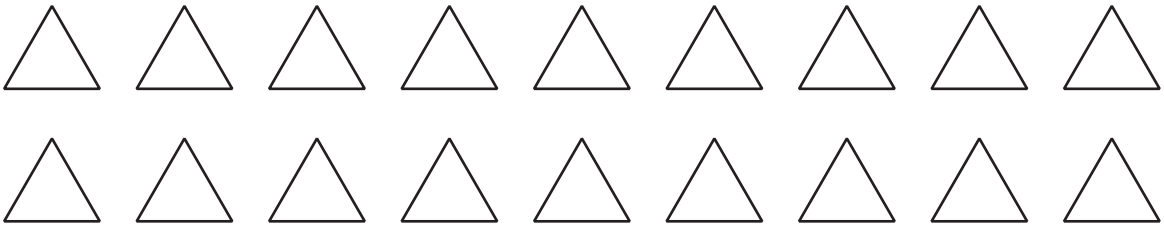

Color the triangles to show $10 + 8$.

$10 + 8 =$ _____

3.

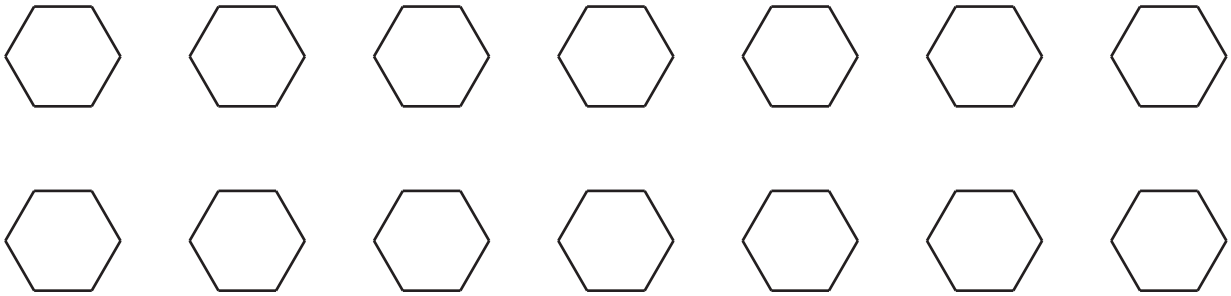

Color the hexagons to show $10 + 4$.

$10 + 4 =$ _____

4.

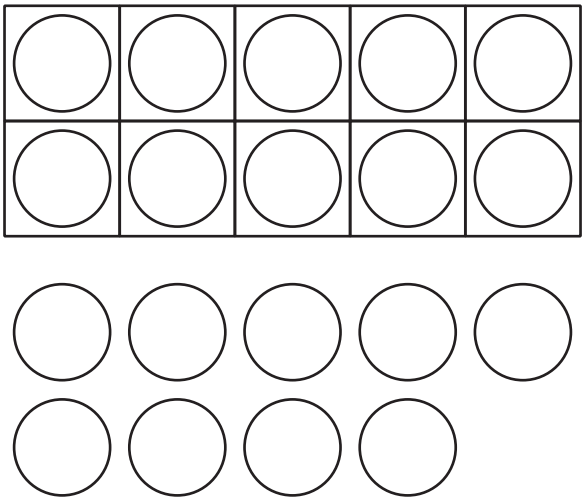

Color the circles to show $10 + 9$.

$10 + 9 =$ _____

3 Centers: Choice Time

Student Task Statement

Choose a center.

Find the Value of the Expressions

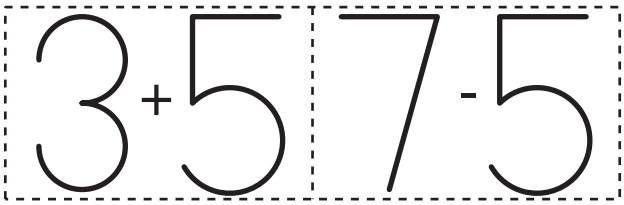

Make or Break Apart Numbers

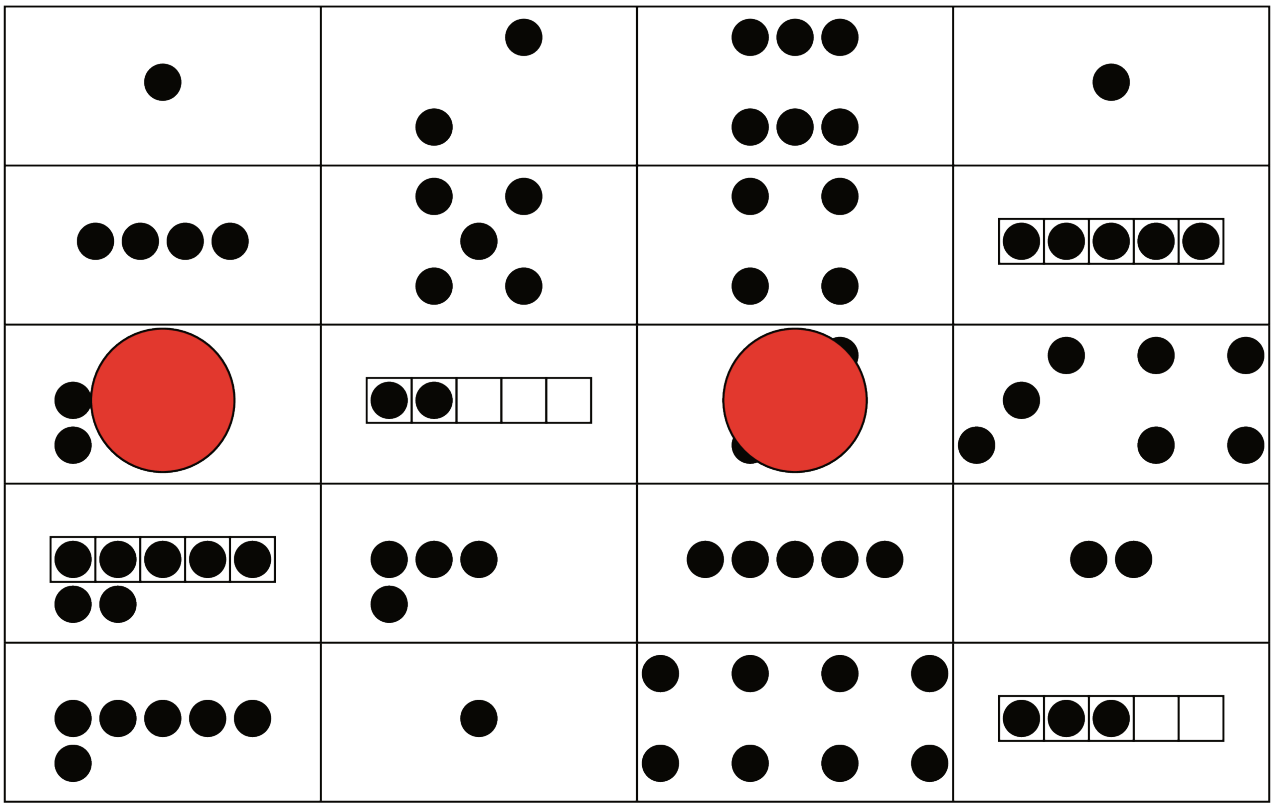

Bingo

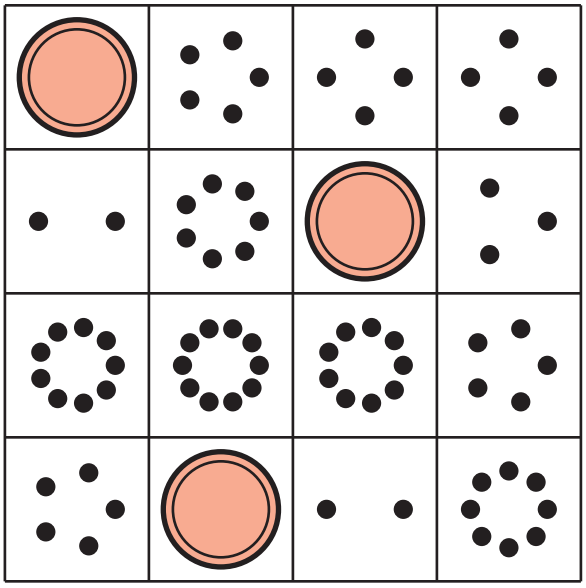