Unit 7, Lesson 6

# Rectangles and Squares

Let's explore what makes a shape a rectangle or a square.

Warm-up

## Number Talk: Some Sums

Find the value of each expression mentally.

- $57 + 10$
- $57 + 11$
- $57 + 21$
- $57 + 42$

Activity 1

## Rectangles and Squares

1.

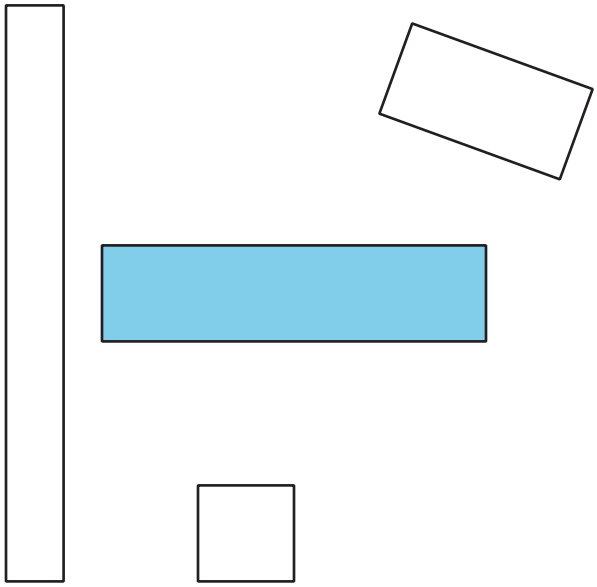

These are rectangles.

What is the same about all these rectangles?

2.

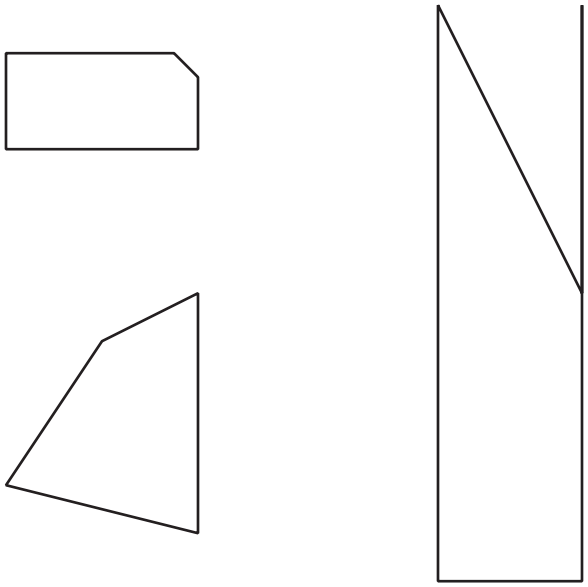

These are *not* rectangles.

What makes these shapes different from the rectangles?

3.

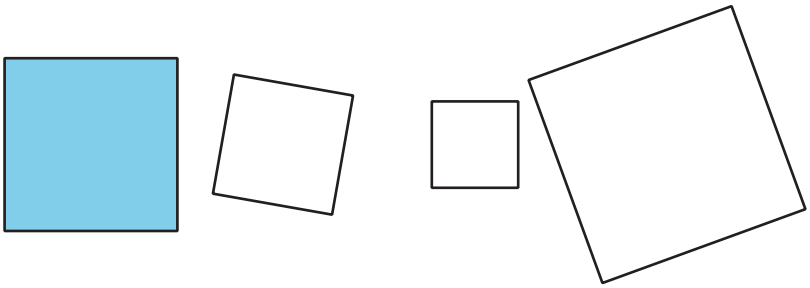

These are squares.

What is the same about all these squares?

 CC BY NC 2024
Illustrative Mathematics® 

4.

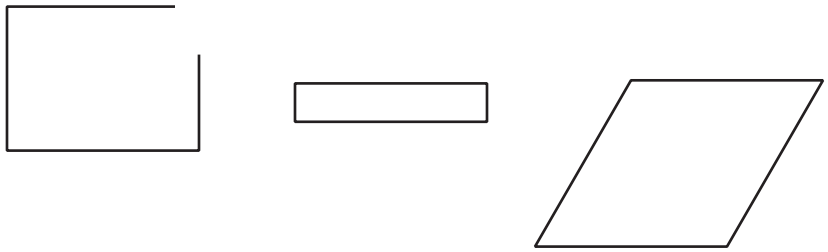

These are *not* squares.

What makes these shapes different from the squares?

 CC BY NC 2024
Illustrative Mathematics® 

Activity 2

## Draw Rectangles and Squares

1.

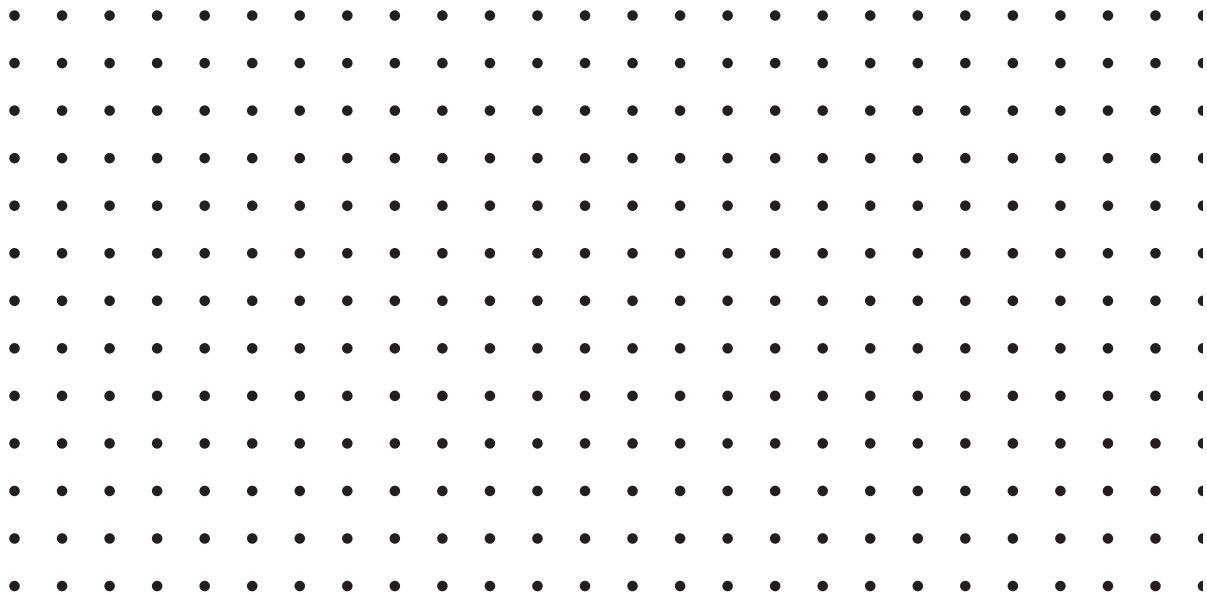

Draw 5 rectangles.

How do you know these are rectangles?

_____

_____

2.

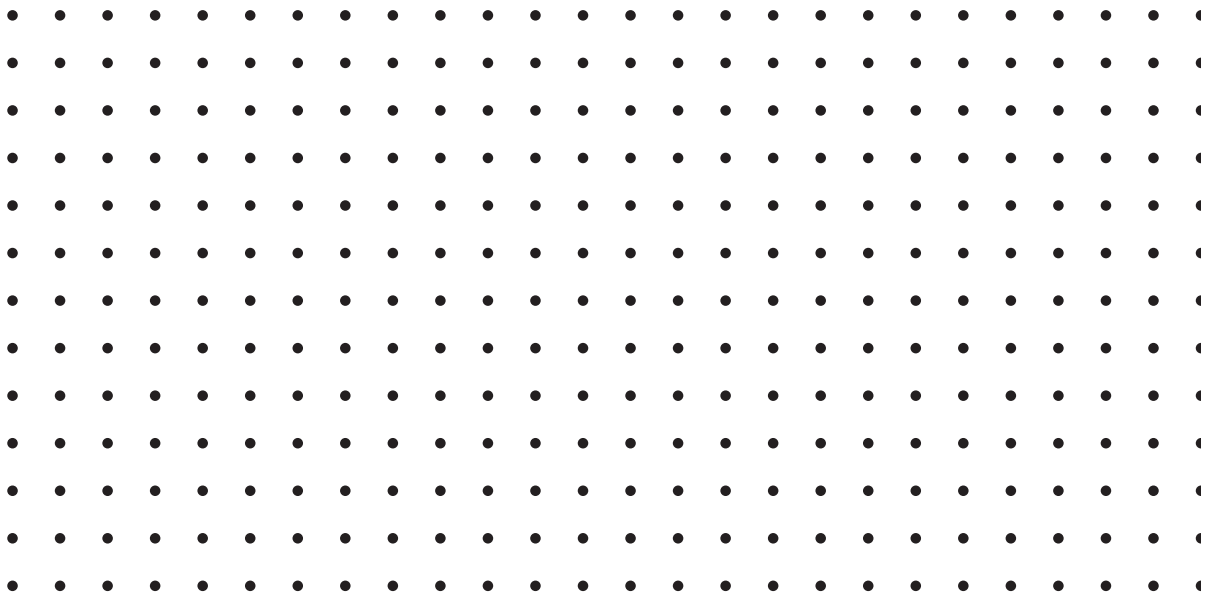

Draw 3 shapes that are *not* rectangles.

How do you know these are *not* rectangles?

 CC BY NC 2024
Illustrative Mathematics® 

3.

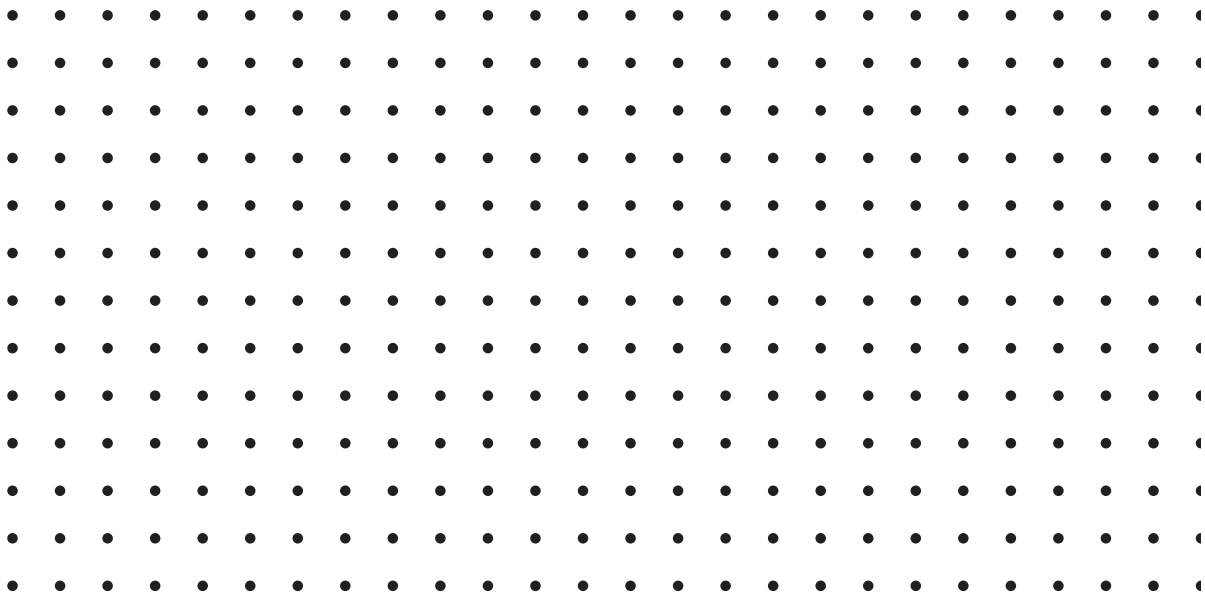

Draw 5 squares.

How do you know these are squares?

 CC BY NC 2024
Illustrative Mathematics® 

4.

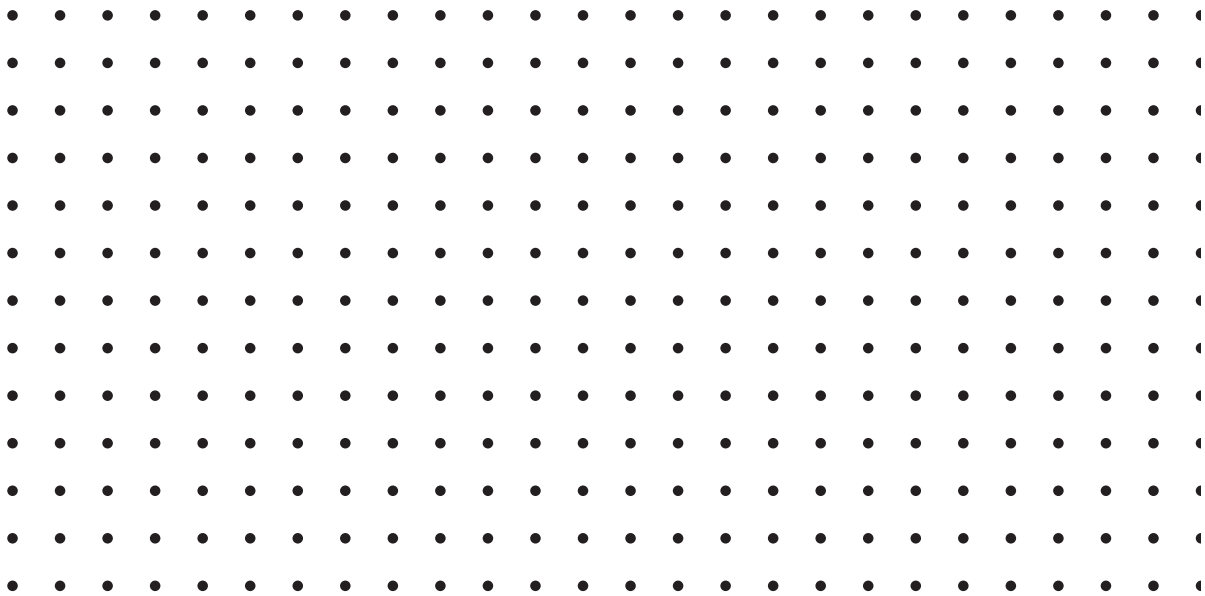

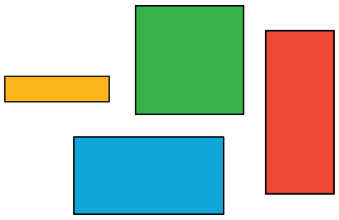

Draw 3 shapes that are *not* squares.

How do you know these are *not* squares?