Unit 7, Lesson 8

Compose Tens and Hundreds to Add

Let's compose tens and hundreds to add.

Warm-up

How Many Do You See: Too Many Tens

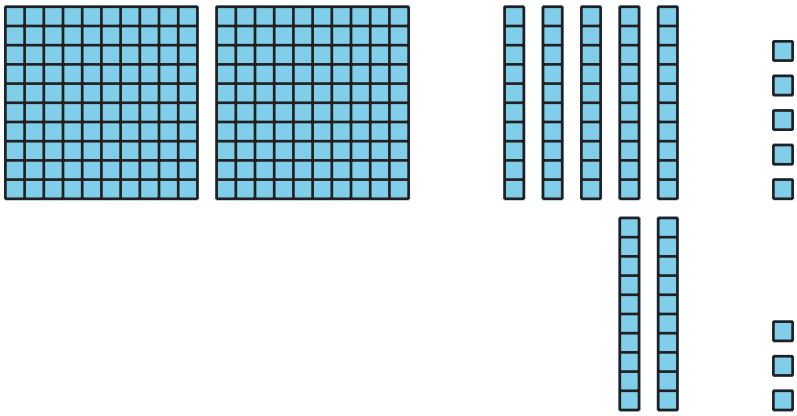

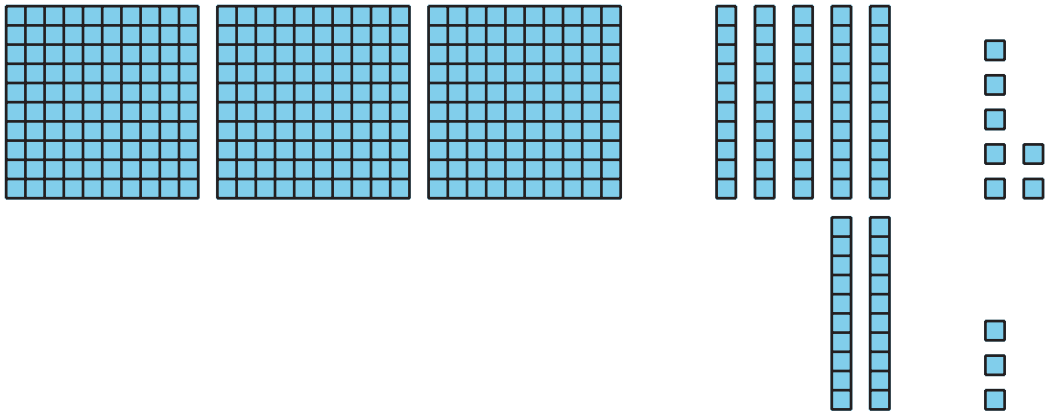

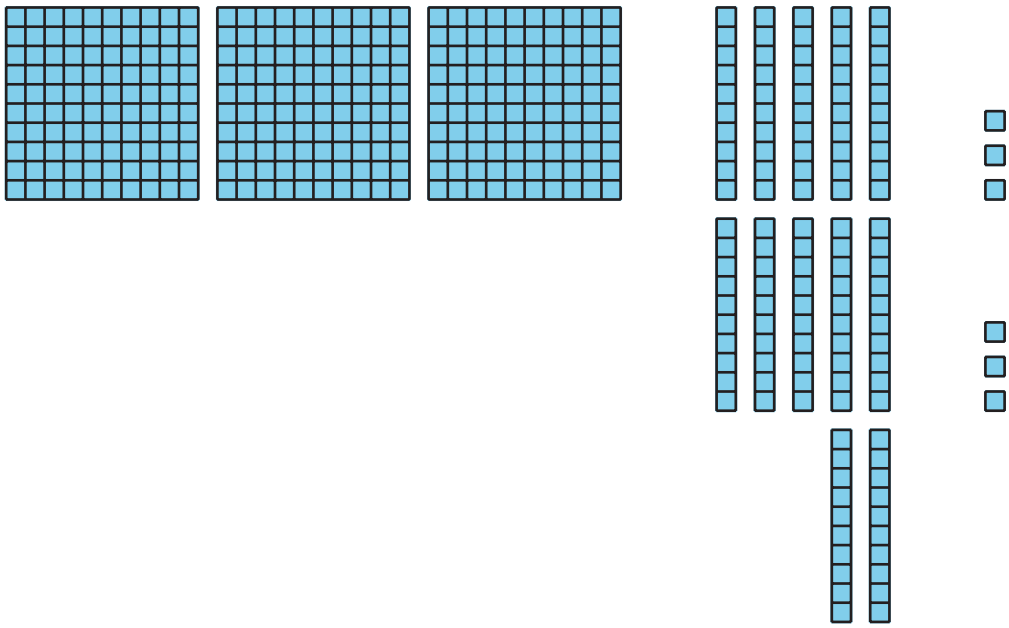

How many do you see? How do you see them?

Activity 1

Compare the Sums

Find the value of each sum. Show your thinking, using objects, drawings, numbers, or words.

1. $273 + 18$

2. $273 + 81$

3. $273 + 88$

4.

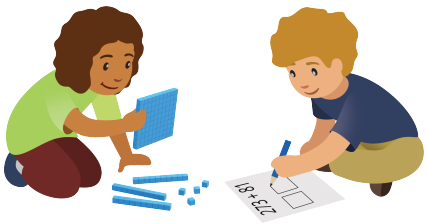

How are the sums alike? How are they different?

Activity 2

Different Ways to Show Your Thinking

1. Priya and Lin find the value of $358 + 67$.

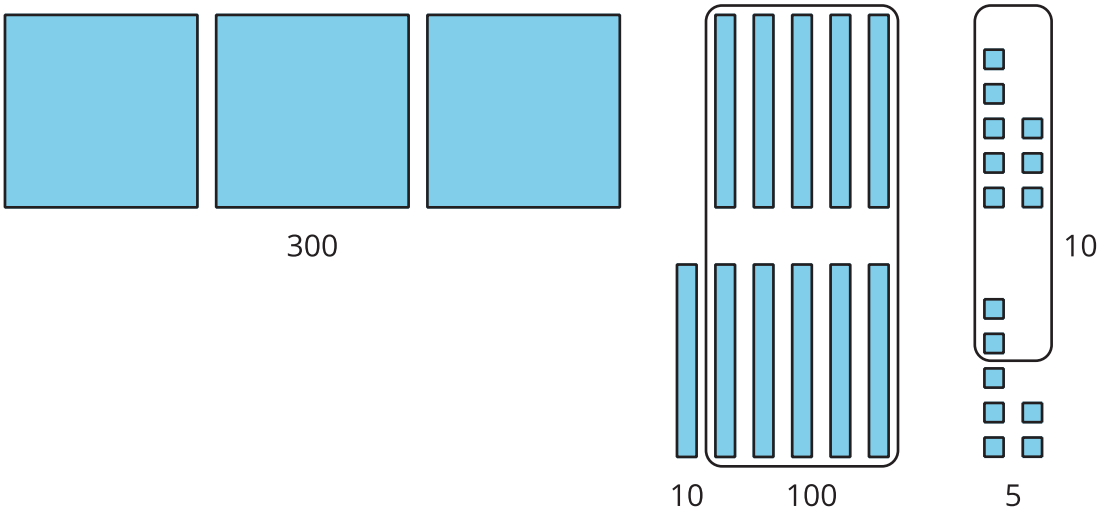

Priya's work

300 + 100 + 10 + 10 + 5
400 + 20 + 5 = 425

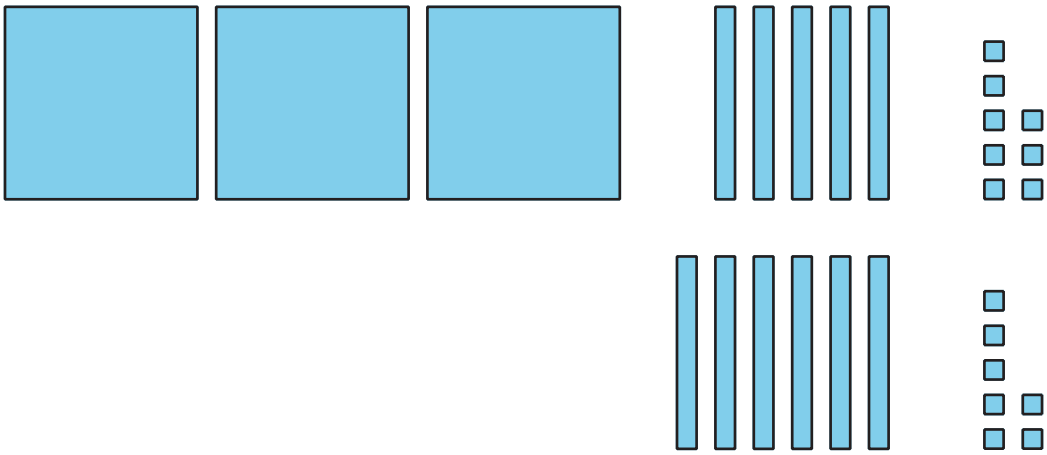

Lin’s work

3 hundreds + 11 tens + 15 ones
11 tens = 110
15 ones = 15
300 + 110 + 15 = 425

How are Priya’s and Lin’s work alike? How are they different? Explain your reasoning.

2. Find the value of $546 + 86$.

   Show your thinking, using objects, drawings, numbers, or words.

 CC BY NC 2024
Illustrative Mathematics®