Section A: Practice Problems

1. **Pre-unit**

Name each shape.

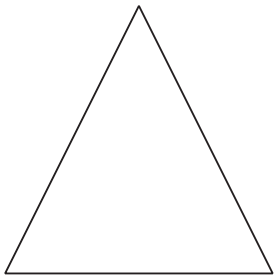

_____

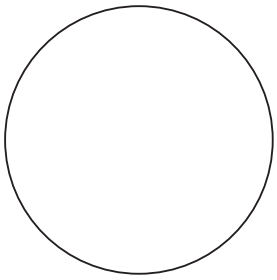

_____

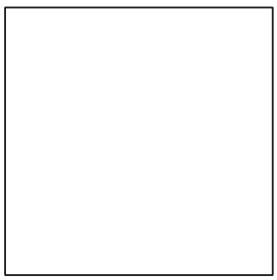

_____

CC BY 2021 Illustrative Mathematics®

2.

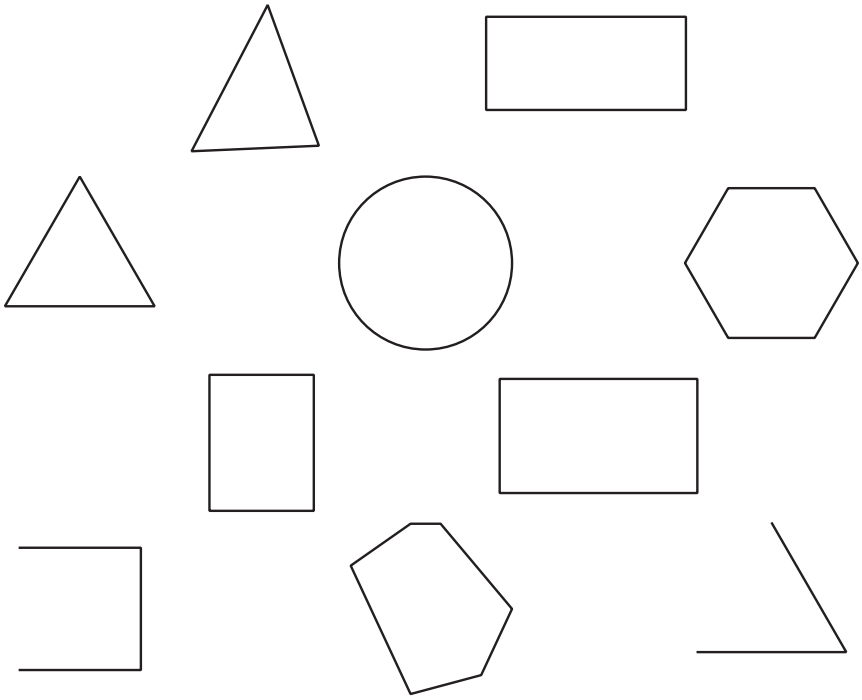

Pre-unit

Color in all of the triangles.
Cross out all of the rectangles.

3.

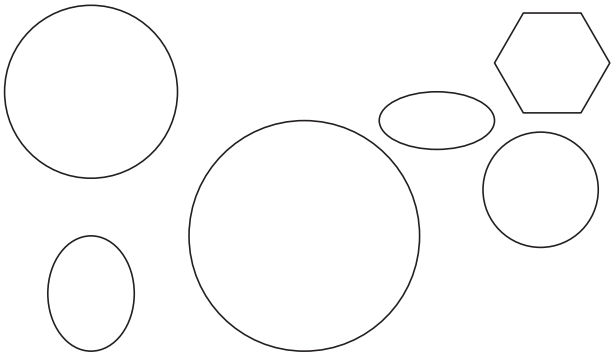

Pre-unit

Cross out all of the circles.

CC BY 2021 Illustrative Mathematics®

4. Jada felt a shape in a bag.
   She felt a point and a curve.
   Circle the shape that could be in the bag.

A.

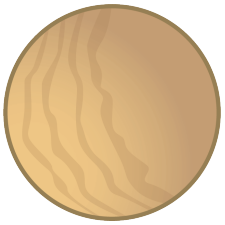

B.

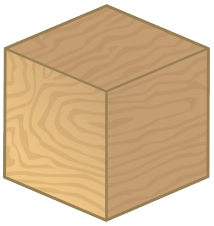

C.

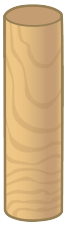

D.

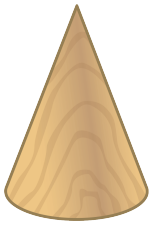

(From Unit 7, Lesson 1.)

CC BY 2021 Illustrative Mathematics®

5.

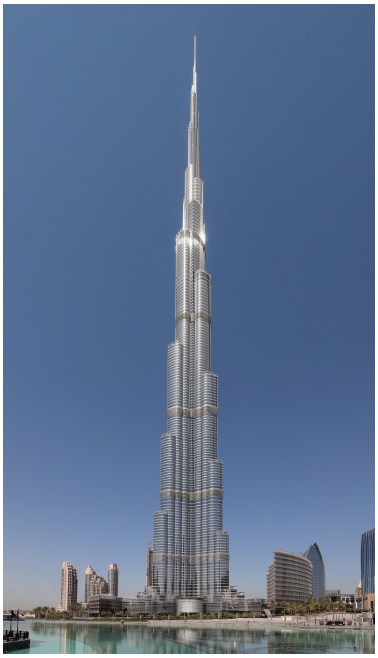

This is the tallest skyscraper in the world.

   Use the blocks to build a shape that looks like the skyscraper.

(From Unit 7, Lesson 2.)

CC BY 2021 Illustrative Mathematics®

6. Here is how Diego sorted some shape cards.

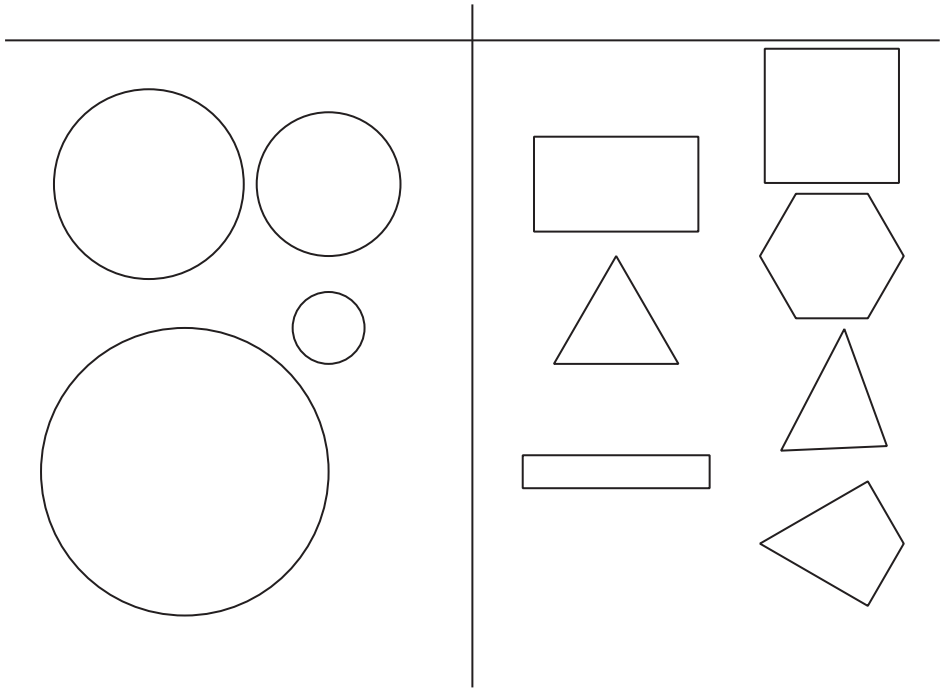

Draw each shape where it belongs on Diego's chart.

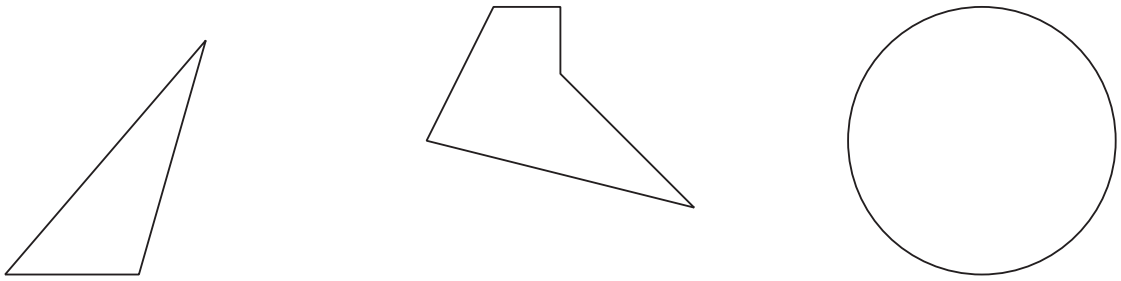

(From Unit 7, Lesson 3.)

CC BY 2021 Illustrative Mathematics®

7.

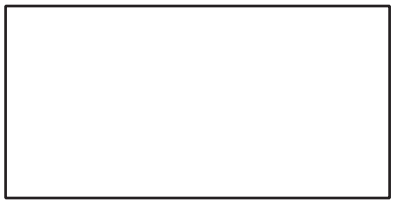

Here is a shape.

a.

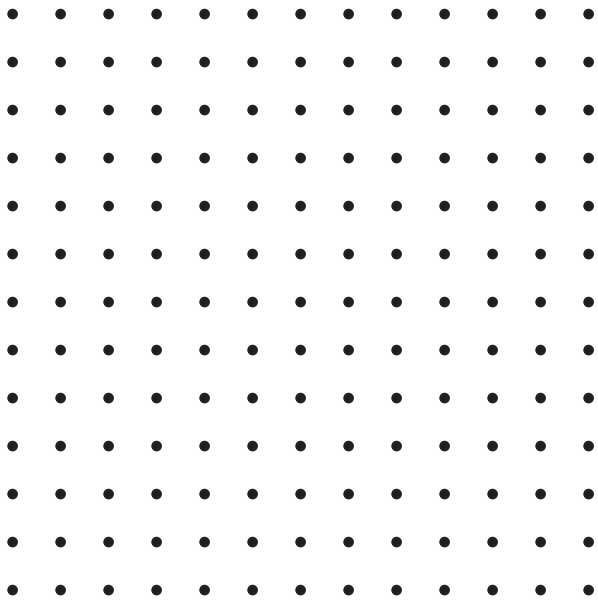

Draw the shape on dot paper.

b. Describe the shape.

_____

_____

(From Unit 7, Lesson 4.)

CC BY 2021 Illustrative Mathematics®

8.

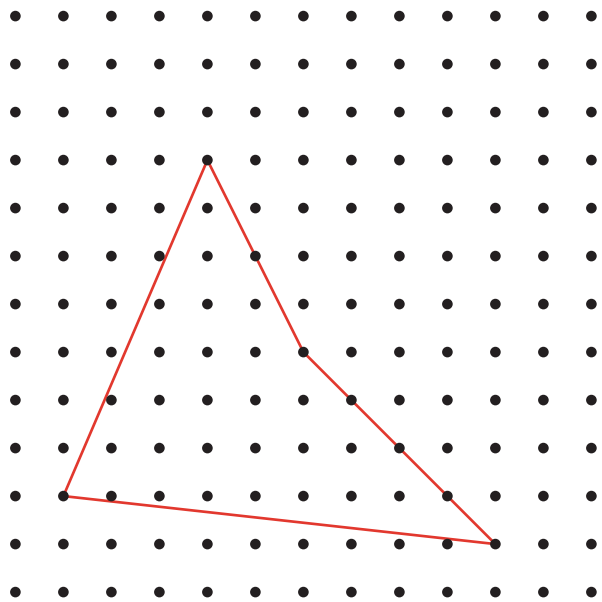

Is this shape a triangle? Why or why not?

(From Unit 7, Lesson 5.)

CC BY 2021 Illustrative Mathematics®

9. a.

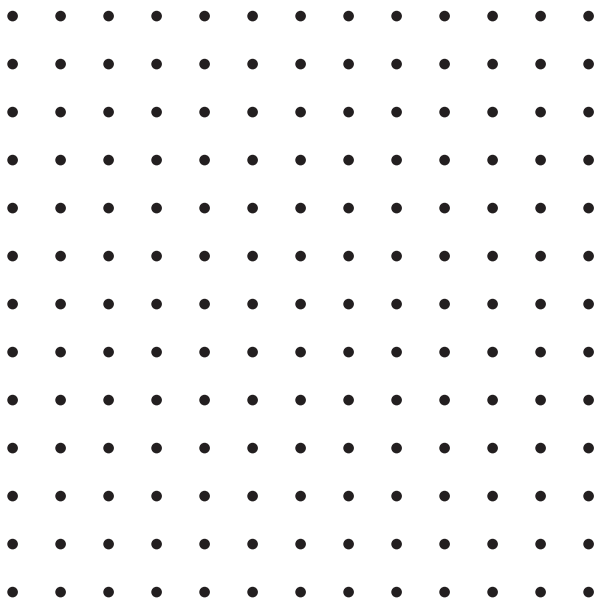

Draw 2 different rectangles and 2 different squares.

b. How are the shapes the same? How are they different?

(From Unit 7, Lesson 6.)

CC BY 2021 Illustrative Mathematics®

10.

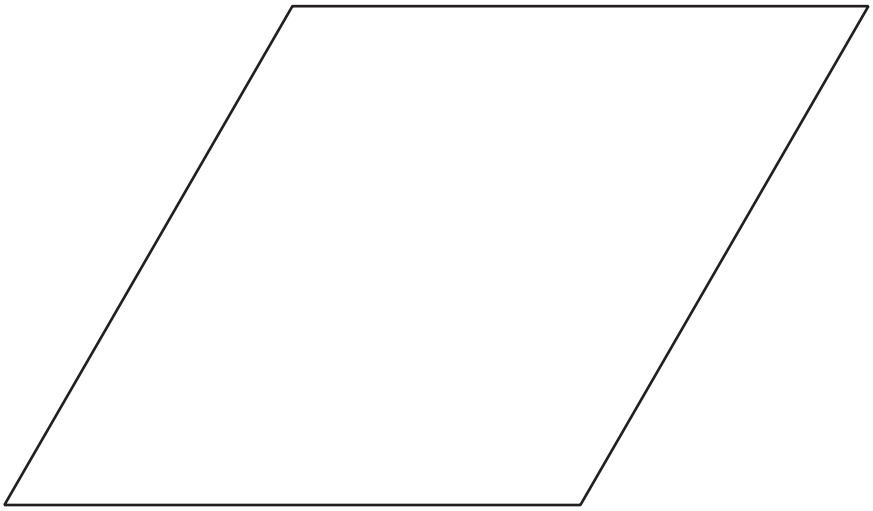

a. Use pattern blocks to fill the outline in different ways.

b. Write the number of pattern blocks you used for each way.

(From Unit 7, Lesson 7.)

11. **Exploration**

a. Choose an object in the classroom or outside and use the geoblocks to build the object.

b. Share your object with a partner and try to guess what your partner built.

CC BY 2021 Illustrative Mathematics®

12. **Exploration**

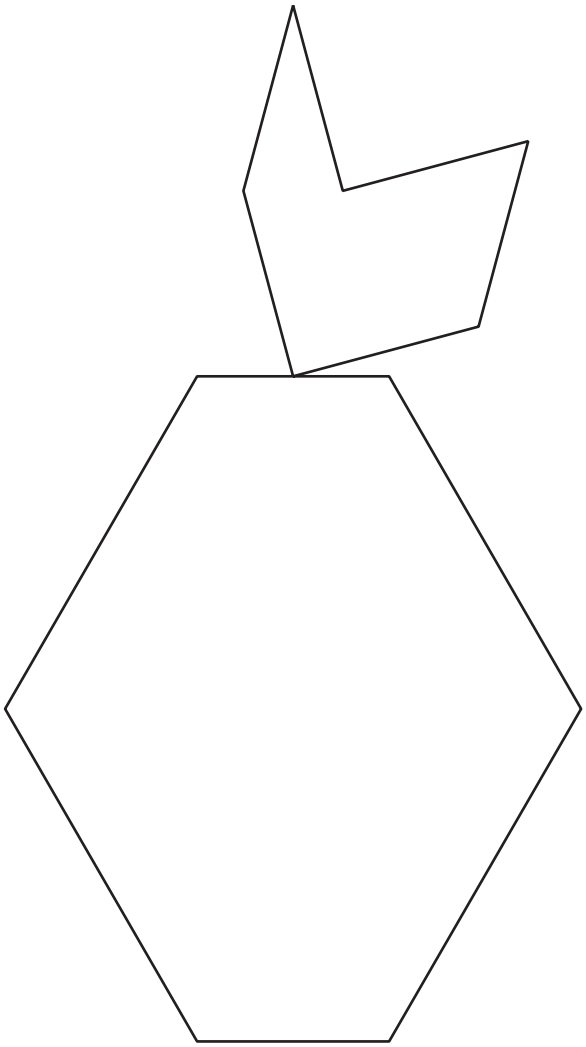

a. What is the smallest number of pattern blocks you can use to fill in the puzzle?

b. What is the largest number of pattern blocks you can use to fill in the puzzle?

c. Can you fill in the puzzle using exactly 12 pattern blocks?

CC BY 2021 Illustrative Mathematics®