Lesson 2: Count 2 Groups of Images

- Let's find out how many things there are in two groups.

CC BY 2021 Illustrative Mathematics®

CC BY 2021 Illustrative Mathematics®

2.1: Put Together Dots on 5-Frames

There are _____ dots.

There are _____ dots.

There are _____ dots.

There are _____ dots.

There are _____ dots.

CC BY 2021 Illustrative Mathematics®

CC BY 2021 Illustrative Mathematics®

2.2: How Many Apples?

1.

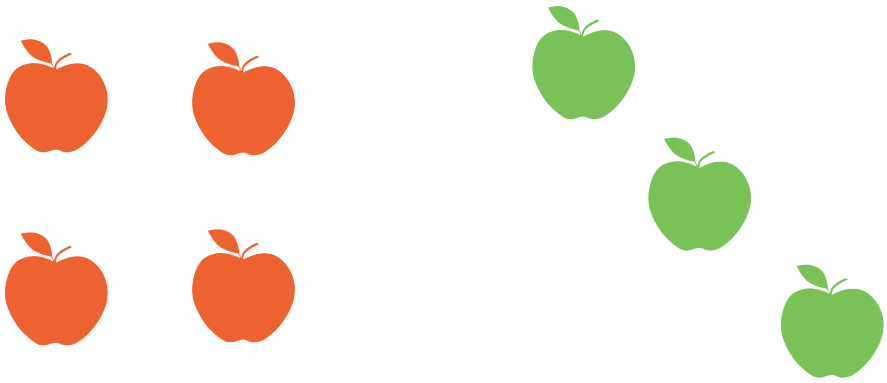

_____

There are _____ apples.

2.

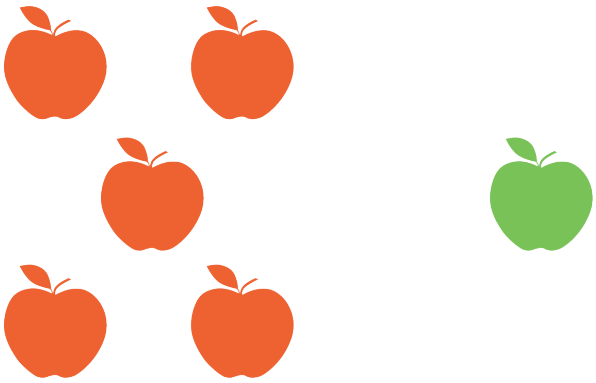

_____

There are _____ apples.

CC BY 2021 Illustrative Mathematics®

CC BY 2021 Illustrative Mathematics®

3.

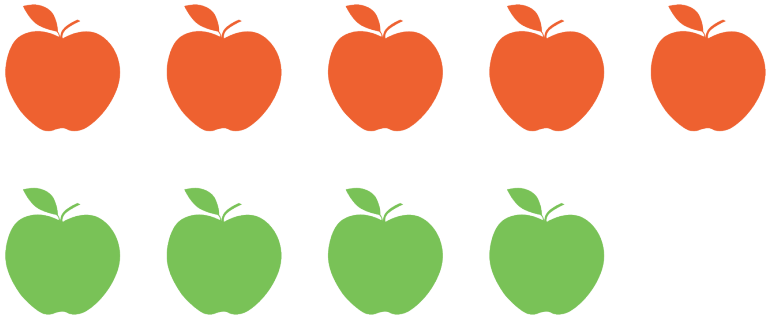

There are _____ apples.

4.

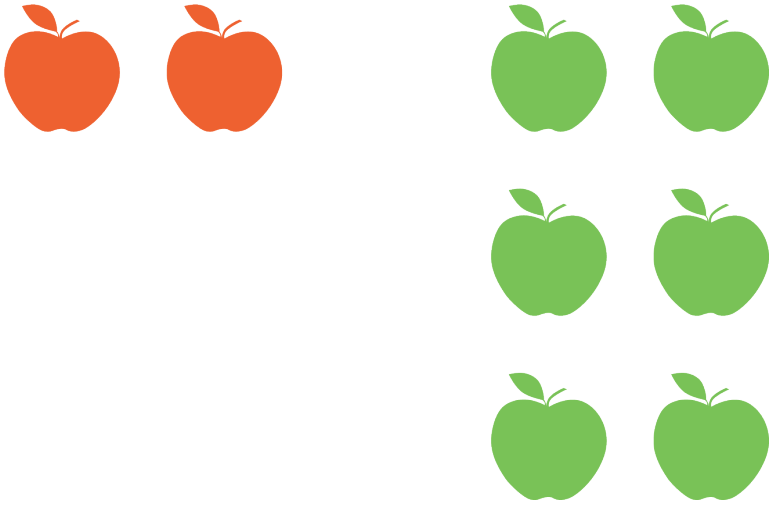

There are _____ apples.

CC BY 2021 Illustrative Mathematics®

CC BY 2021 Illustrative Mathematics®

2.3: Introduce Roll and Add, Dots

How many dots?

1. _____

2. _____

3. _____

4. _____

5. _____

CC BY 2021 Illustrative Mathematics®

CC BY 2021 Illustrative Mathematics®

Choose a center.

Roll and Add

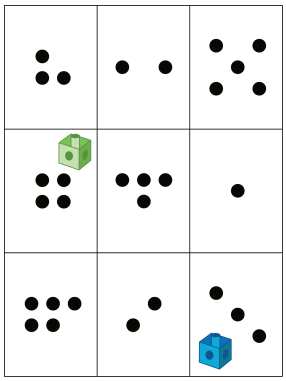

Math Libs

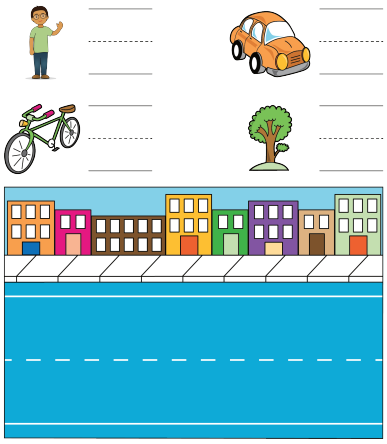

Match Mine

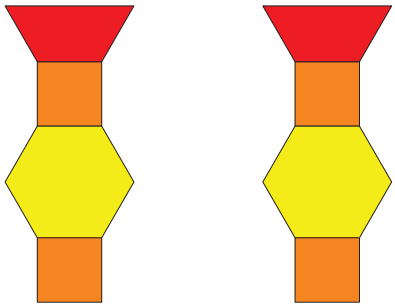

CC BY 2021 Illustrative Mathematics®

CC BY 2021 Illustrative Mathematics®