Use Square Tiles to Measure Area

Use square tiles to find the area of each shape. Be prepared to explain your reasoning.

1.

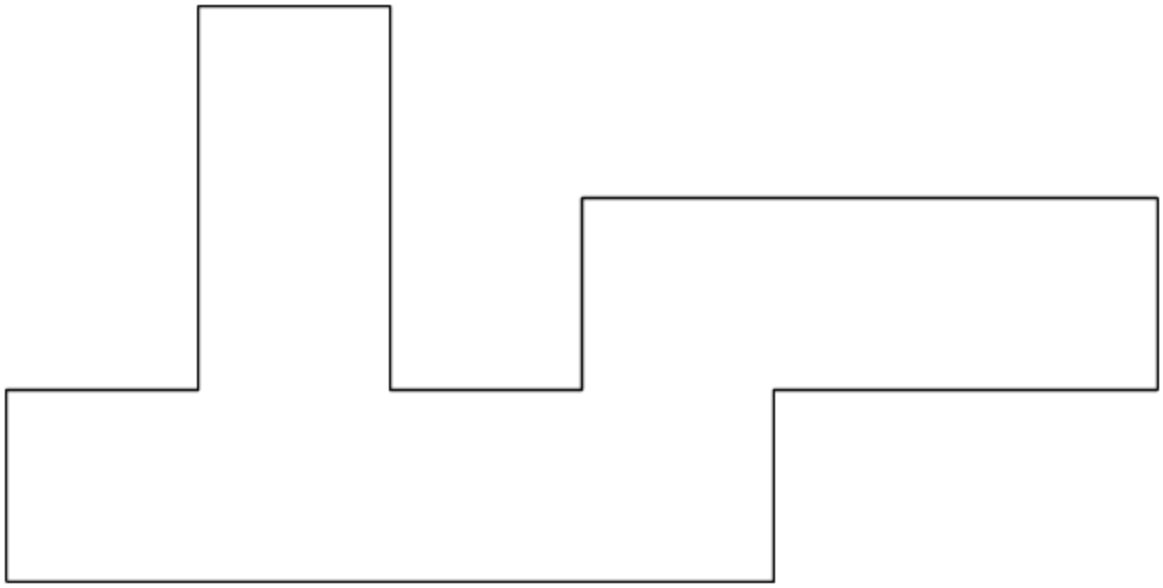

Use Square Tiles to Measure Area

2.

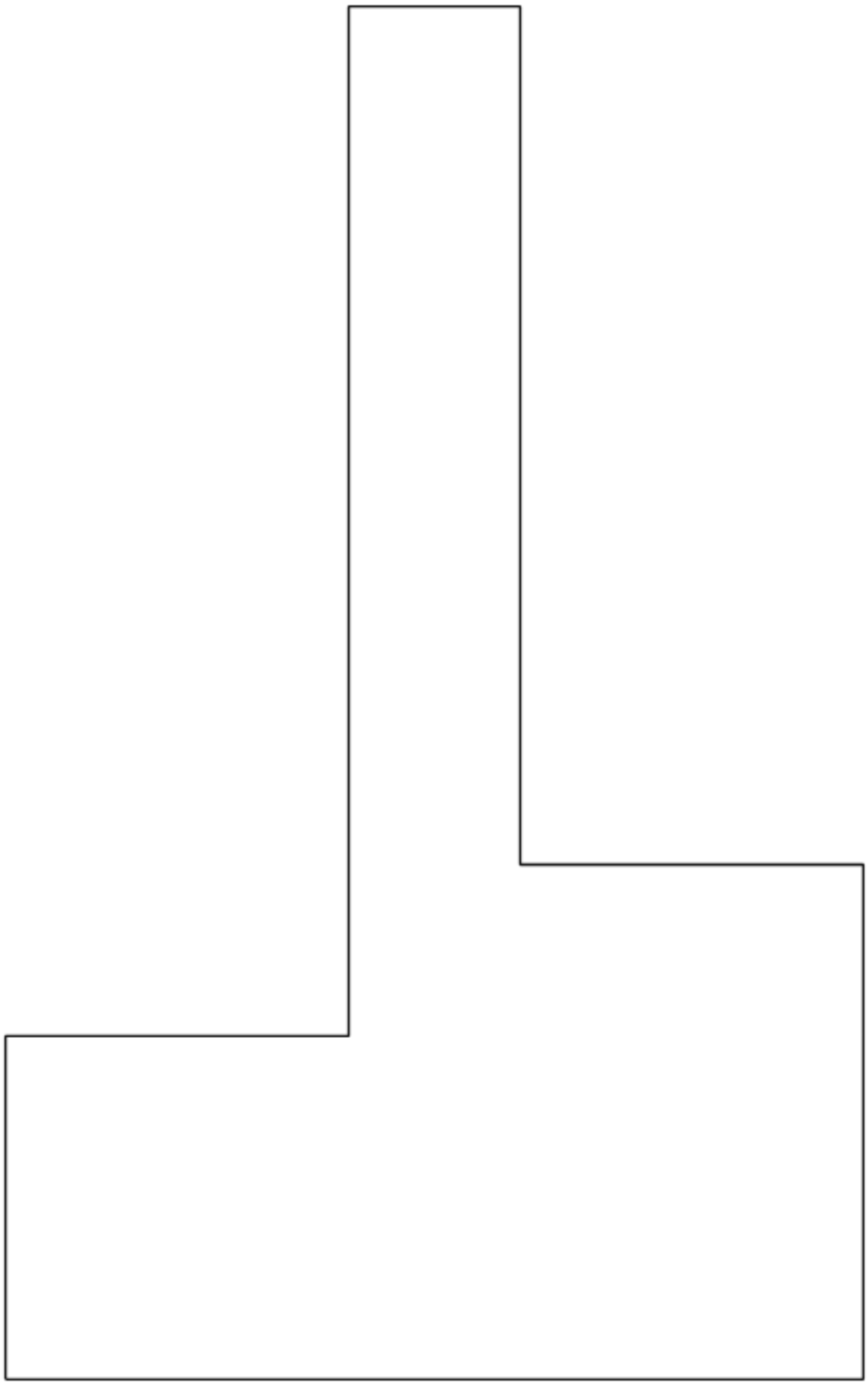

Use Square Tiles to Measure Area

3.

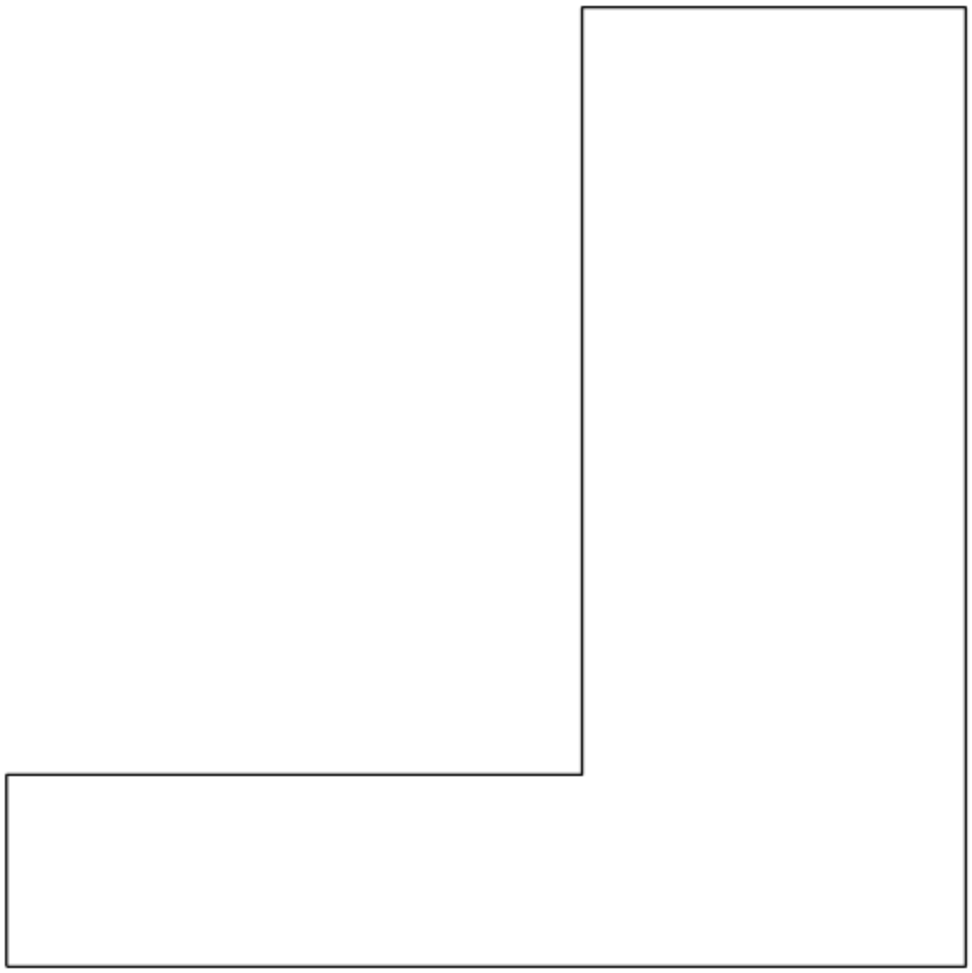

Use Square Tiles to Measure Area

4.

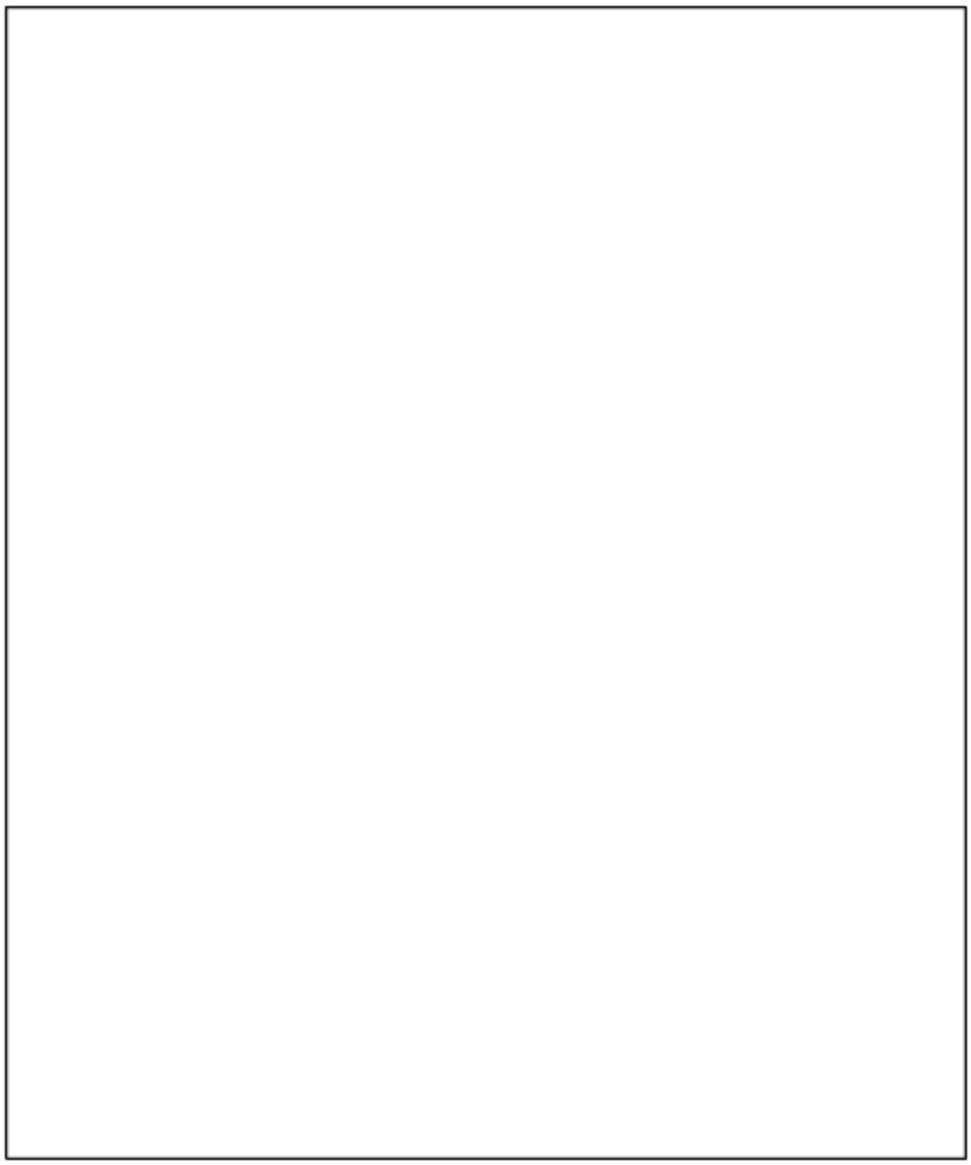

Use Square Tiles to Measure Area

5.

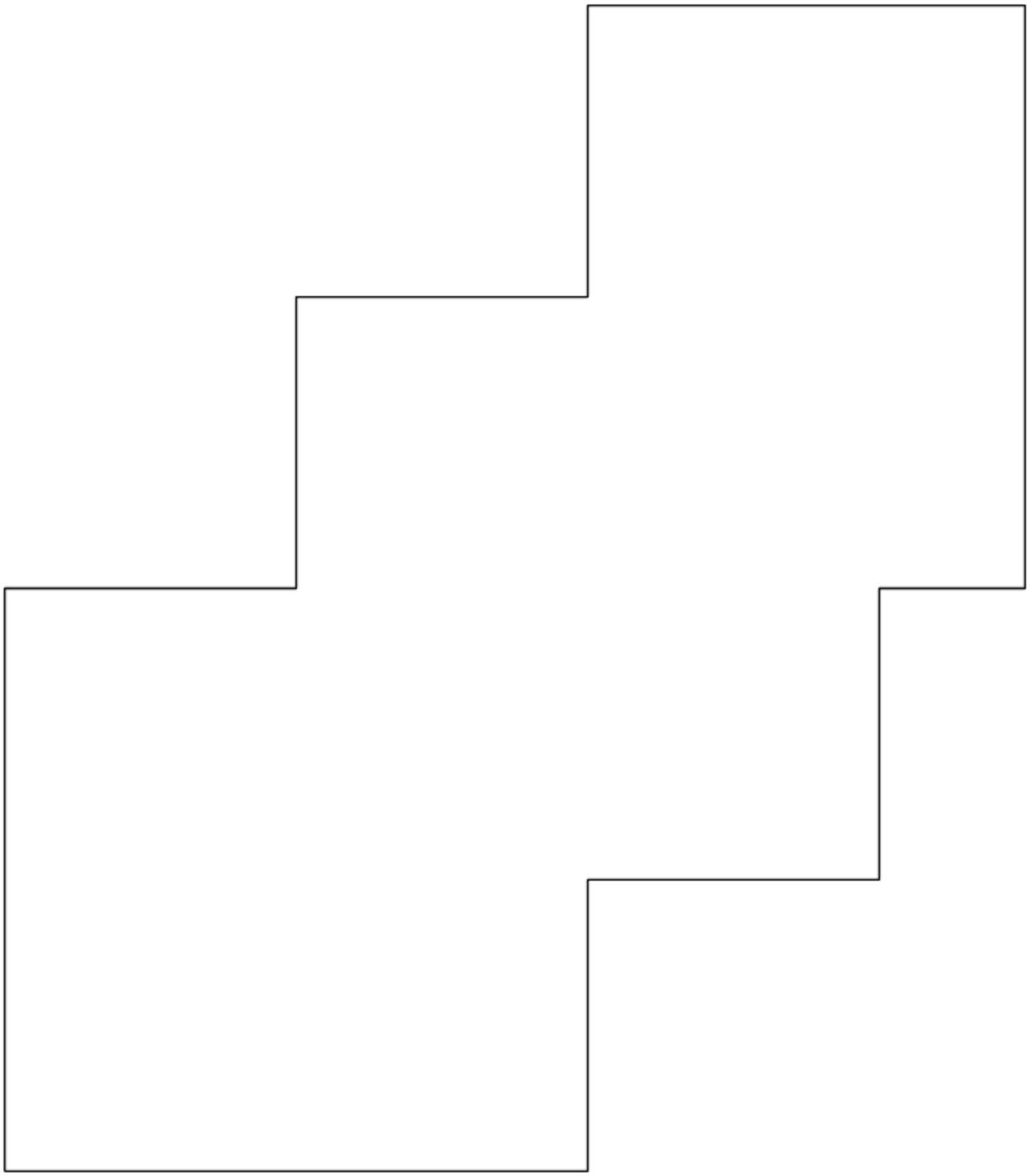

Use Square Tiles to Measure Area

6.

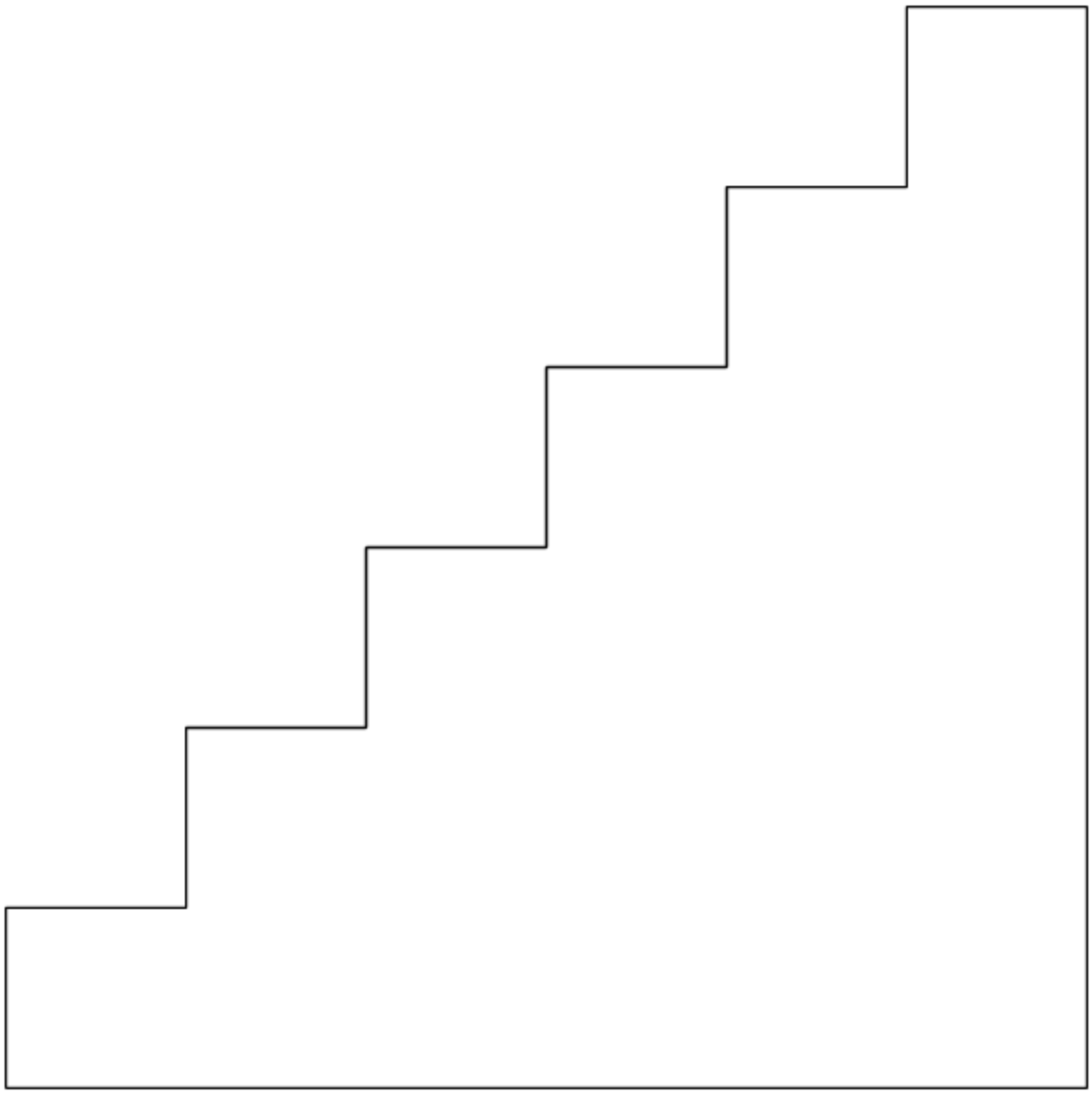