Lesson 14: Towers of 10

- Let’s figure out how many cubes are hidden.

Warm-up: What Do You Know About 10?

What do you know about 10?

CC BY 2021 Illustrative Mathematics®

CC BY 2021 Illustrative Mathematics®

14.2: How Many Cubes Are Hidden?

Han had a tower of 10 cubes.

He snapped it into 2 parts and hid 1 part behind his back.

He showed his partner 4 cubes.

How many cubes is Han hiding behind his back?

$10 =$ _____ $+$ _____

CC BY 2021 Illustrative Mathematics®

CC BY 2021 Illustrative Mathematics®

14.3: Centers: Choice Time

Choose a center.

What's Behind My Back?

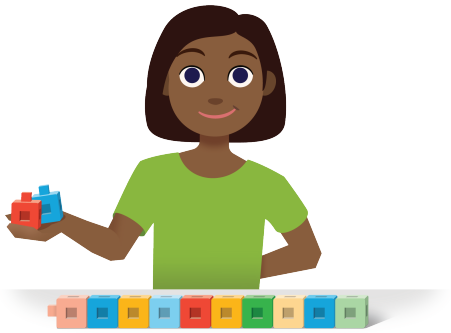

Math Fingers

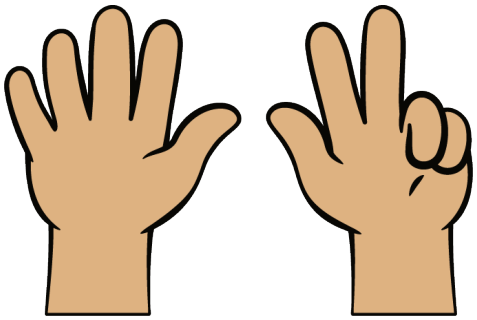

Shake and Spill

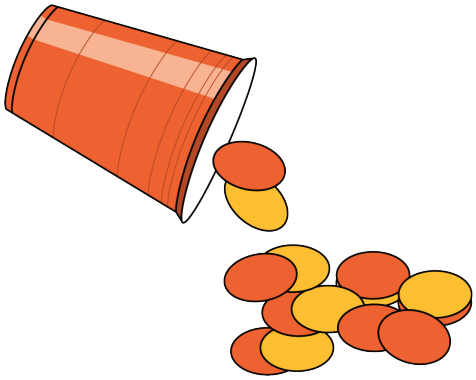

Counting Collections

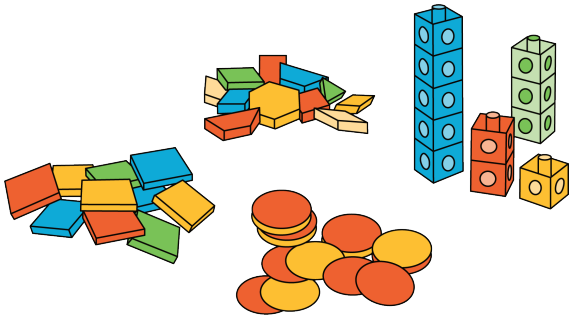

Roll and Add

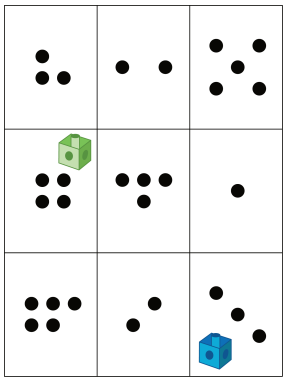

CC BY 2021 Illustrative Mathematics®

CC BY 2021 Illustrative Mathematics®

Section Summary

Section Summary
In this section, we found many different ways to make 10.

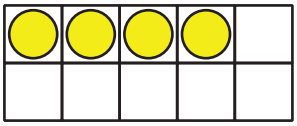

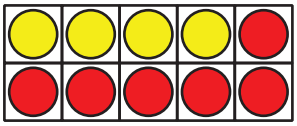

We used a 10-frame and our fingers to show numbers and figure out how many more are needed to make 10.

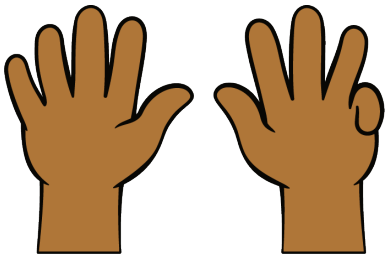

There are 4 counters.
We need 6 more counters to make 10.

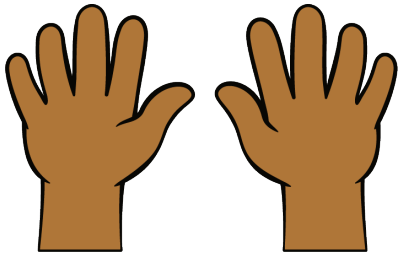

There are 9 fingers.
We need to put up 1 more finger to make 10.

We used equations to show different ways to make 10.

$$10 = 4 + 6$$

$$10 = 9 + 1$$

CC BY 2021 Illustrative Mathematics®

CC BY 2021 Illustrative Mathematics®