Section A: Practice Problems

1.

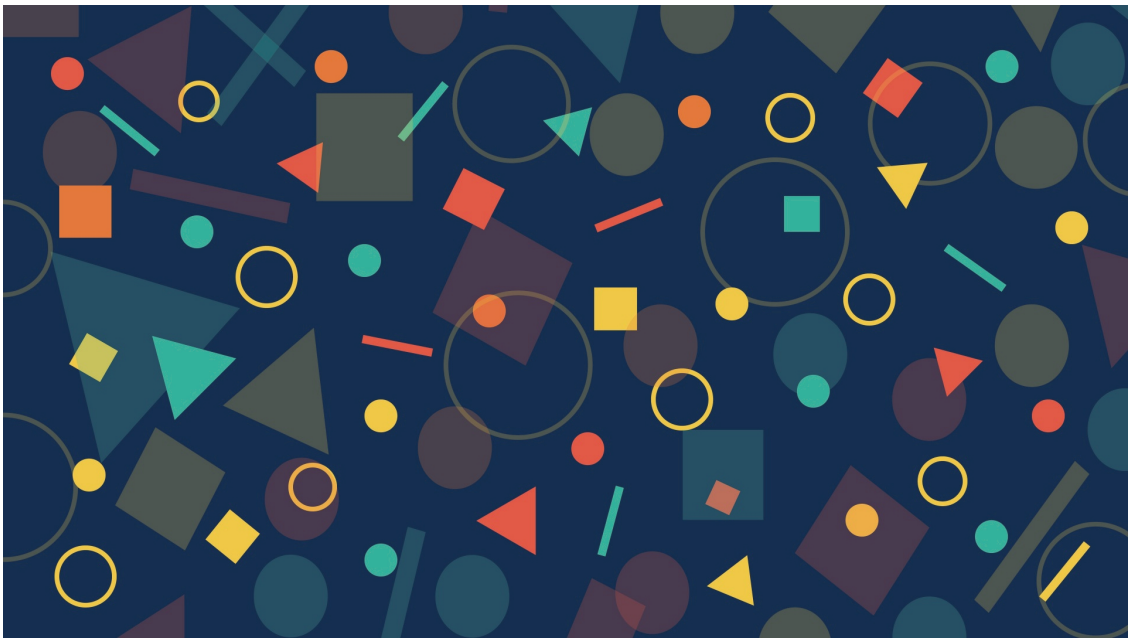

Describe some of the shapes you see in the picture.

(From Unit 3, Lesson 1.)

CC BY 2021 Illustrative Mathematics®

2. a.

Circle the shape that is the same as 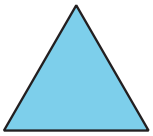

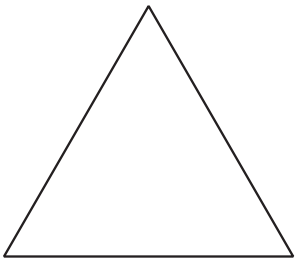

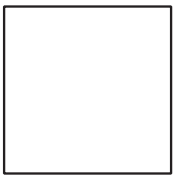

b.

Circle the shape that is the same as 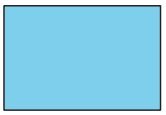

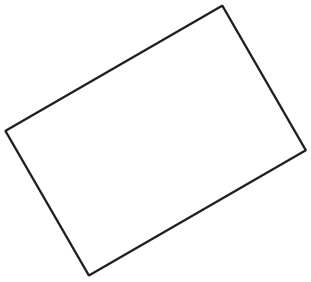

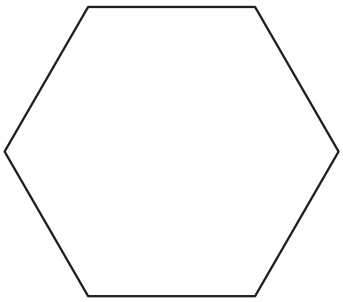

(From Unit 3, Lesson 2.)

CC BY 2021 Illustrative Mathematics®

3. How are the shapes alike?
   How are they different?

   a.

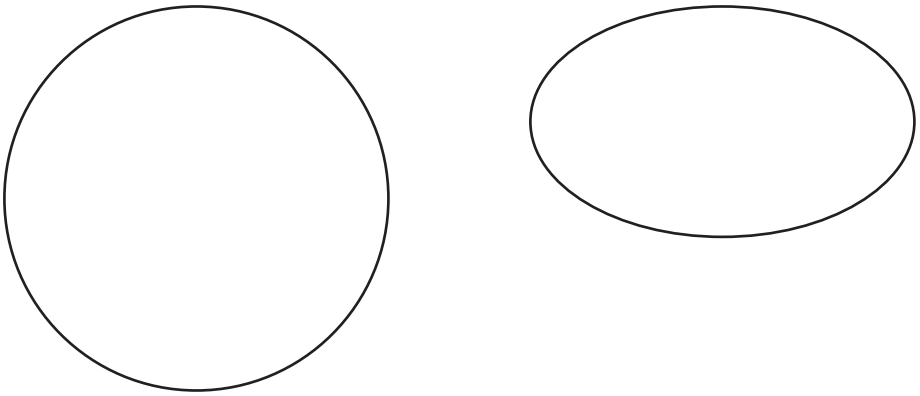

   b.

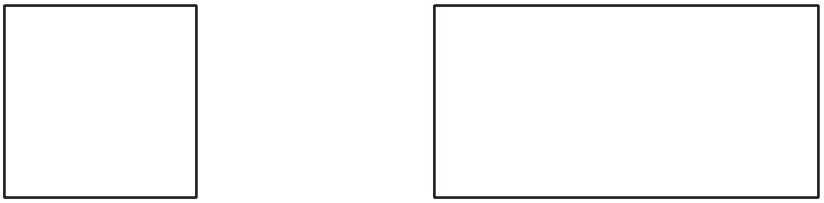

(From Unit 3, Lesson 3.)

CC BY 2021 Illustrative Mathematics®

4.

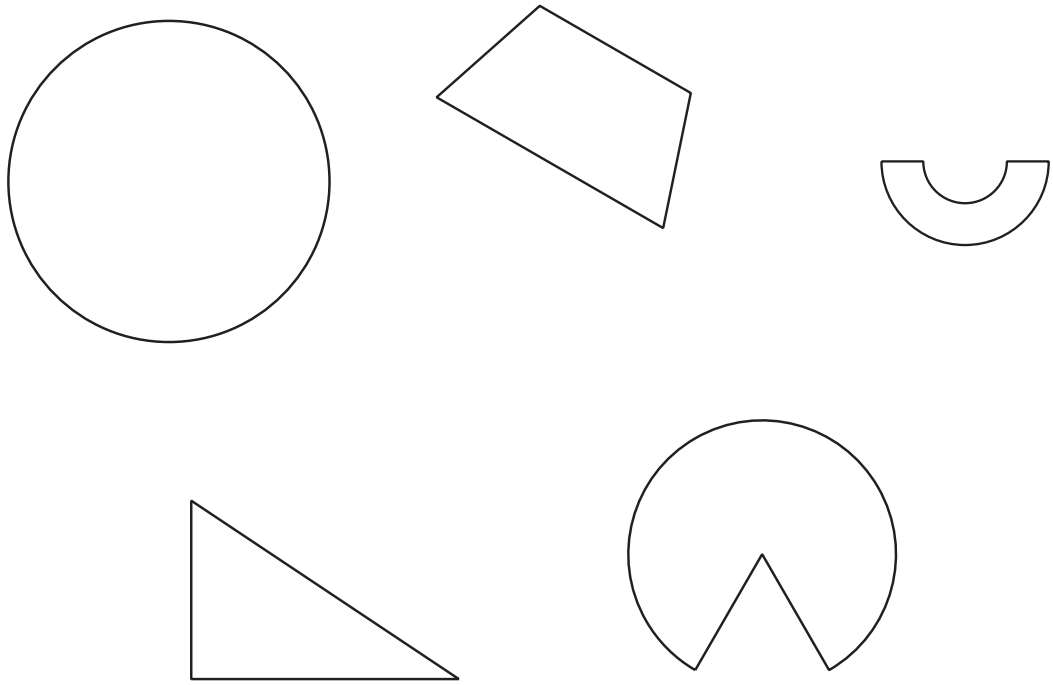

Circle the shapes that have curved sides.

(From Unit 3, Lesson 4.)

CC BY 2021 Illustrative Mathematics®

5.

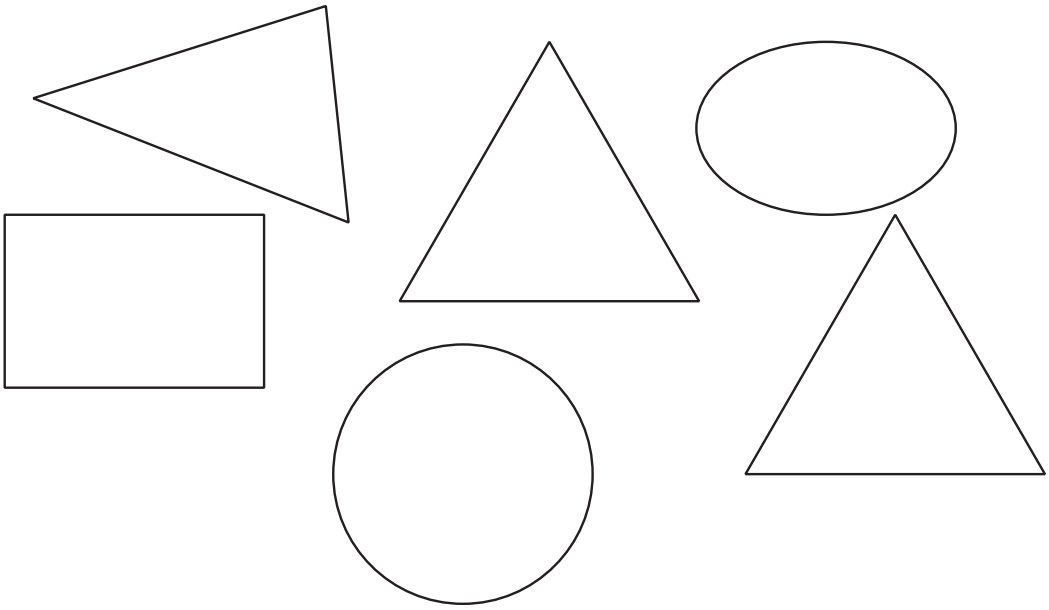

Color in the triangles.
   Cross out the shapes that are not triangles.

(From Unit 3, Lesson 5.)

6.

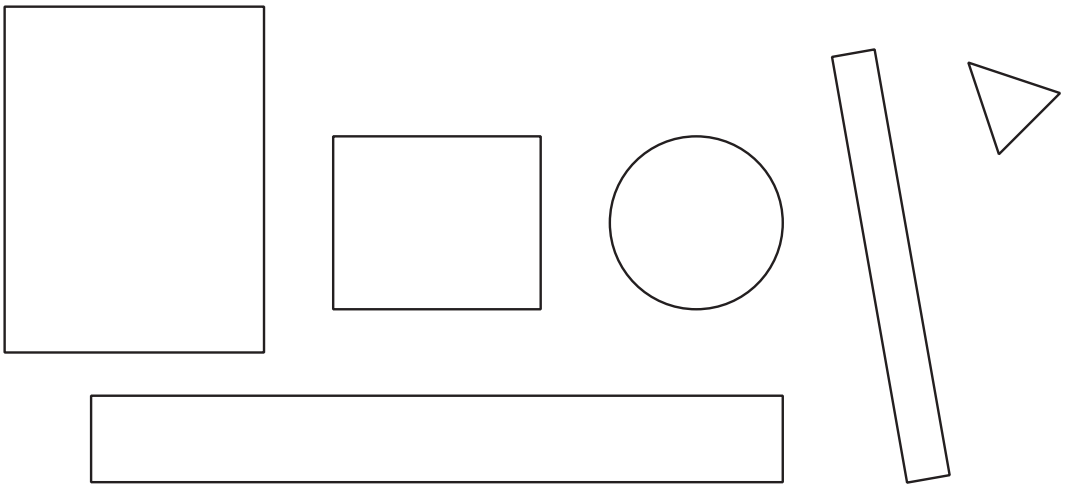

Color in the rectangles.
   Cross out the shapes that are not rectangles.

(From Unit 3, Lesson 6.)

CC BY 2021 Illustrative Mathematics®

7. Circle the rectangle that is longer.

a.

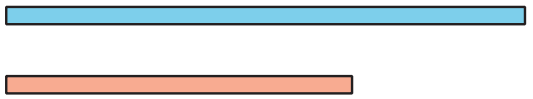

b.

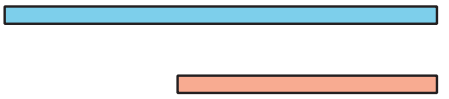

c.

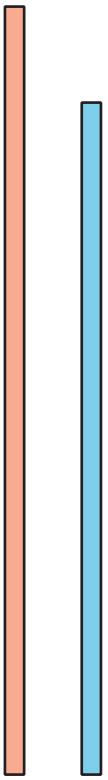

d.

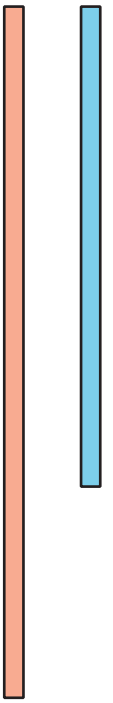

(From Unit 3, Lesson 7.)

CC BY 2021 Illustrative Mathematics®

8. a.

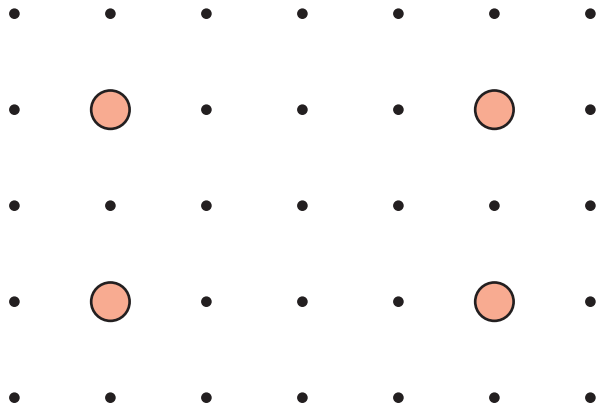

Connect the dots.
What shape did you draw?

b.

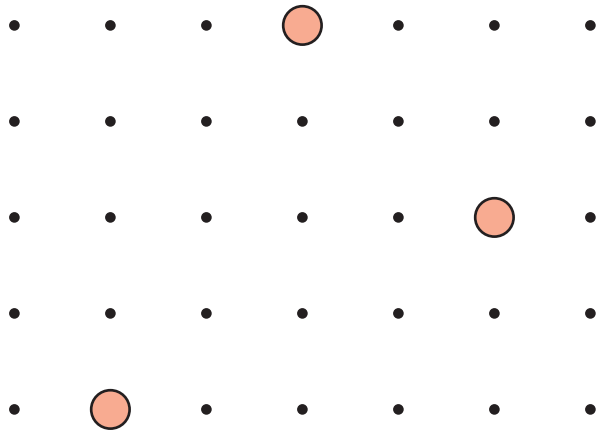

Connect the dots.
What shape did you draw?

CC BY 2021 Illustrative Mathematics®

c.

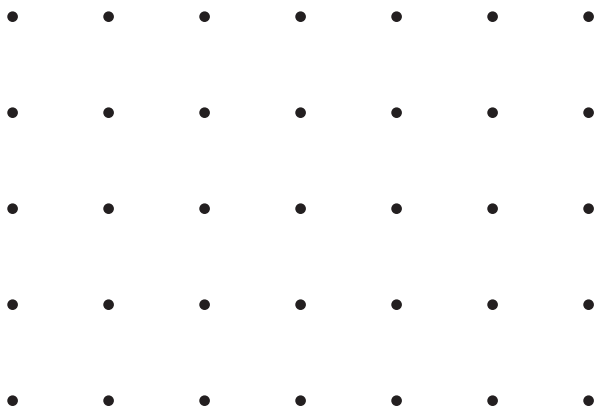

Draw a shape with 4 sides and 4 corners on the dot paper

(From Unit 3, Lesson 8.)

CC BY 2021 Illustrative Mathematics®

9.

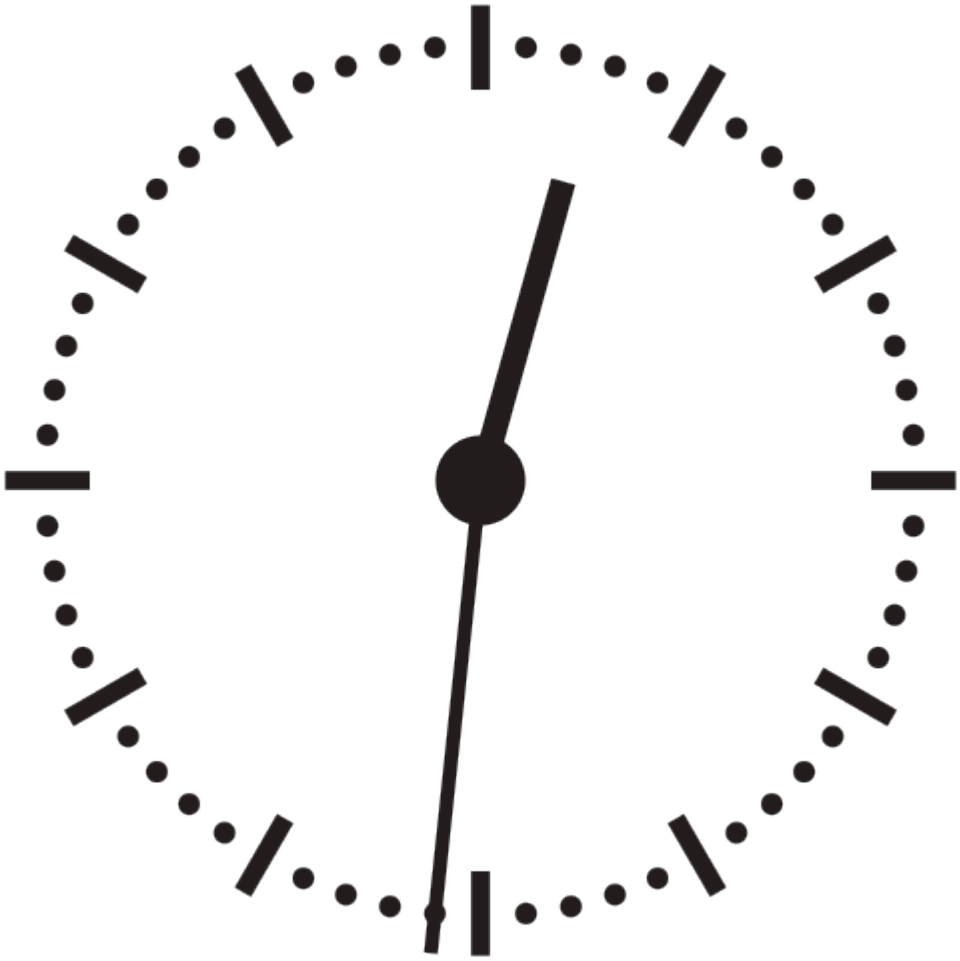

What shapes do you see in this picture?

(From Unit 3, Lesson 9.)

CC BY 2021 Illustrative Mathematics®

10.

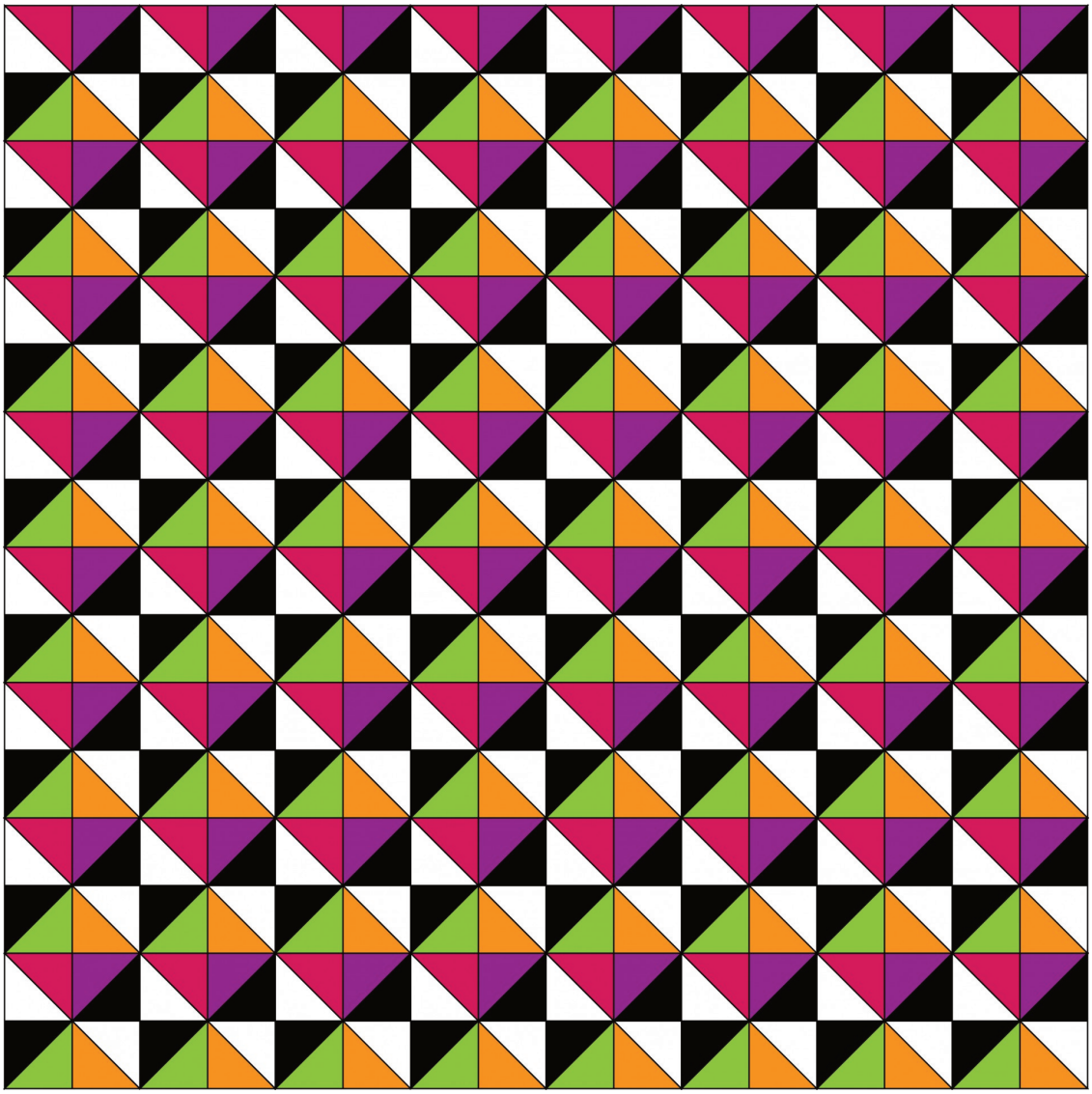

Exploration

a. Where do you see triangles in this picture?

b. Where do you see rectangles in this picture?

CC BY 2021 Illustrative Mathematics®

11. **Exploration**

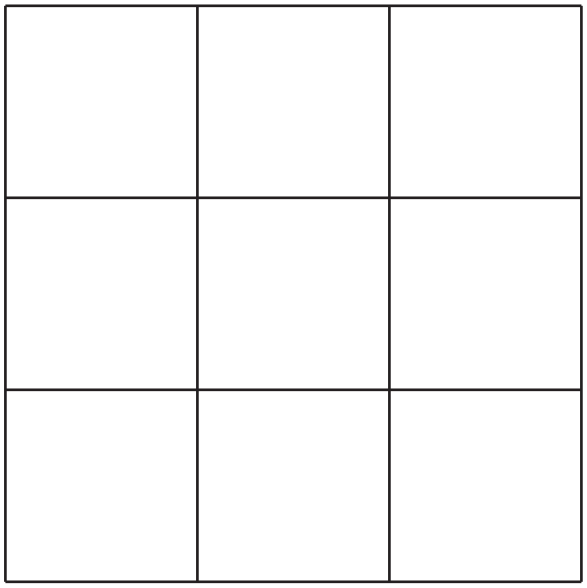

a. How many different size squares do you see?

b. How many squares do you see altogether?

CC BY 2021 Illustrative Mathematics®

CC BY 2021 Illustrative Mathematics®