Section B: Practice Problems

1. a.

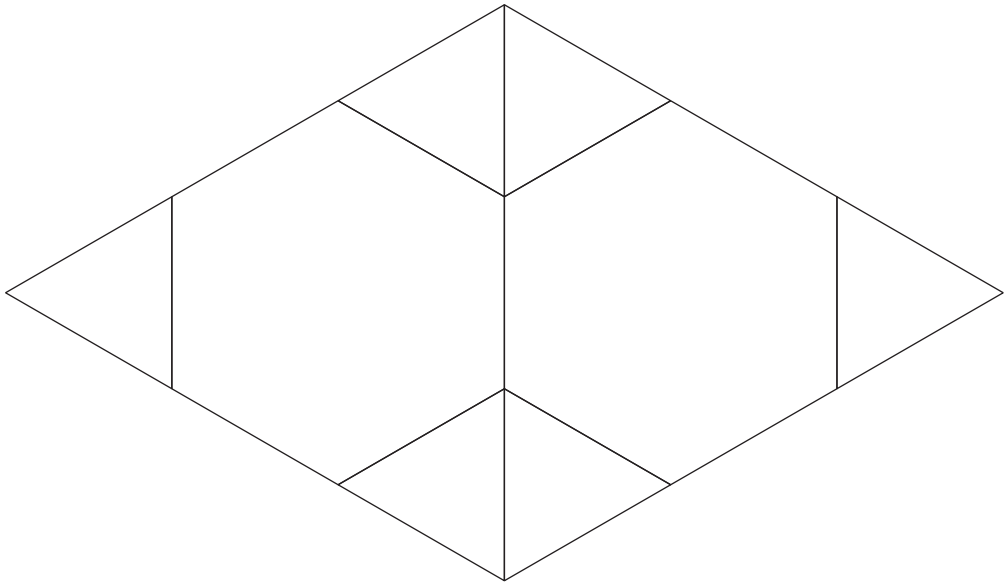

Fill in the pattern block puzzle.

b. How many green triangles did you use? _____

c. How many yellow hexagons did you use? _____

(From Unit 3, Lesson 10.)

CC BY 2021 Illustrative Mathematics®

2. a.

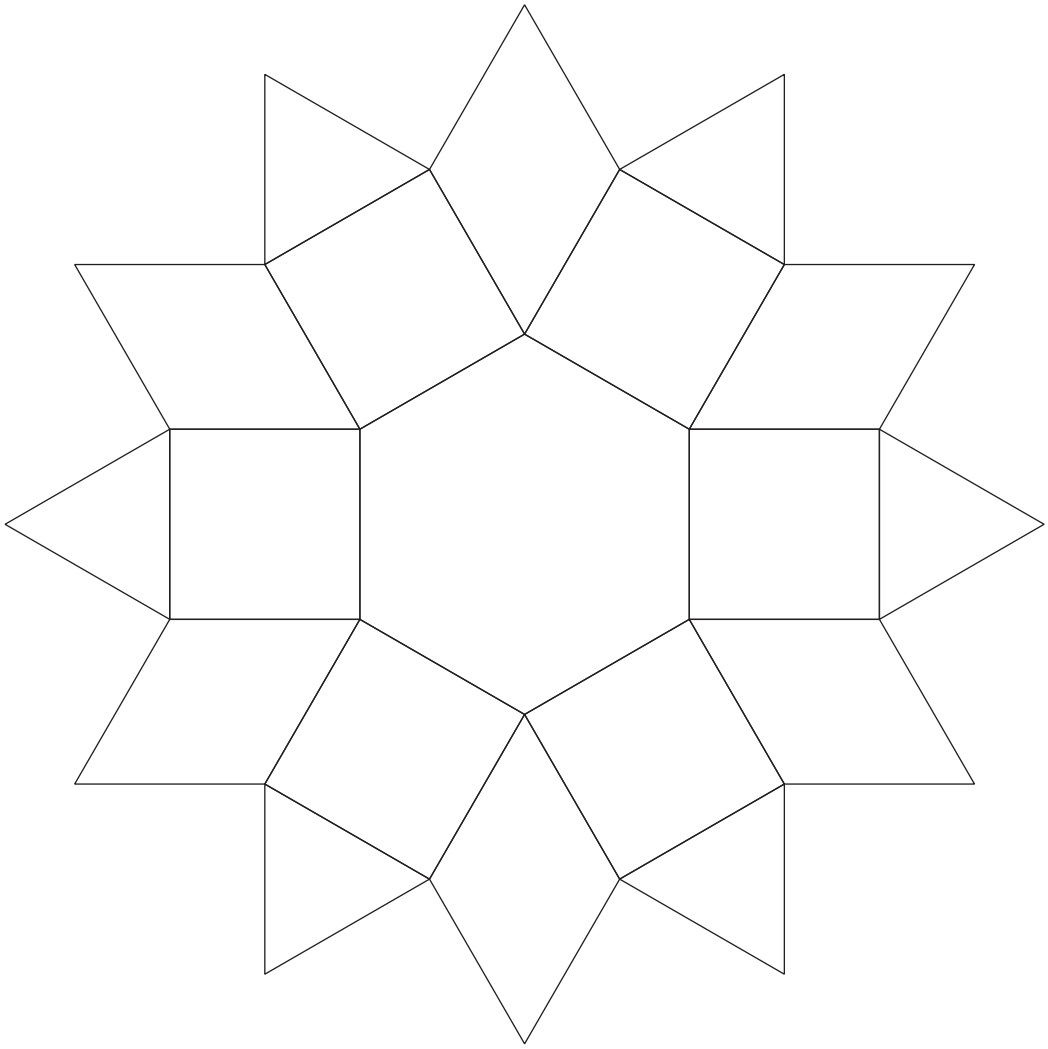

Color in all of the squares.

b. How many squares did you color? _____

_____

(From Unit 3, Lesson 11.)

CC BY 2021 Illustrative Mathematics®

3.

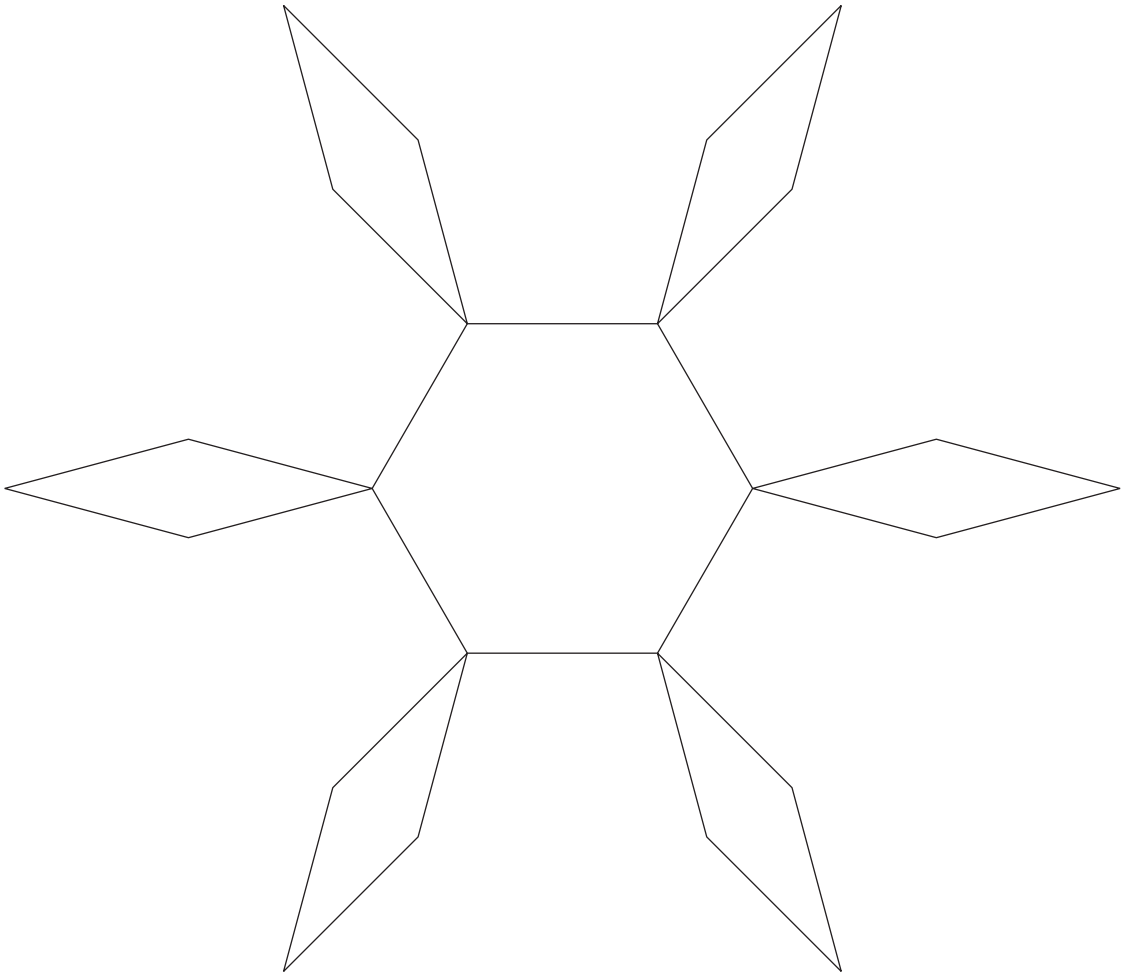

Fill in the puzzle.

Can you fill in the puzzle a different way?

(From Unit 3, Lesson 12.)

CC BY 2021 Illustrative Mathematics®

4. a. Build a shape with a hexagon, 3 triangles, and a square.

   b. Describe where the square is in the shape.

(From Unit 3, Lesson 13.)

5.

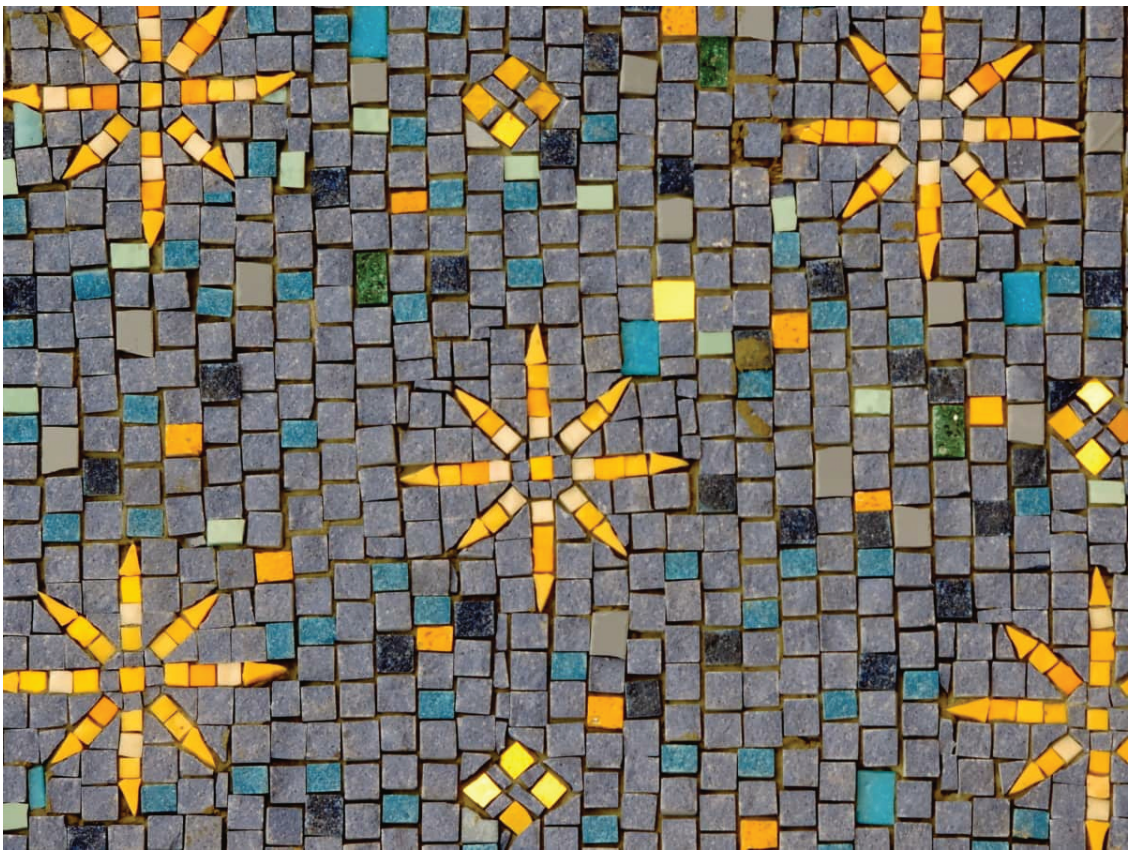

What shapes do you recognize in the picture?

(From Unit 3, Lesson 14.)

CC BY 2021 Illustrative Mathematics®

6.

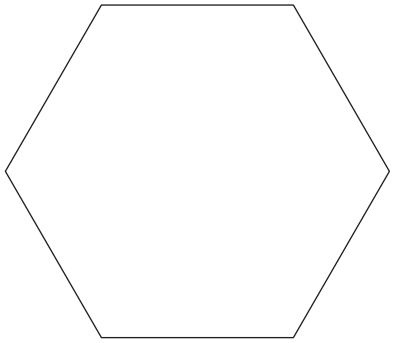

Exploration

How many different ways can you fill in the puzzle?

7.

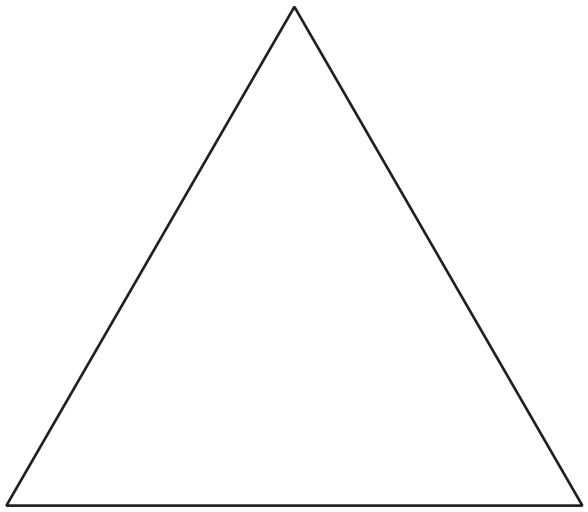

Exploration

a. Fill in the pattern block puzzle in some different ways.

b. Jada filled in the puzzle with 9 pattern blocks. Which pattern blocks do you think Jada used?

c. Can you fill in the puzzle with 3 pattern blocks?

CC BY 2021 Illustrative Mathematics®

CC BY 2021 Illustrative Mathematics®