Section B: Practice Problems

1. How many dots are there?

a. 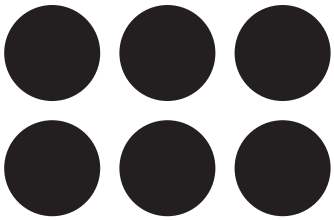

b. 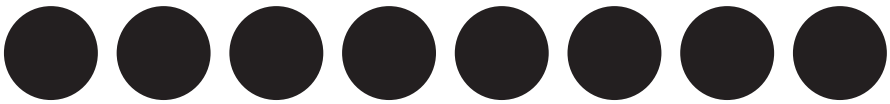

(From Unit 2, Lesson 7.)

2.

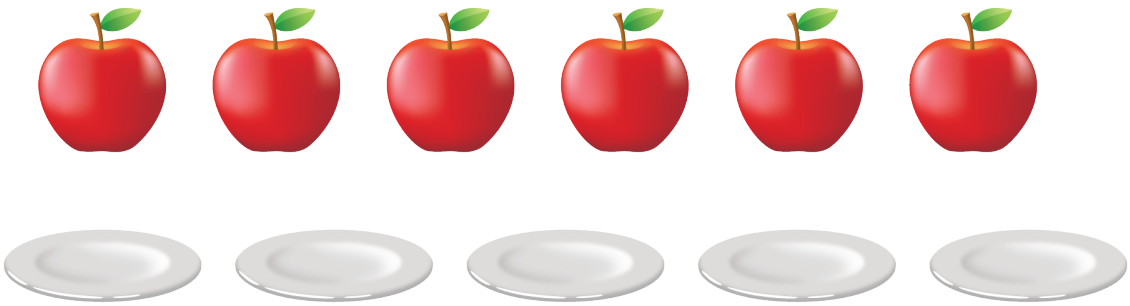

Are there more apples or plates?

(From Unit 2, Lesson 8.)

CC BY 2021 Illustrative Mathematics®

3. Circle the 5-frame that has more dots.

A.

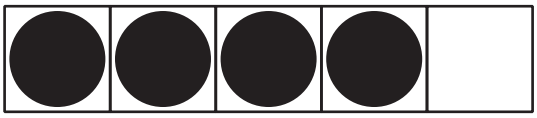

B.

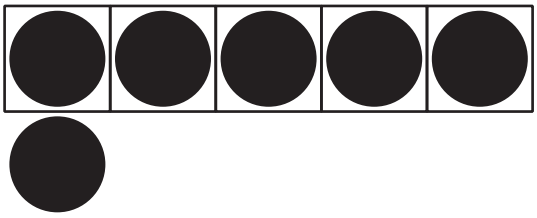

Circle the group that shows fewer things.

A.

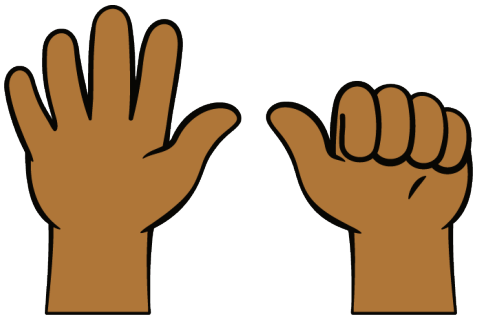

B.

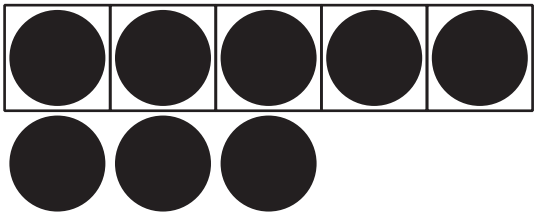

(From Unit 2, Lesson 9.)

CC BY 2021 Illustrative Mathematics®

4. Circle the **3** groups that show more than this 5-frame.

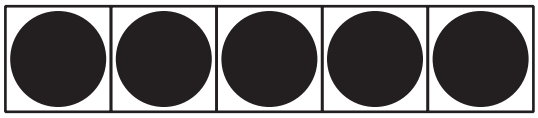

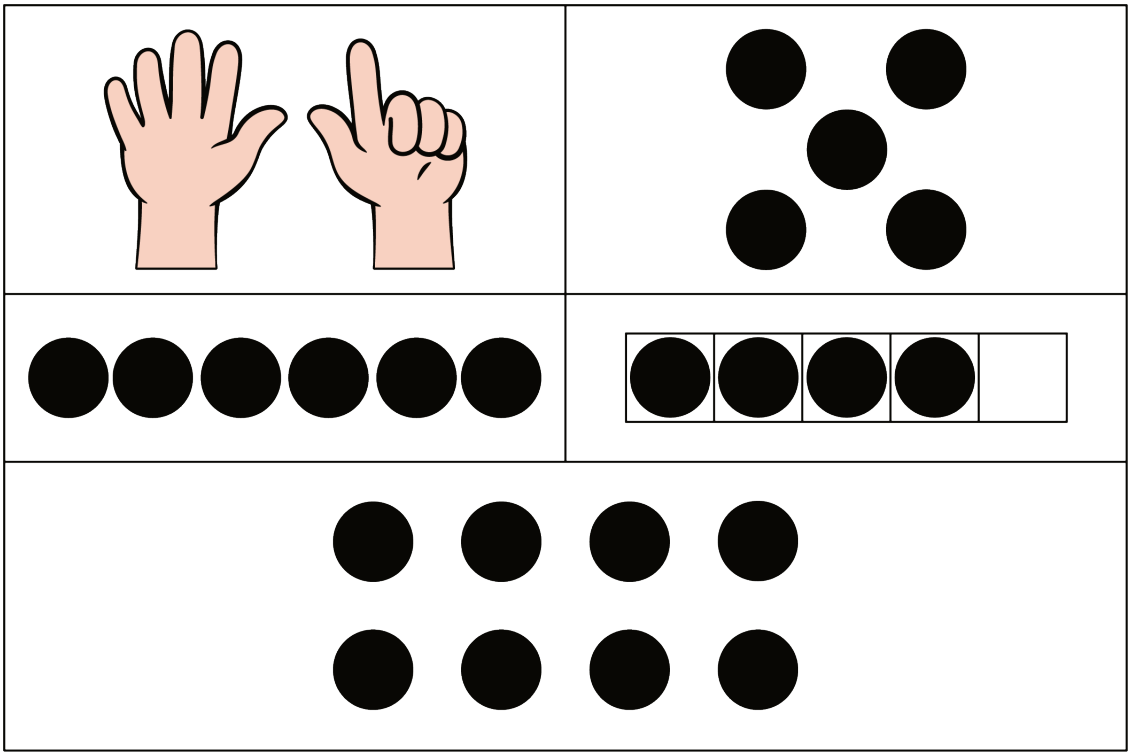

CC BY 2021 Illustrative Mathematics®

Circle the **3** groups that show fewer than this 5-frame.

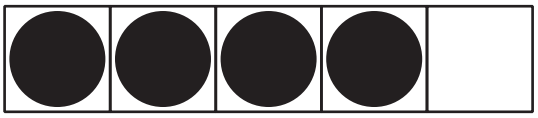

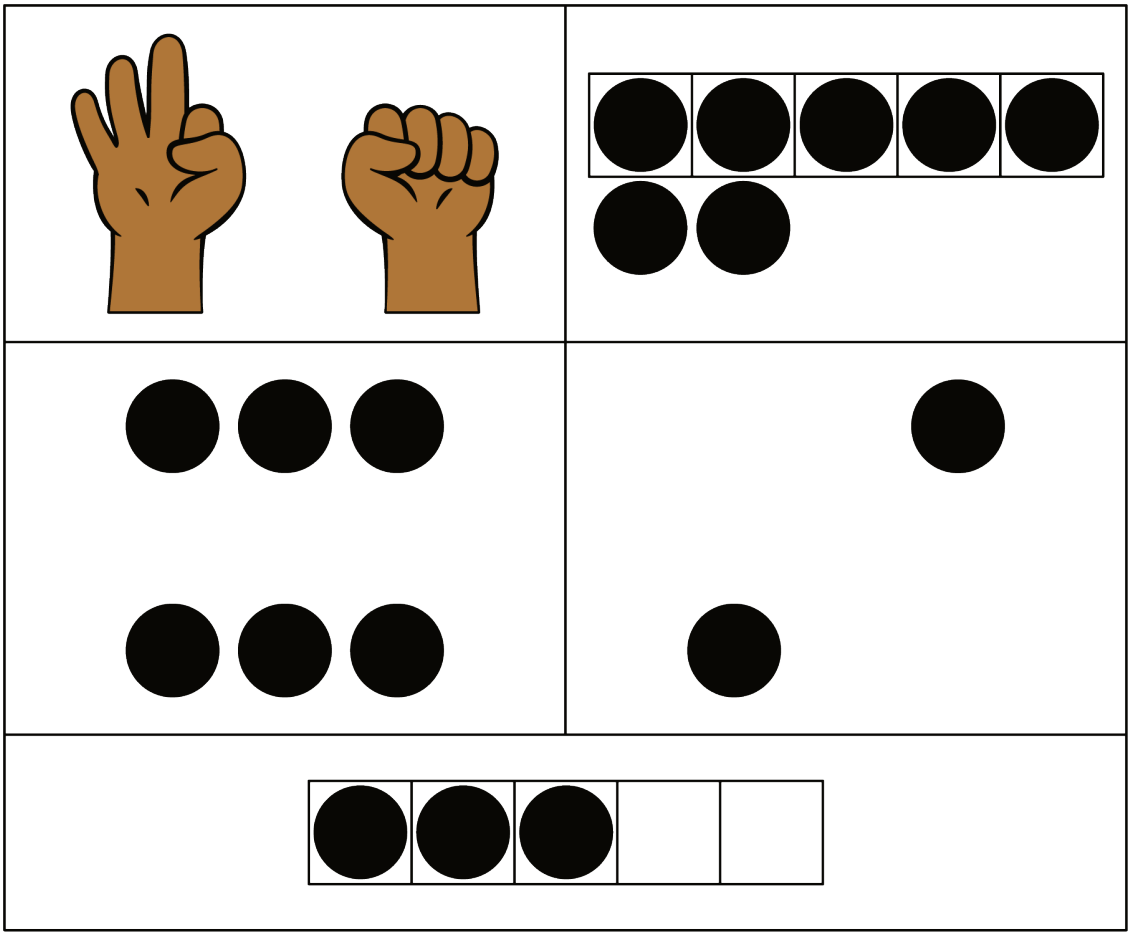

(From Unit 2, Lesson 10.)

CC BY 2021 Illustrative Mathematics®

5.

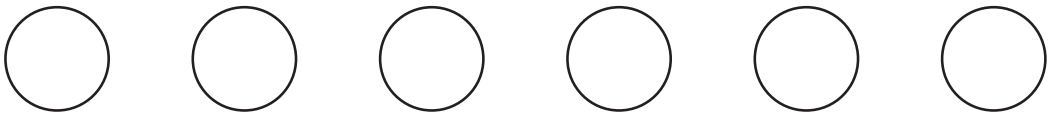

Here is a drawing.

a. Draw a picture with more things.

b. Draw a picture with fewer things.

(From Unit 2, Lesson 11.)

CC BY 2021 Illustrative Mathematics®

6. **Exploration**

Make a set of cards with images.
Some cards can have the same number of images and some cards can have different numbers of images.

Trade your cards with a partner.

Turn over two cards and decide if they have the same number or if one has fewer and one has more.

CC BY 2021 Illustrative Mathematics®

7.

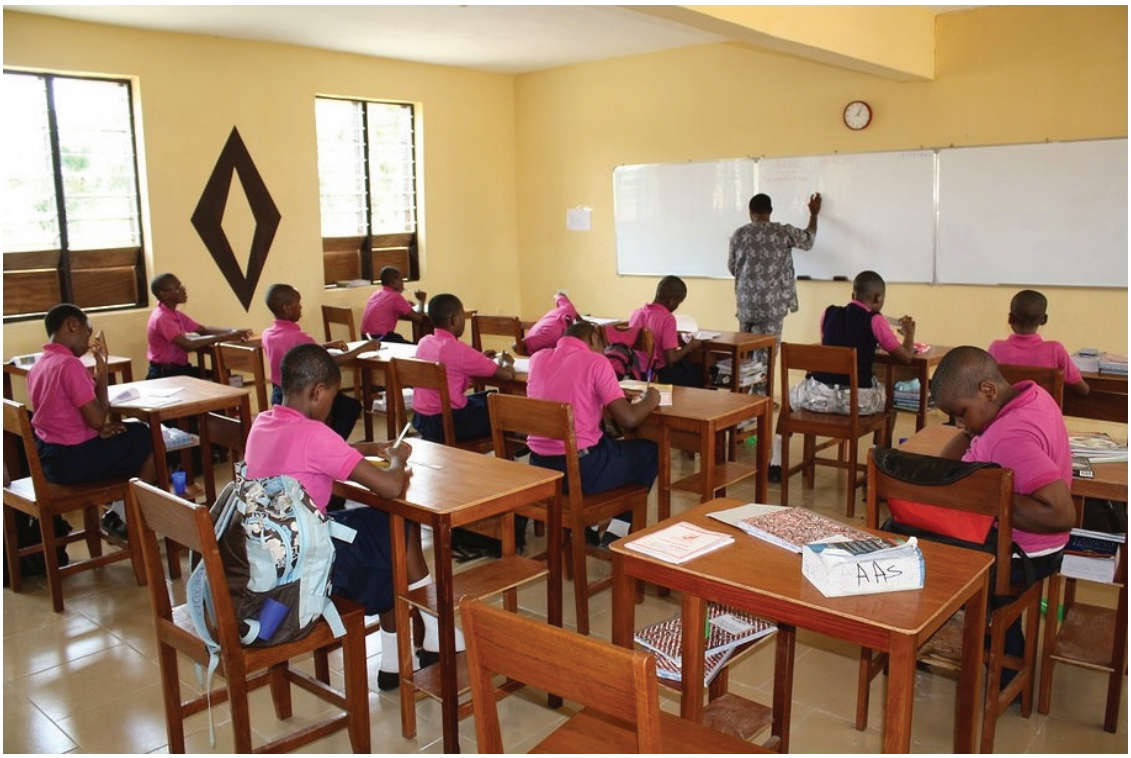

Exploration

Are there fewer students than chairs?
Explain how you know.

CC BY 2021 Illustrative Mathematics®

CC BY 2021 Illustrative Mathematics®