Unit 2, Lesson 21

Compare Numbers and Images

Let’s figure out which number is more.

Warm-up

Act It Out: Pass Out Books

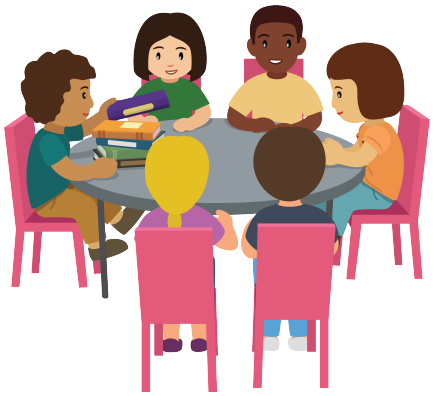

Diego has 5 books.
He gets 1 more book.
How many books does Diego have now?

Activity 1

Which Has More?

1.

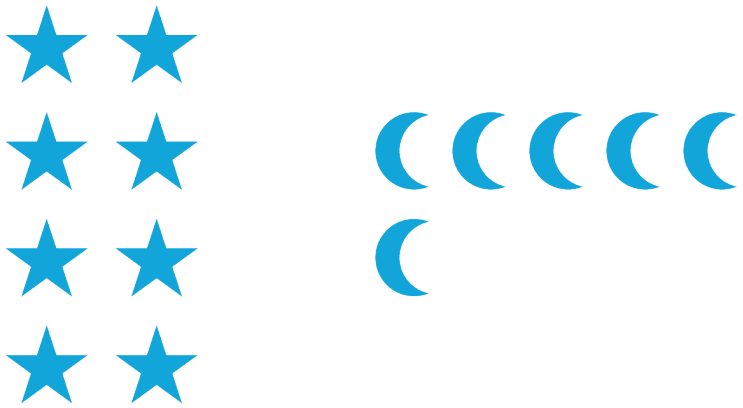

_____ _____

_____ _____

_____ _____

2.

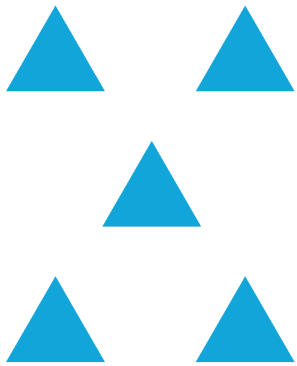

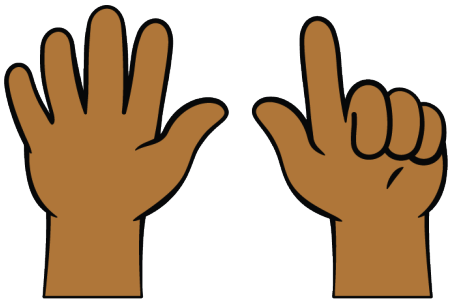

3.

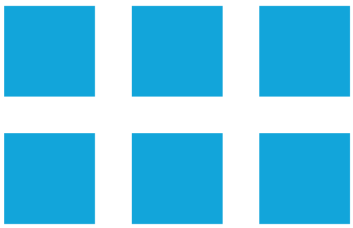

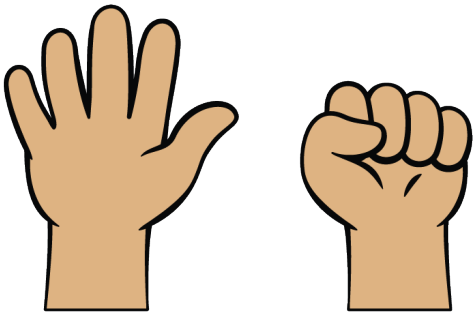

Activity 3

Centers: Choice Time

Choose a center.

Fewer, Same, More

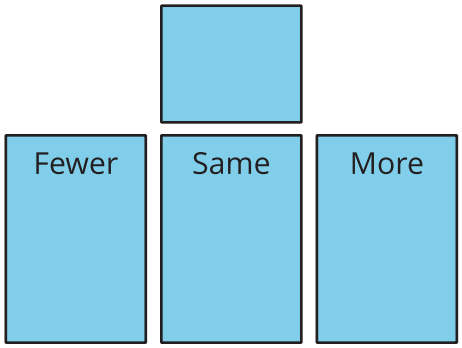

Math Libs

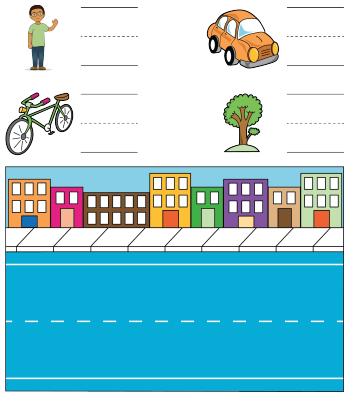

Number Race

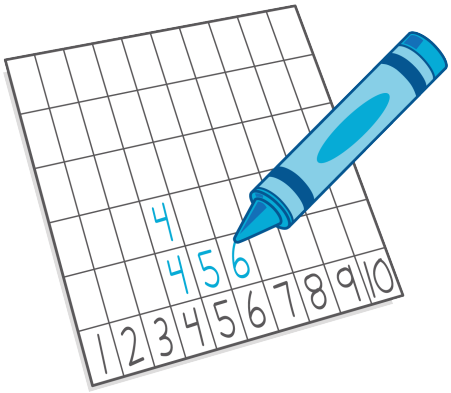