CC BY 2021 Illustrative Mathematics®

Unit 4 Lesson 2: Count 2 Groups of Images

WU Questions About Us: Winter or Summer? (Warm up)

Student Task Statement

1 Put Together Dots on 5-Frames

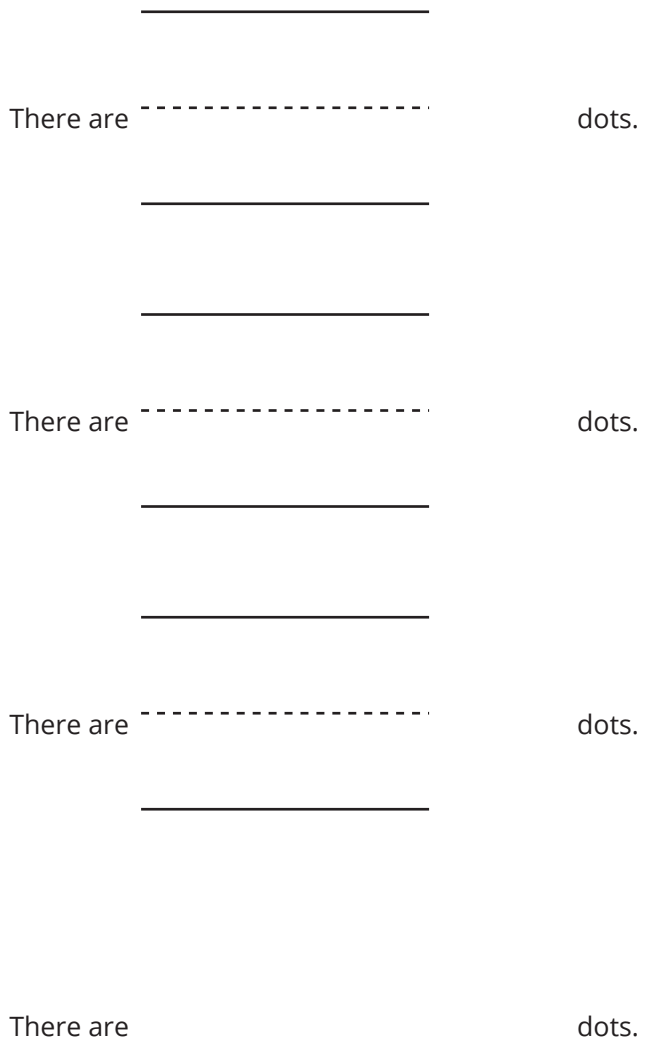

Student Task Statement

There are _____ dots.

2 How Many Apples?

Student Task Statement

1.

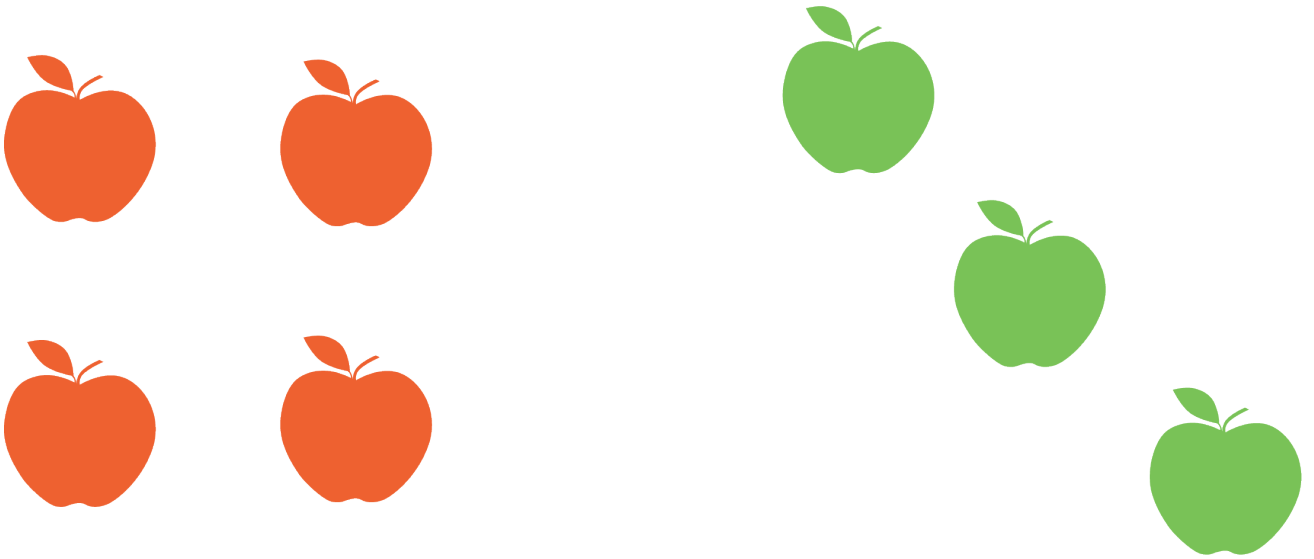

There are _____ apples.

2.

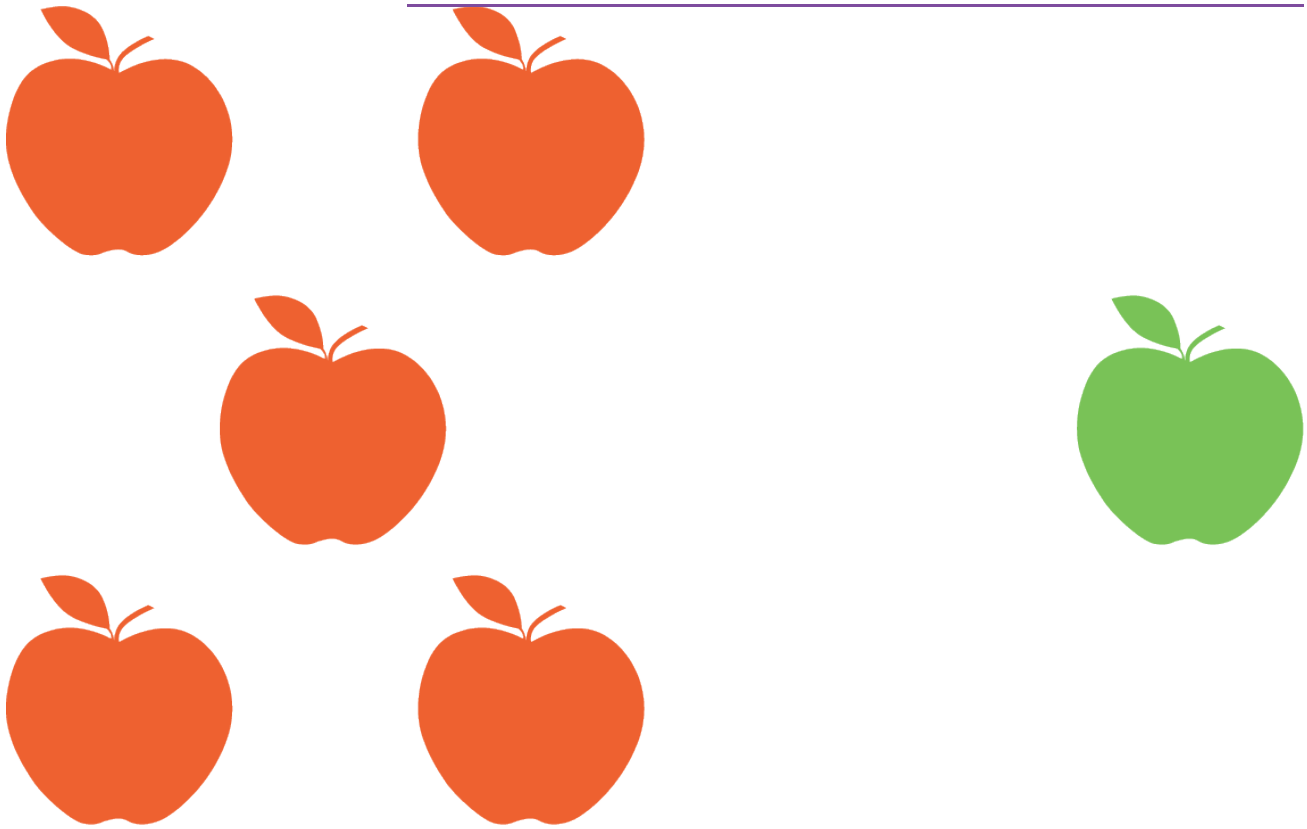

There are _____ apples.

3.

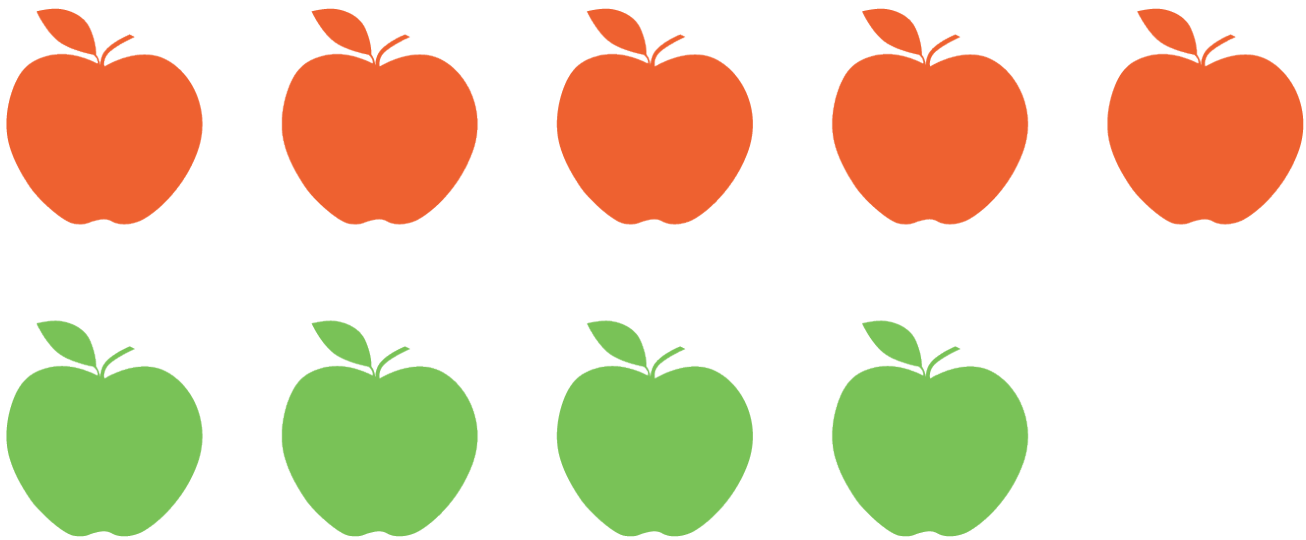

There are _____ apples.

4.

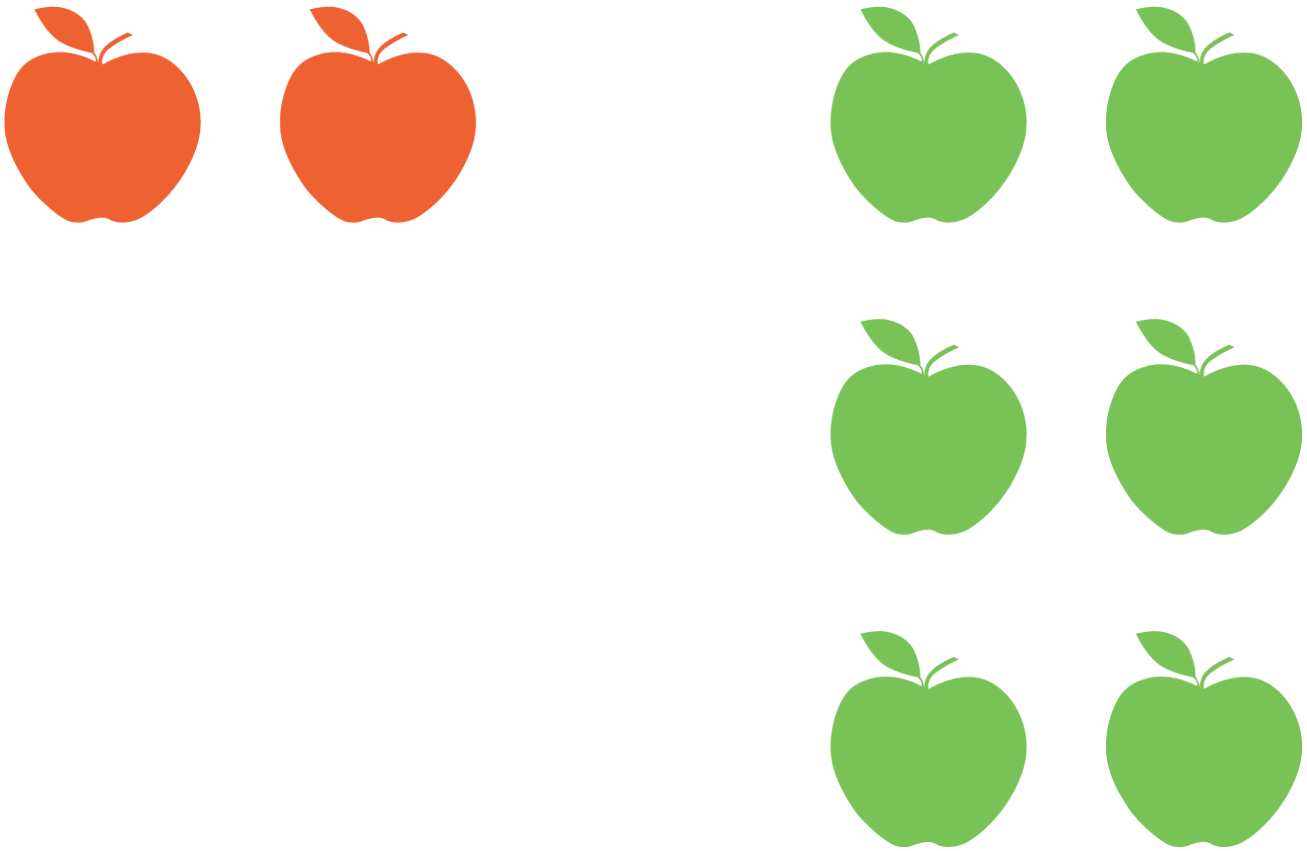

There are _____ apples.

3 Introduce Roll and Add, Dots

Student Task Statement

How many dots?

2.

3.

4.

5.

Choose a center.

Roll and Add

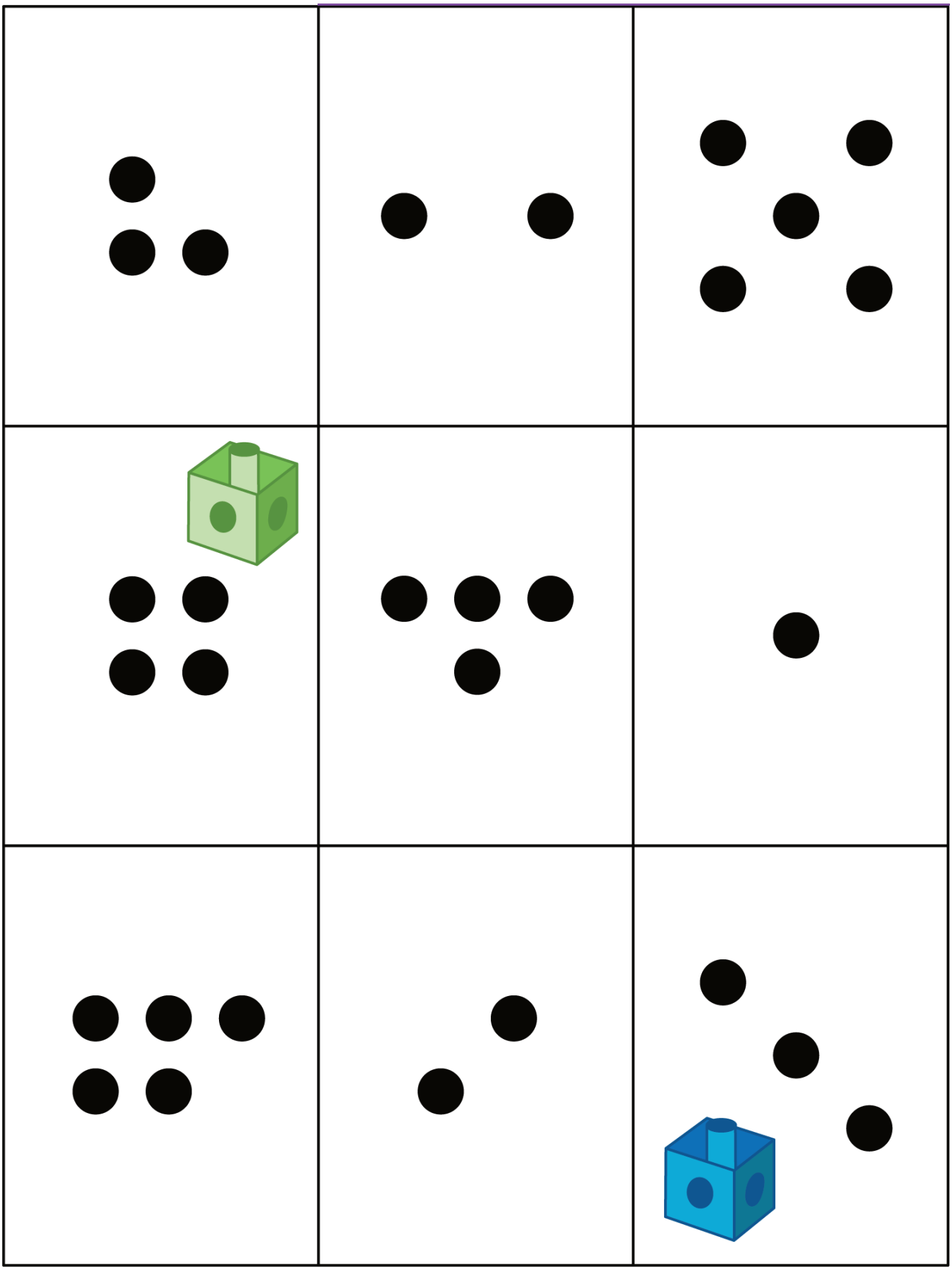

Math Libs

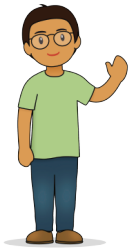

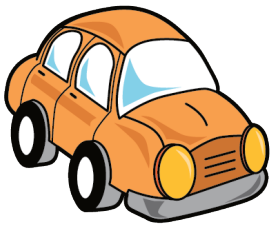

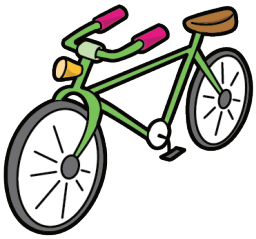

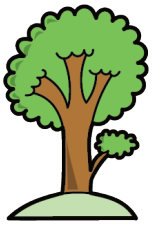

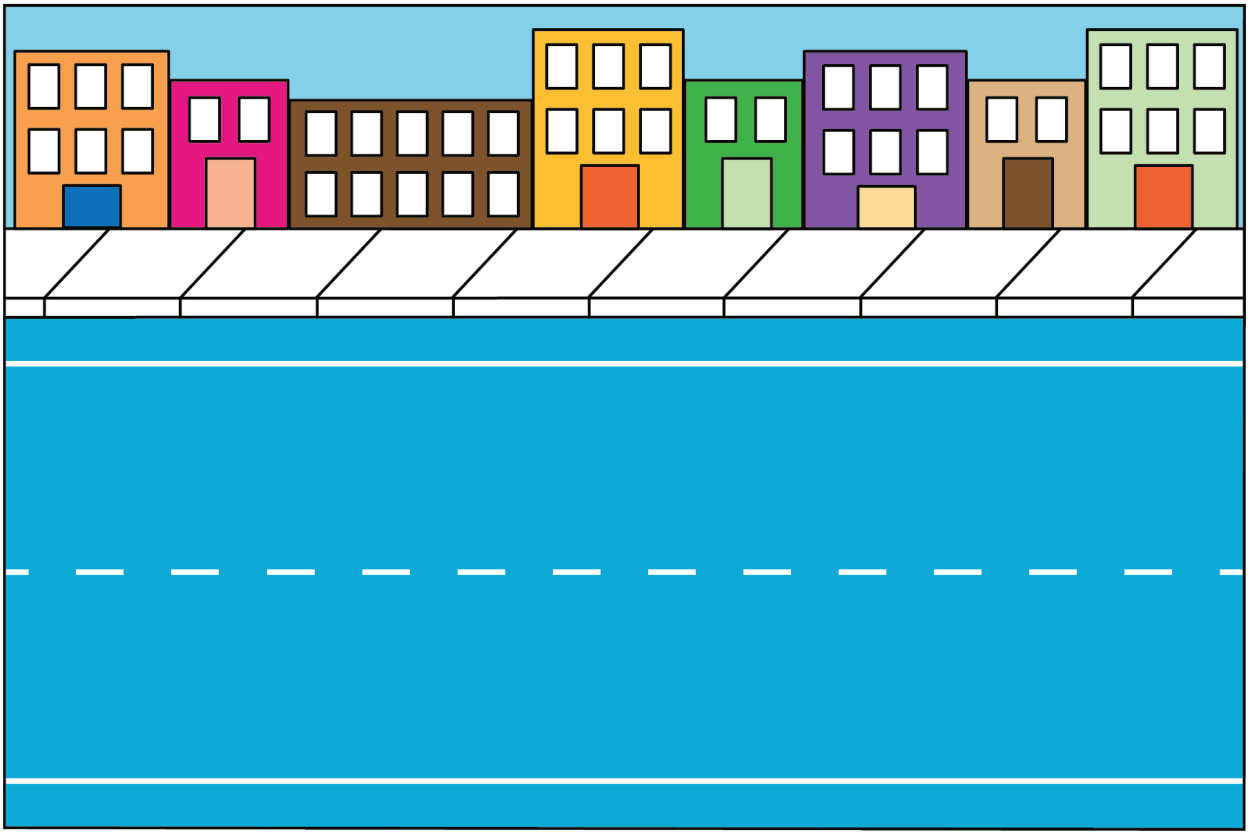

Match Mine

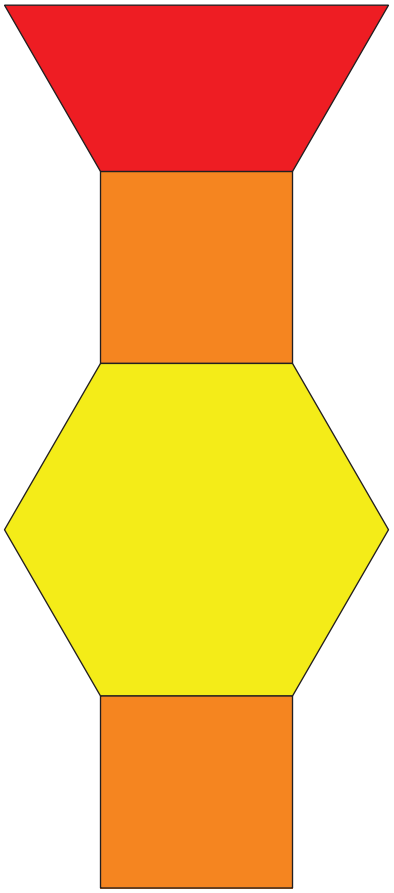

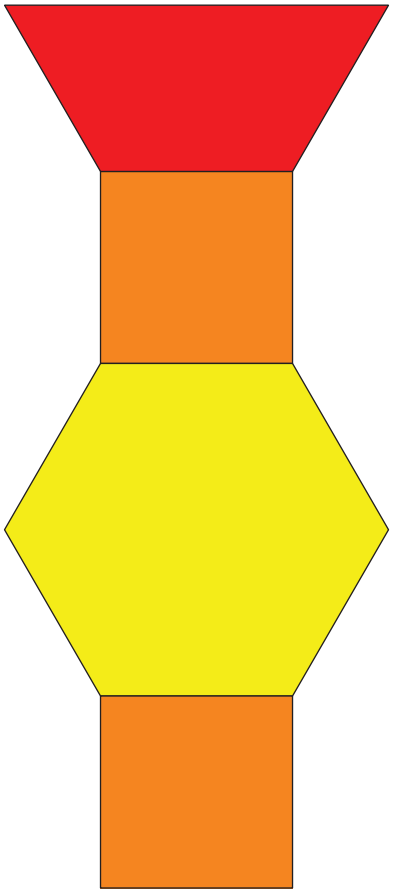