7	4
8	9
5	0

CC BY NC 2024 Illustrative Mathematics®

Write an Expression (4 + 3)

CC BY NC 2024 Illustrative Mathematics®

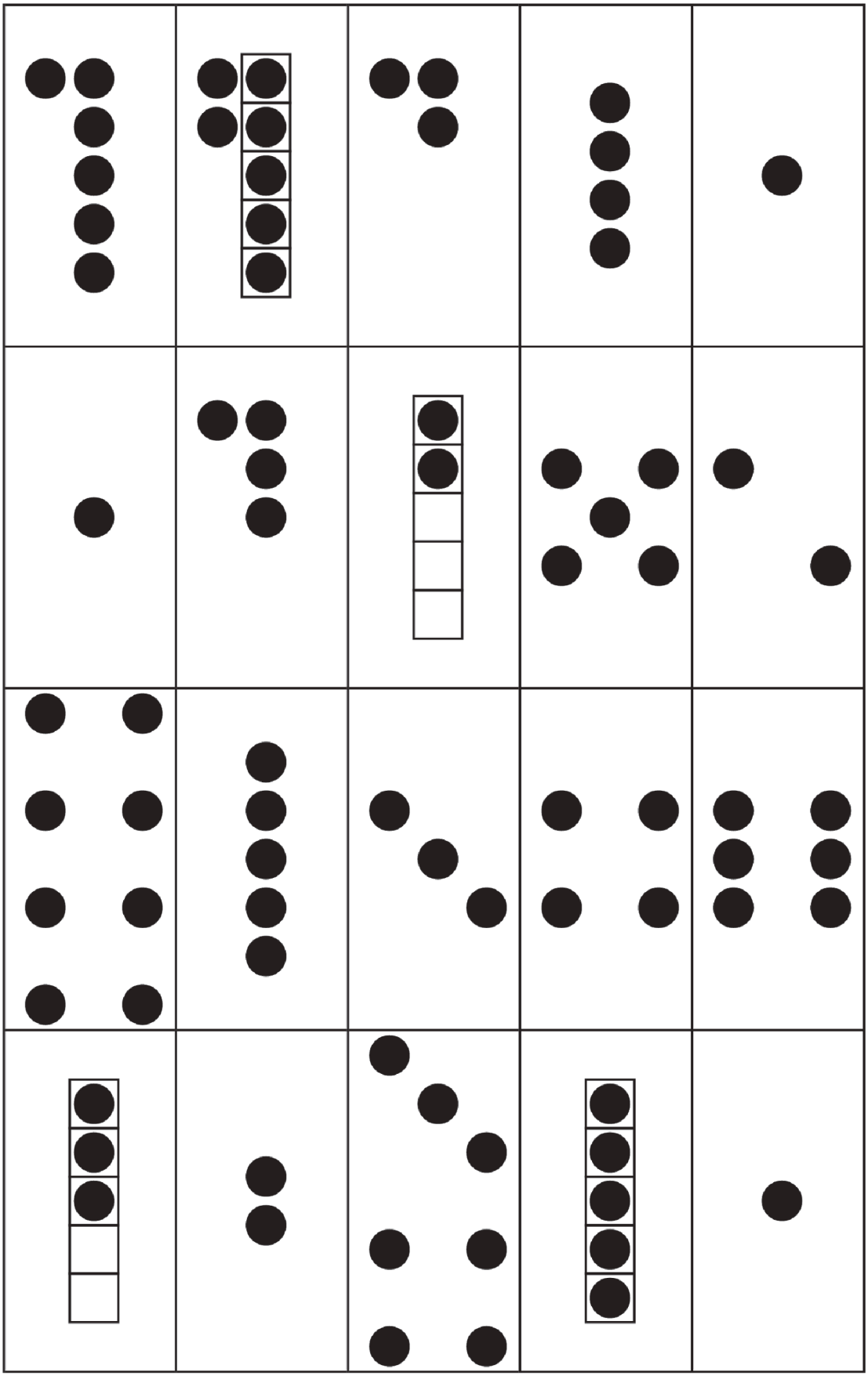

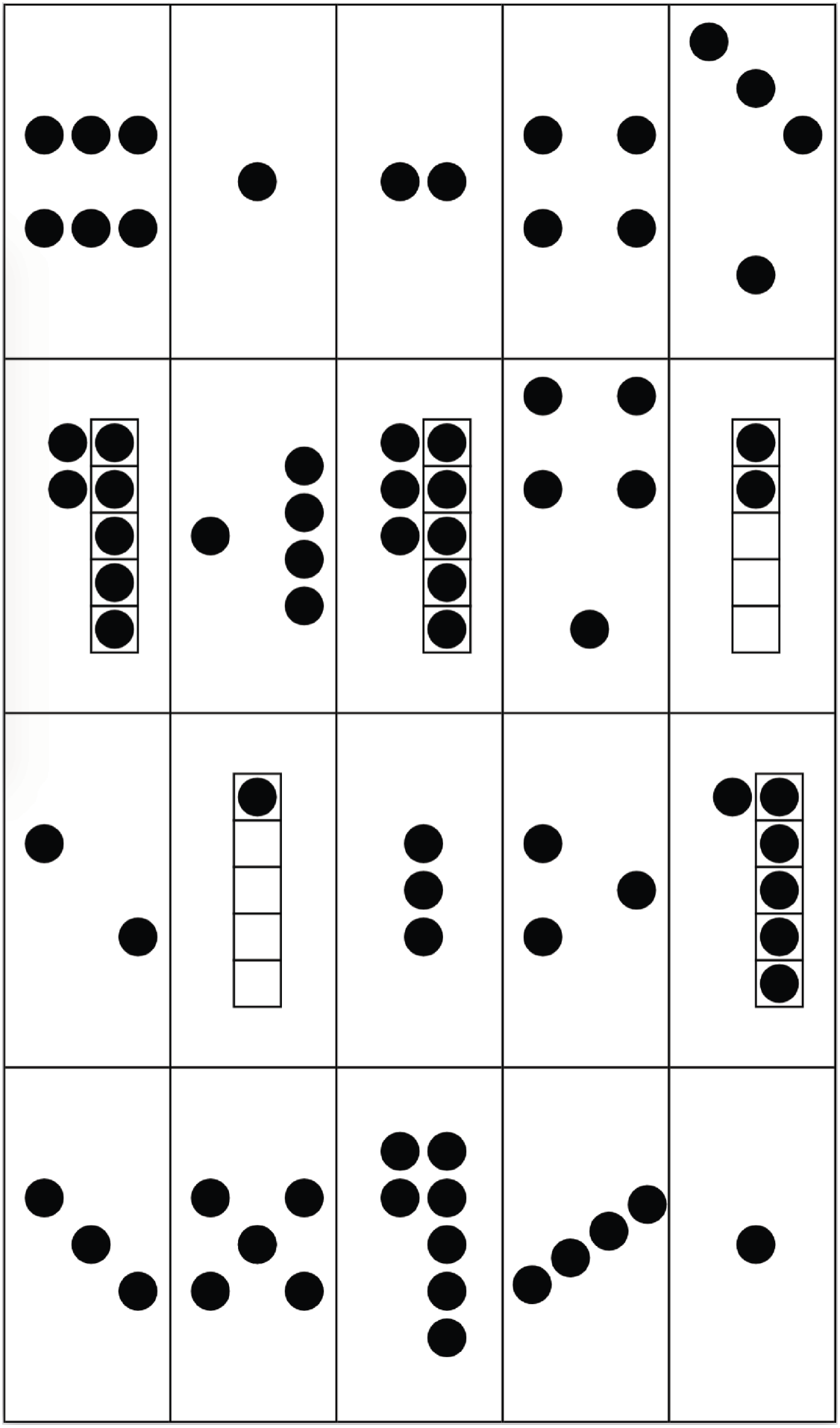

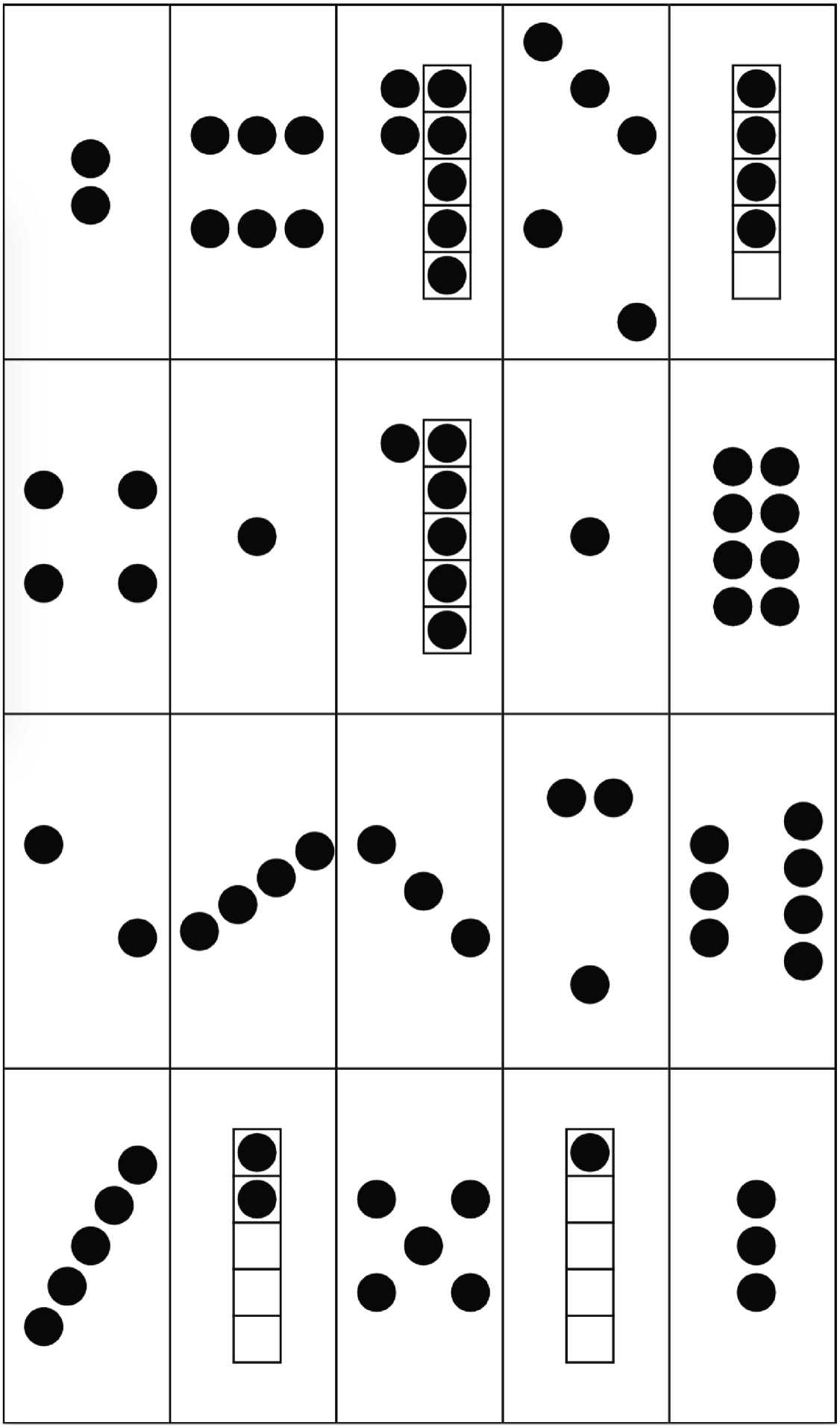

CC BY NC 2024 Illustrative Mathematics®

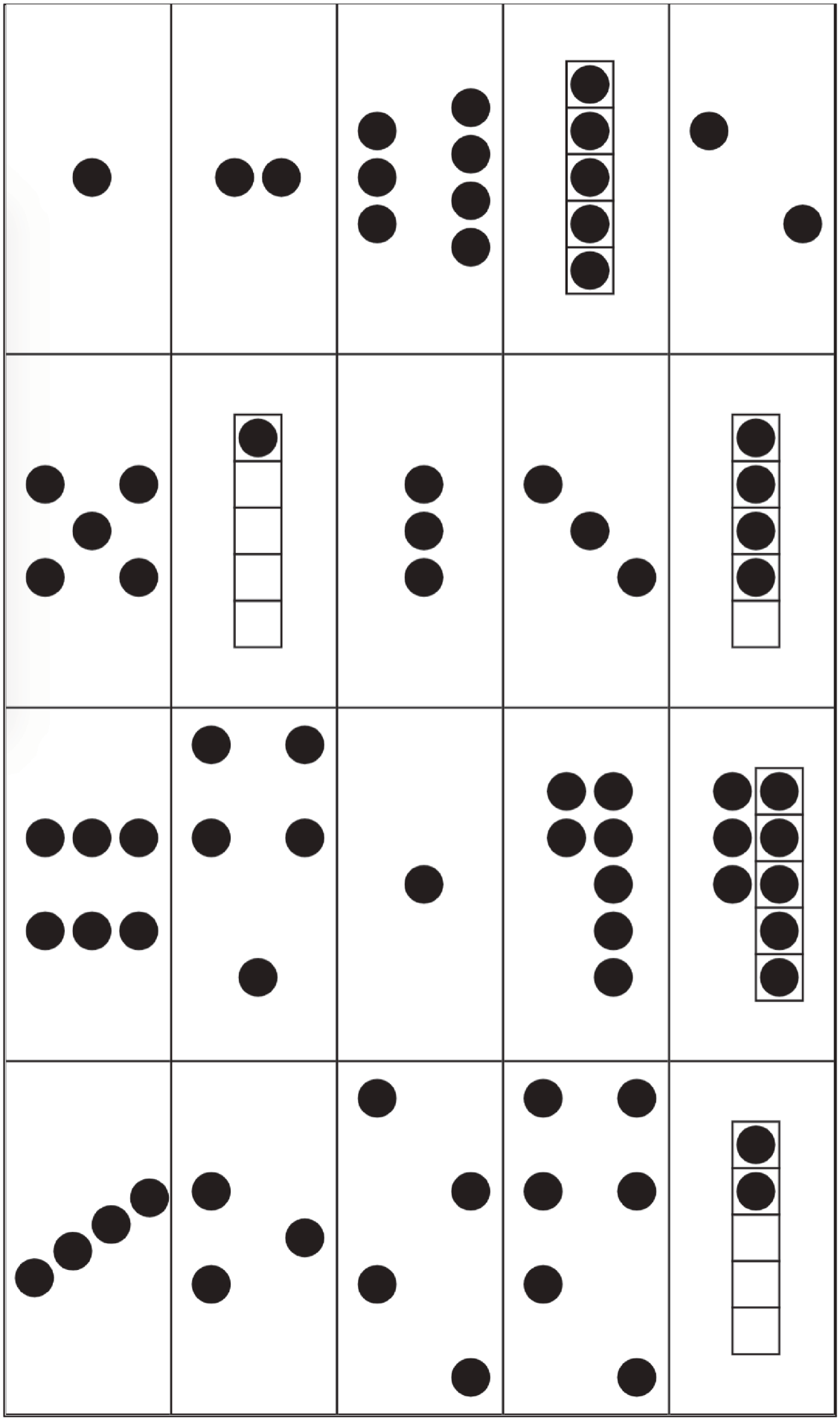

CC BY NC 2024 Illustrative Mathematics®