Draw Shapes

Let's recognize and draw triangles, quadrilaterals, pentagons, and hexagons.

Warm-up

Which Three Go Together: 5-Sided Shapes

Which 3 go together?

A

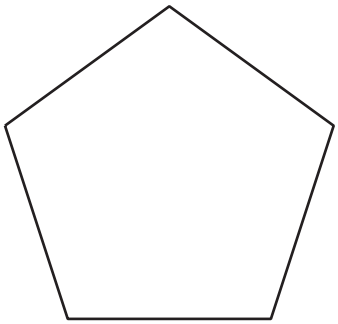

B

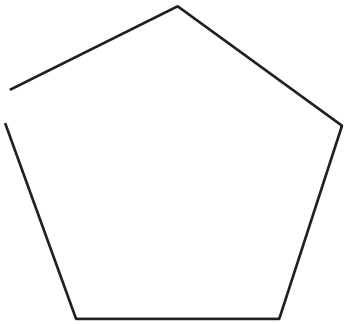

C

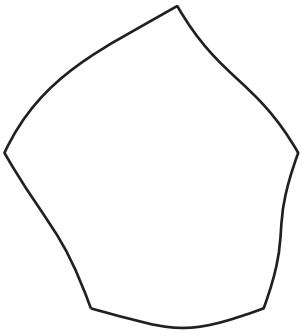

D

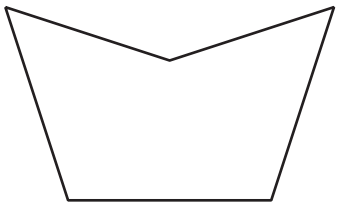

Activity 1

Draw Shapes

1.

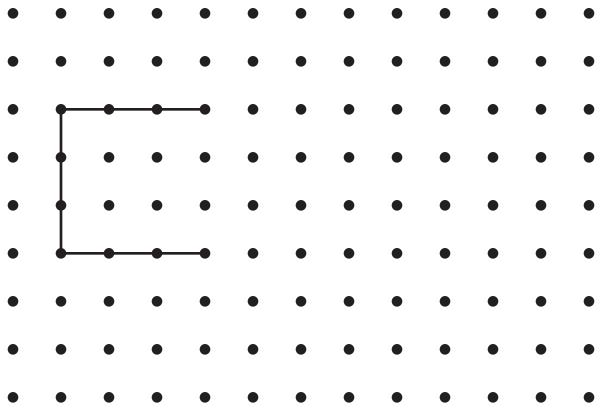

Complete the shape to make a quadrilateral. Then draw a different 4-sided shape.

2.

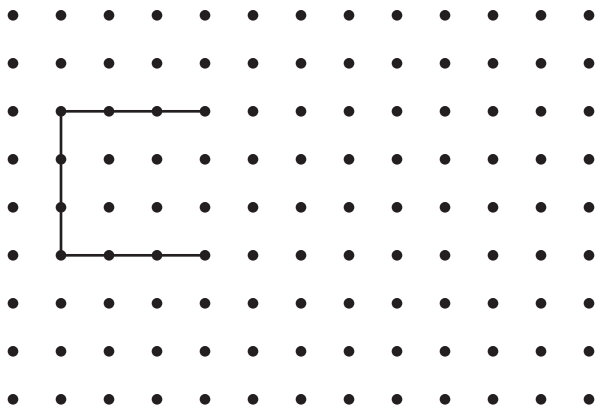

Complete the shape to make a pentagon. Then draw a different 5-sided shape.

3.

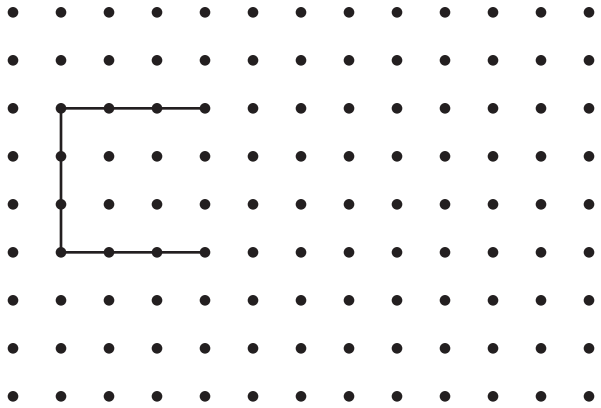

Complete the shape to make a hexagon. Then draw a different 6-sided shape.

4. Compare your shapes with your partner. How are the shapes alike? How are they different?

Activity 2

What Shape Could It Be?

1.

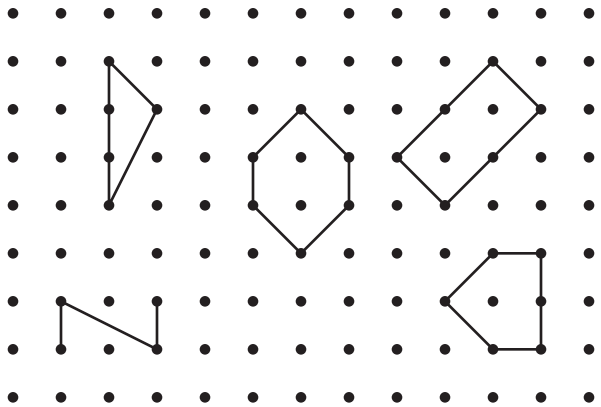

Clare draws a shape with fewer than 5 sides. Circle shapes that could be her shape.

2.

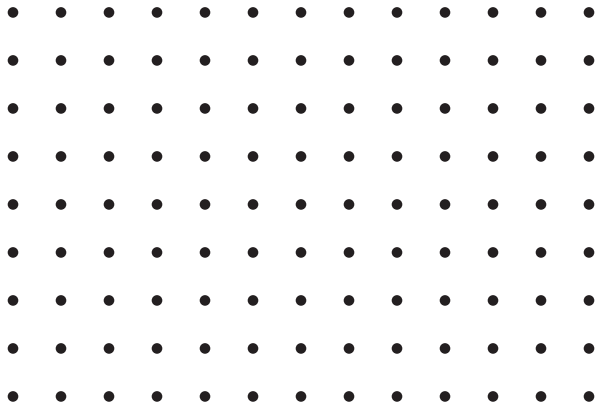

Draw a different shape that could be Clare's shape.

3.

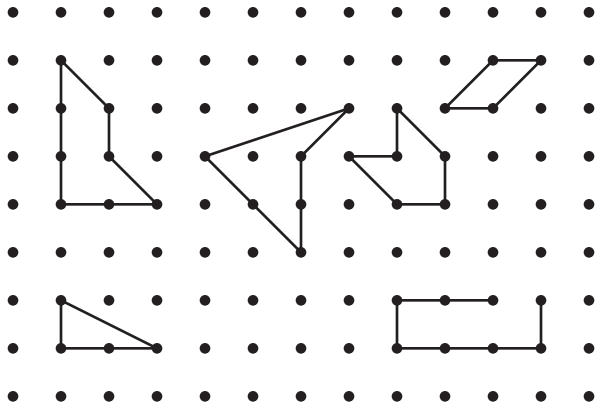

Andre draws a shape with 4 corners. Circle shapes that could be his shape.

4.

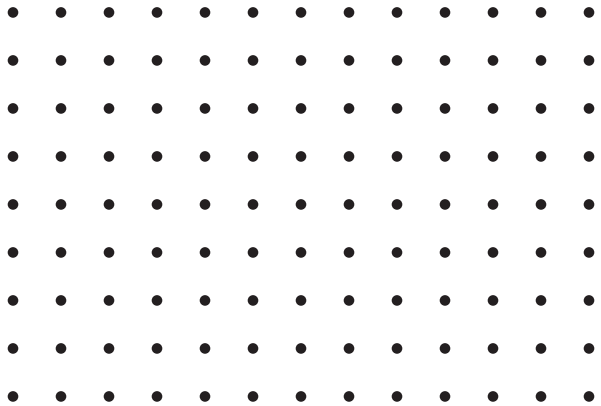

Draw a different shape that could be Andre's shape.

5.

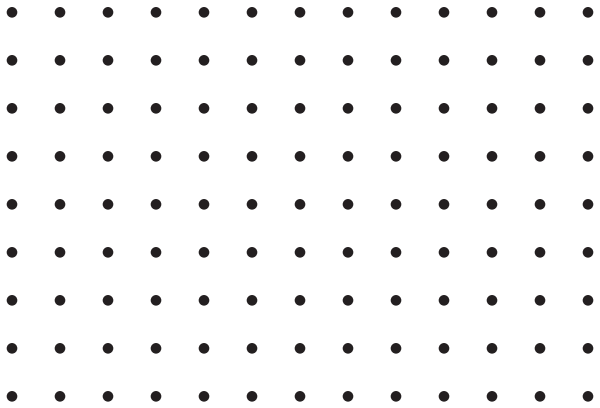

Han draws a shape with more corners than Andre's shape. Draw 2 shapes that could be Han's shape.