Unit 7, Lesson 2

More or Fewer Pattern Blocks

Let’s see how many pattern blocks.

Activity 3

Introduce Pattern Blocks—Place the Last Pattern Block

Choose a center.

Pattern Blocks

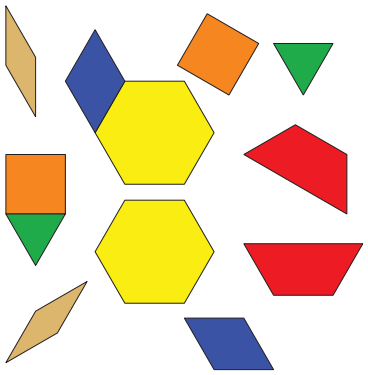

Geoblocks

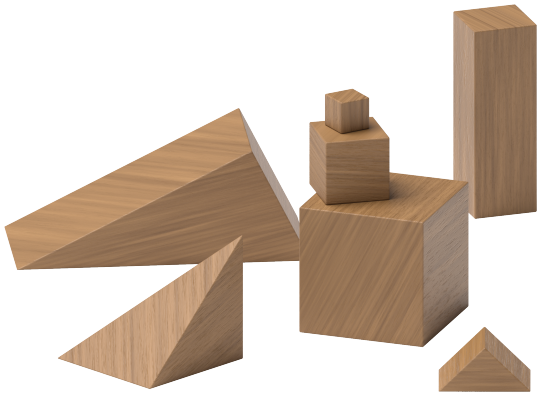

Grab and Count

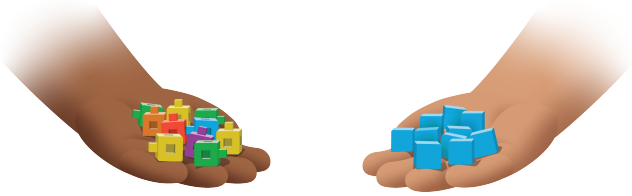

Find the Pair

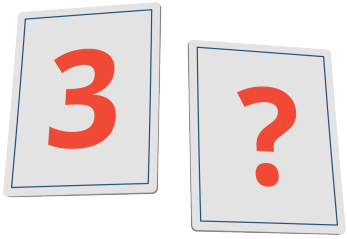