Unit 2, Lesson 4

Groups That Look Alike

Let's find groups that have more, fewer, or the same number.

Activity 1

Which Has More?

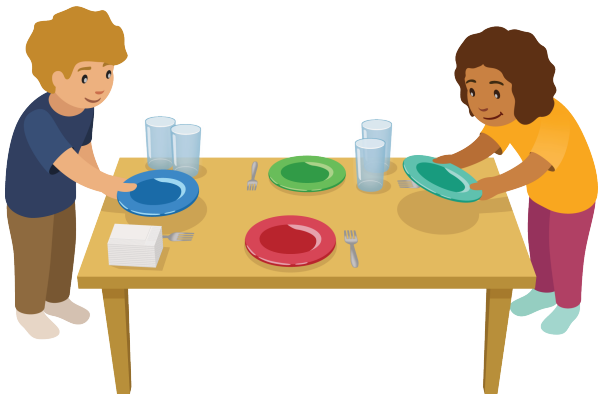

There are 4 people.
There are 6 spoons.
Can each person get 1 spoon?

Activity 3

Centers: Choice Time

Choose a center.

Shake and Spill

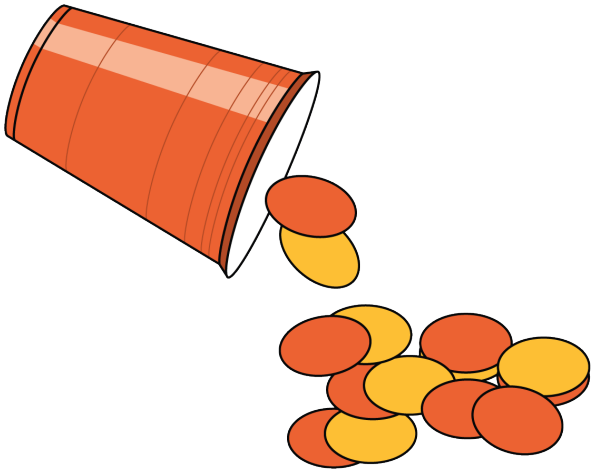

Math Fingers

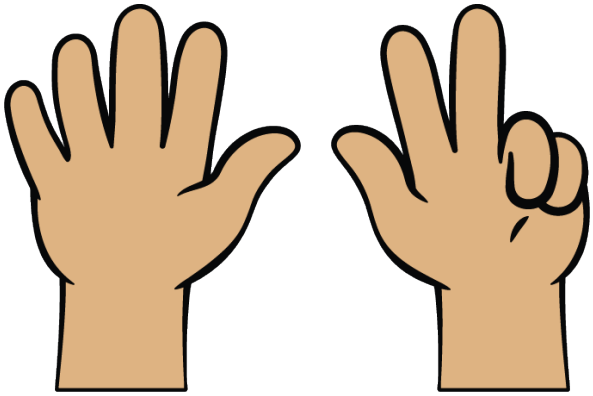

Pattern Blocks

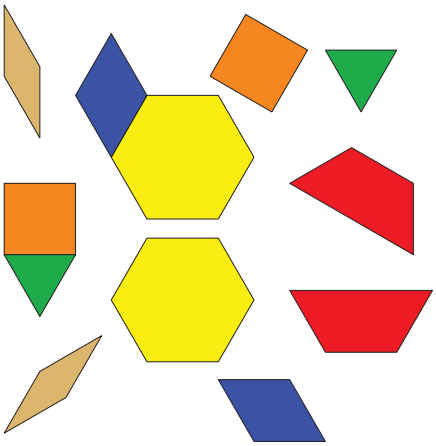

Picture Books

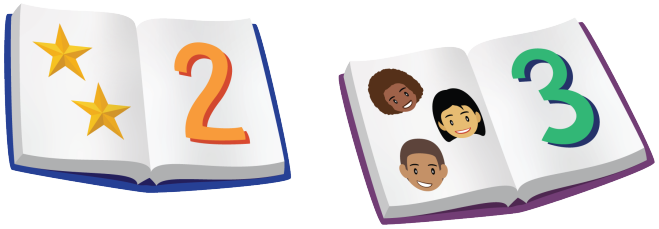