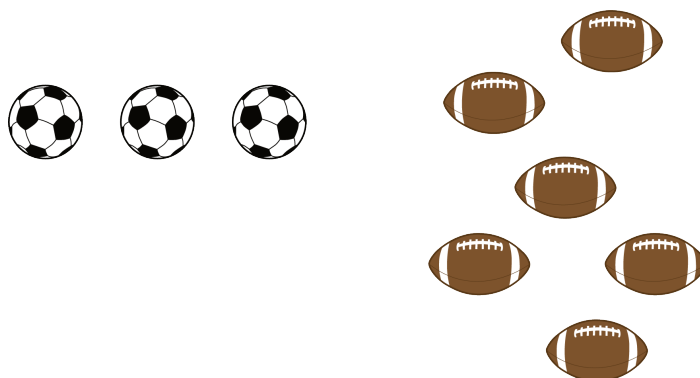


Lesson 3: Count 2 Groups of Scattered Images

- Let's find out how many things there are in two scattered groups.

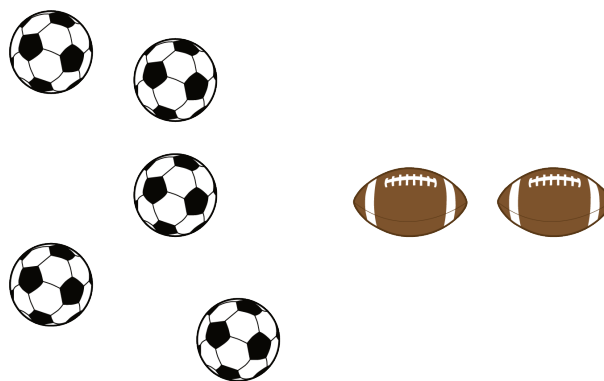
3.1: Count Organized and Scattered Images

1.




There are _____ balls.

2.




There are _____ balls.

3.



There are _____ balls.

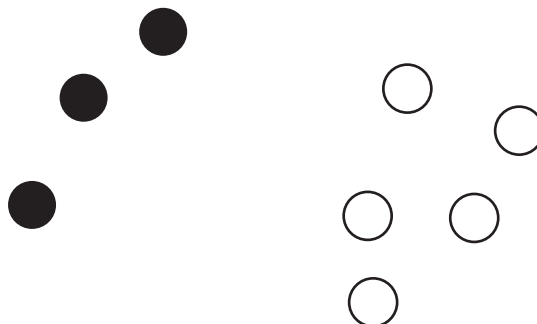
4.



There are _____ balls.


3.2: Count Scattered Images

1.



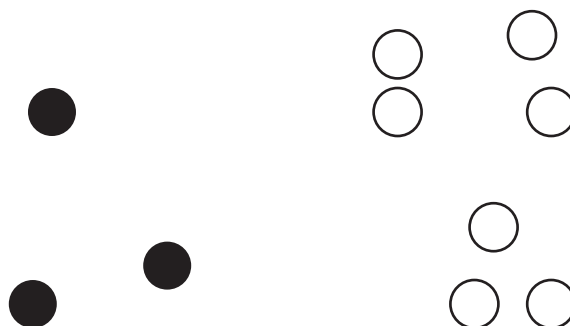
There are _____ circles.

2.




There are _____ circles.

3.



There are _____ circles.

4.

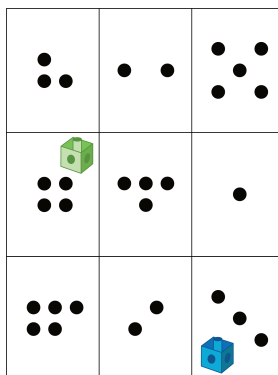


There are _____ circles.


3.3: Centers: Choice Time

Choose a center.

Roll and Add



Math Libs



Match Mine

