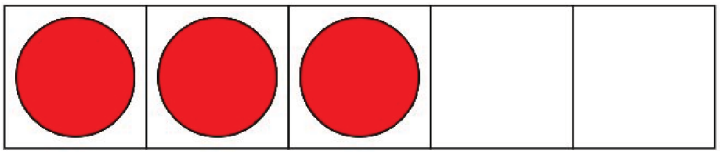

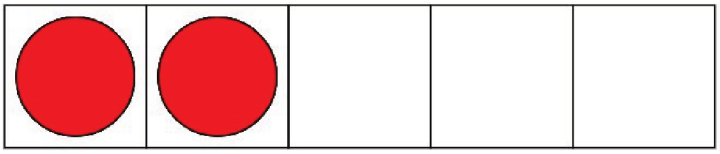

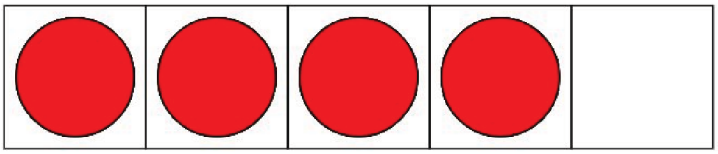

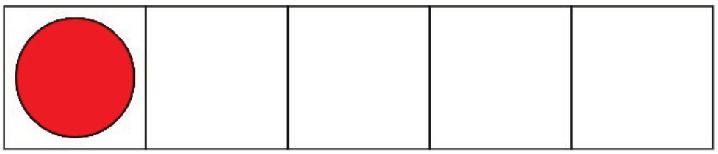

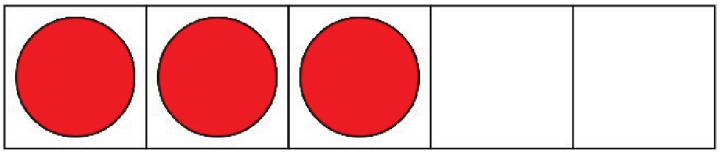

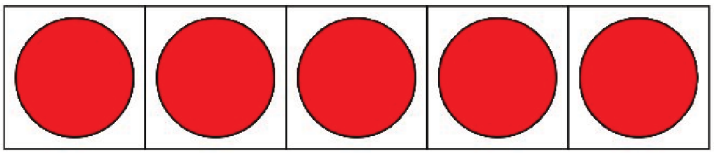

CC BY NC 2024 Illustrative Mathematics®

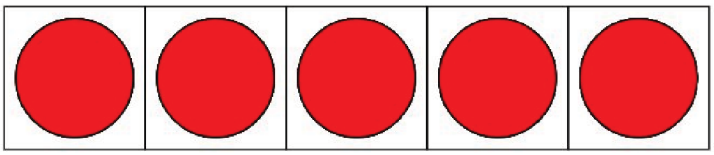

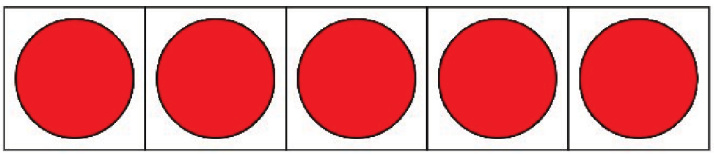

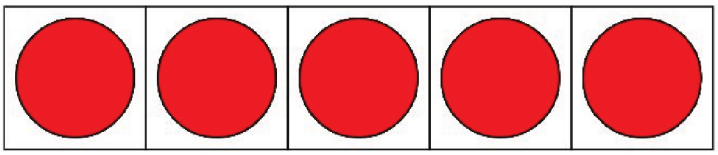

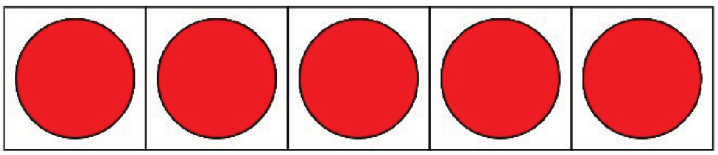

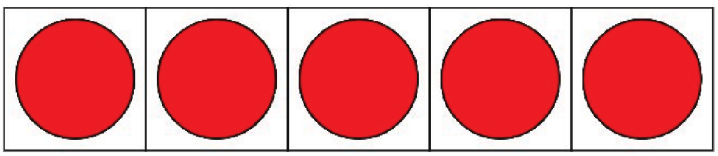

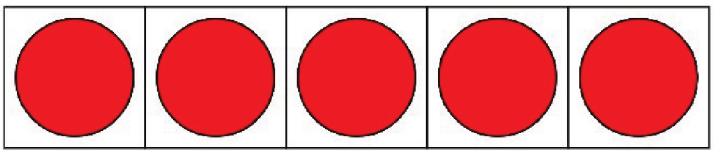

CC BY NC 2024 Illustrative Mathematics®

2.

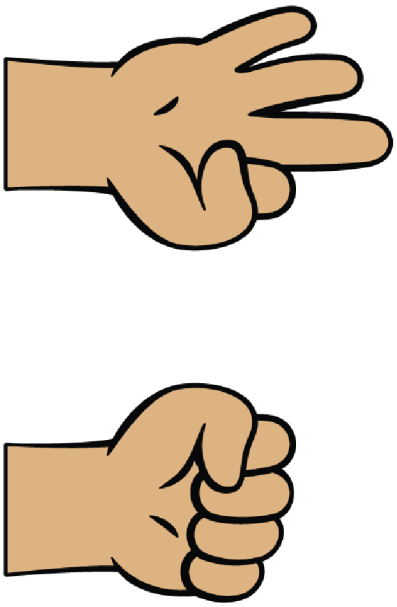

1.

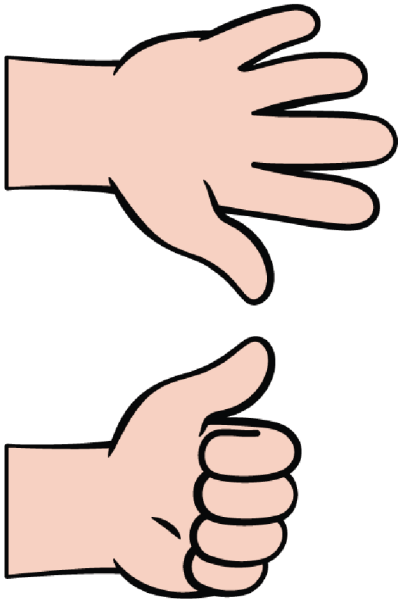

4.

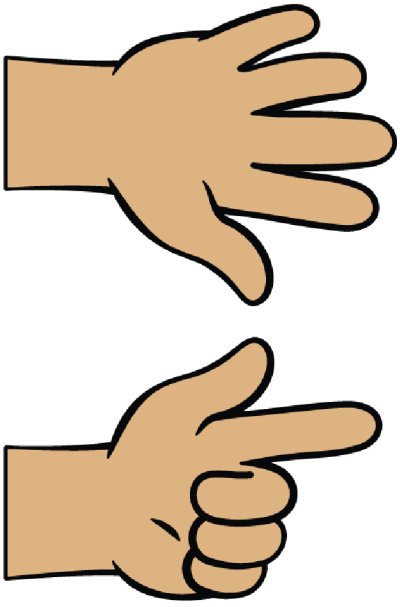

3.

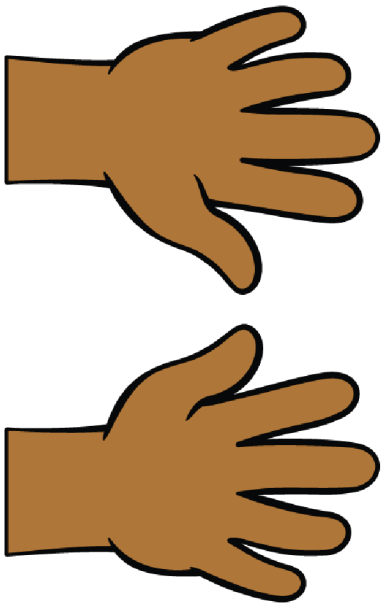

CC BY NC 2024 Illustrative Mathematics®

6.

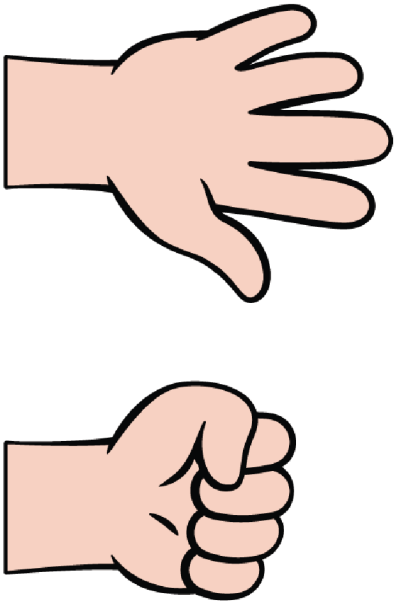

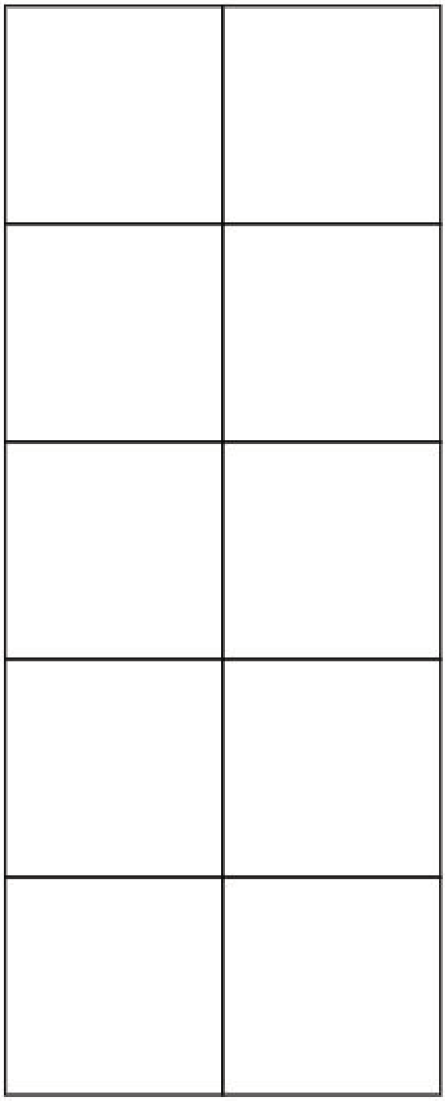

5.

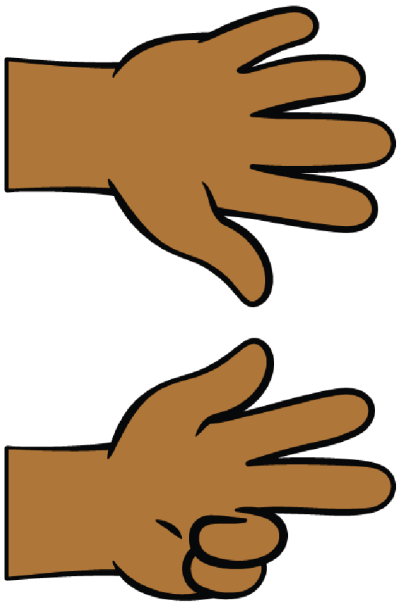

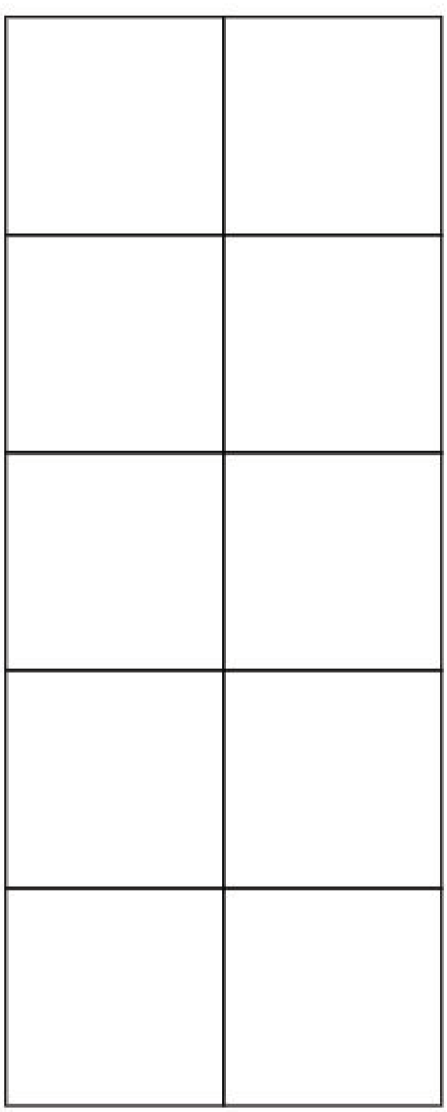

How many are there? Show how you counted.

My count:

How many? _____

CC BY NC 2024 Illustrative Mathematics®