Unit 5, Lesson 11

# Equations That Show 10

Let’s match equations to 10-frames and fingers.

Warm-up

## Notice and Wonder: Expressions for 10

What do you notice?

What do you wonder?

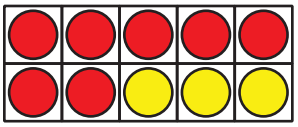

$7 + 3$

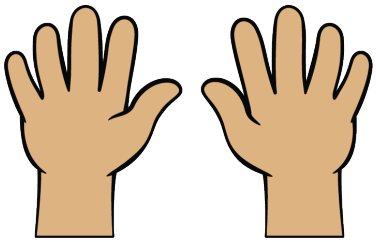

$5 + 5$

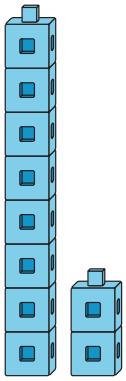

$8 + 2$

Activity 1

## Match Equations and 10-Frames

1.

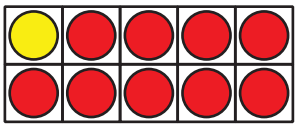

$10 = 7 + 3$

2.

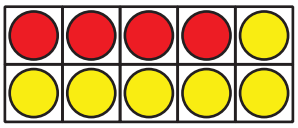

$10 = 8 + 2$

3.

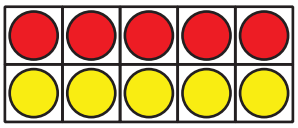

$10 = 1 + 9$

4.

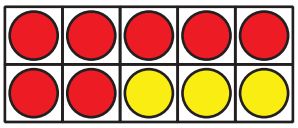

$10 = 4 + 6$

5.

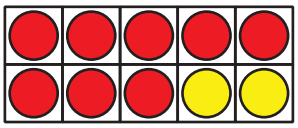

$10 = 5 + 5$

Activity 2

## Represent Equations with Fingers

$10 = 6 + 4$

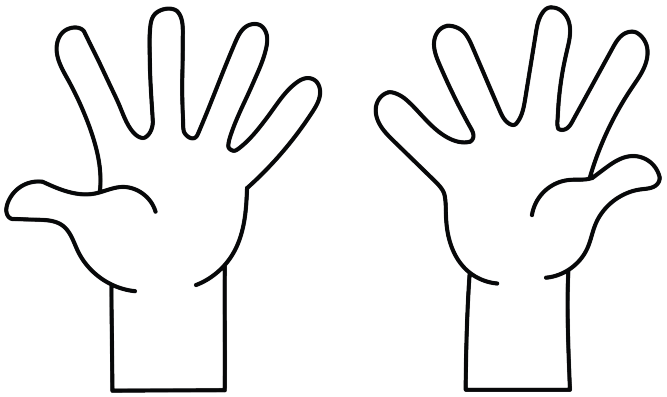

$10 = 9 + 1$

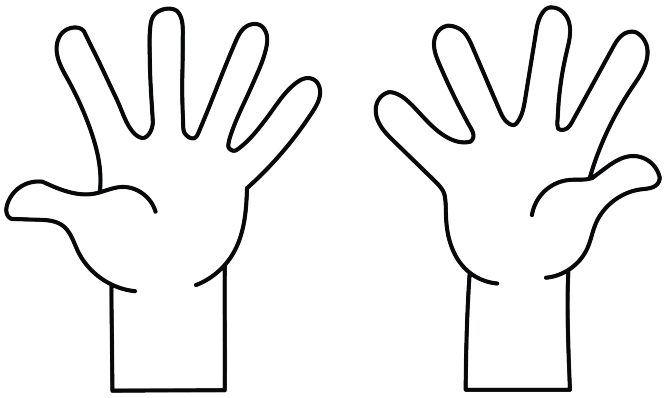

$10 = 5 + 5$

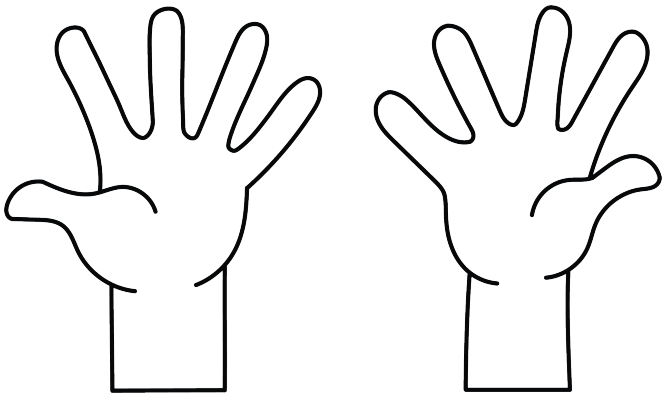

$10 = 3 + 7$

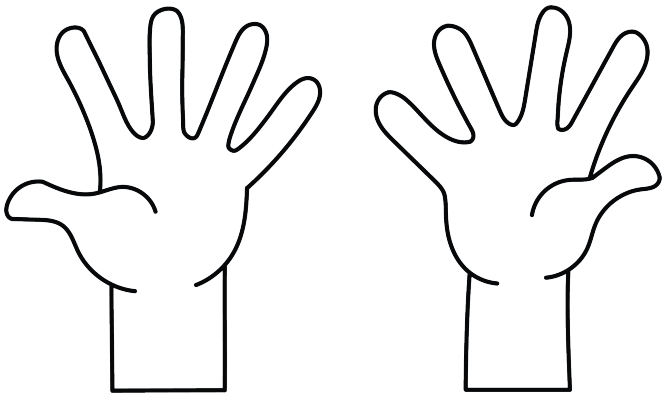

$10 = 8 + 2$

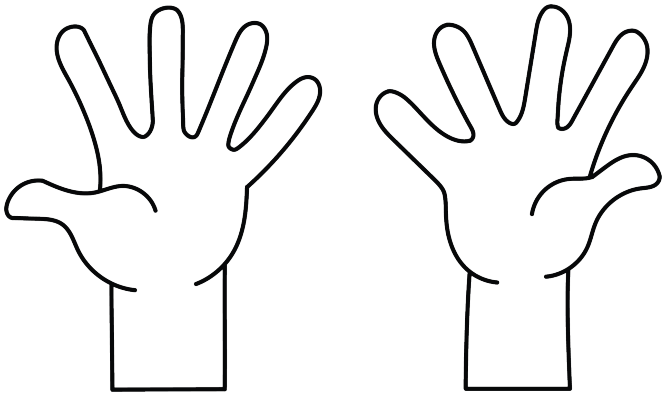

$10 = 1 + 9$

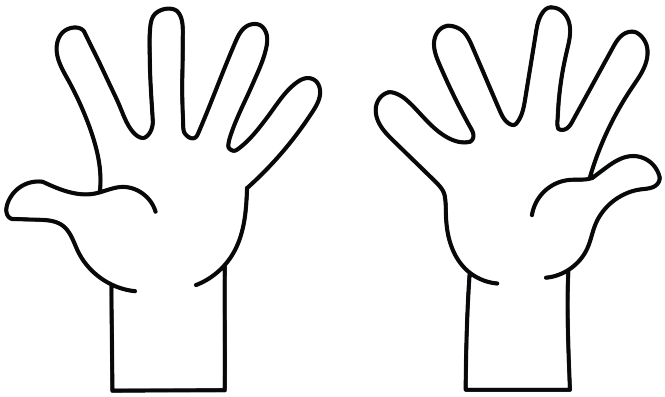

Activity 3

# Centers: Choice Time

Choose a center.

## Counting Collections

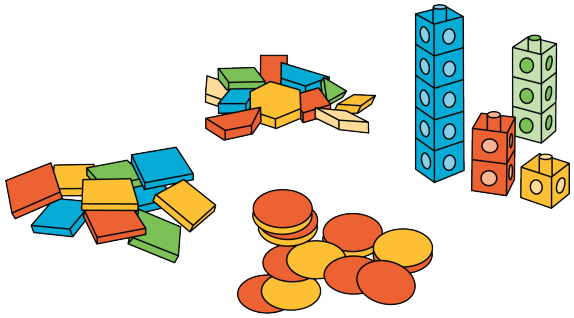

## Shake and Spill

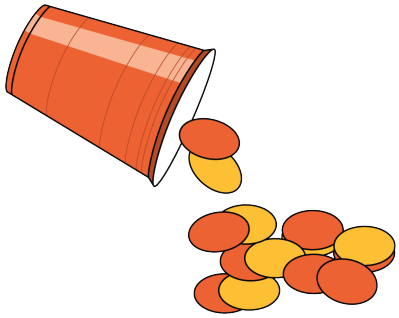

## Roll and Add

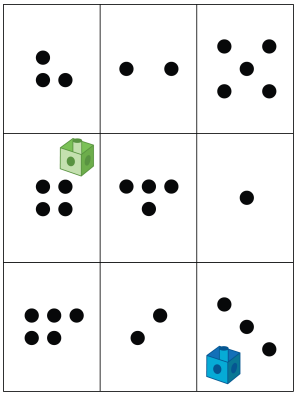